Reading Time on Analog Clocks (A)

Name: _____ Date: _____

Read each time and write it in the space under the clock.

1.
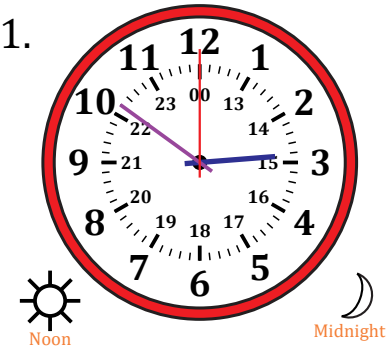

_____

2.
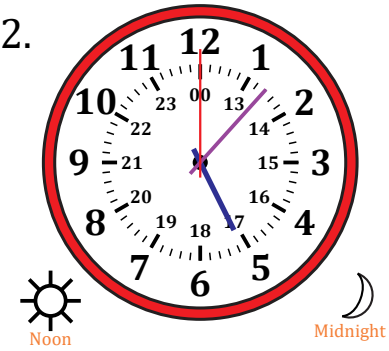

_____

3.
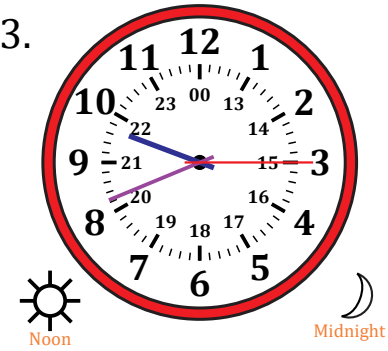

_____

4.
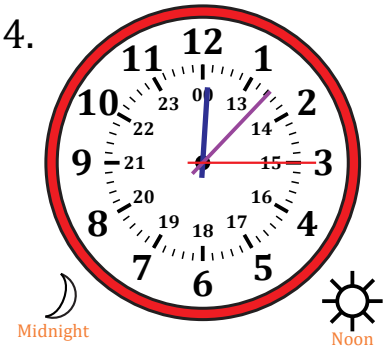

_____

5.
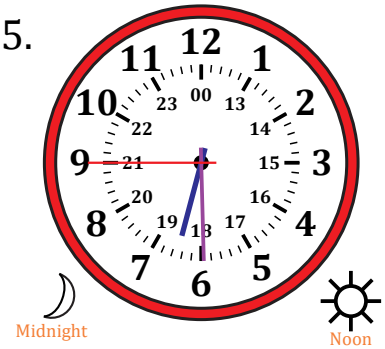

_____

6.
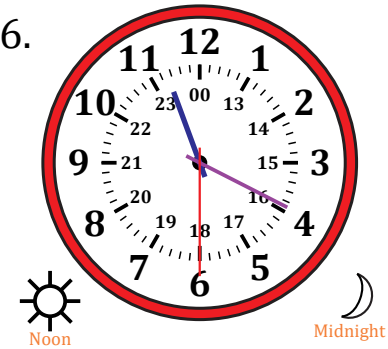

_____

7.
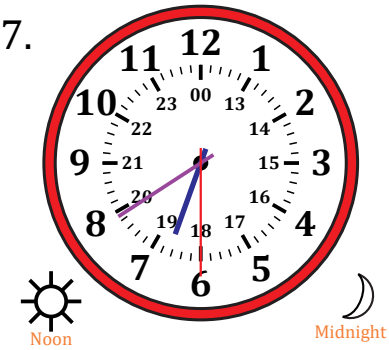

_____

8.
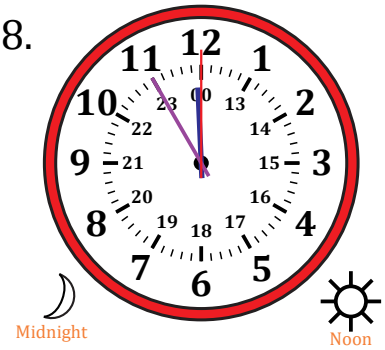

_____

9.
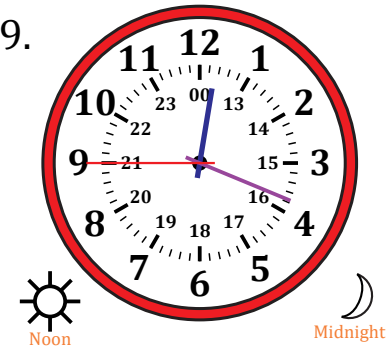

_____

10.
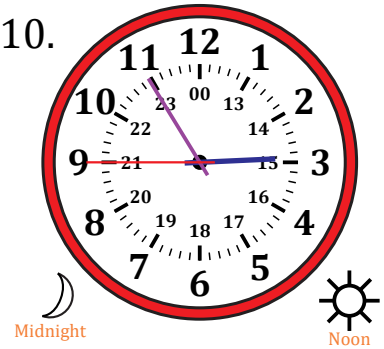

_____

11.
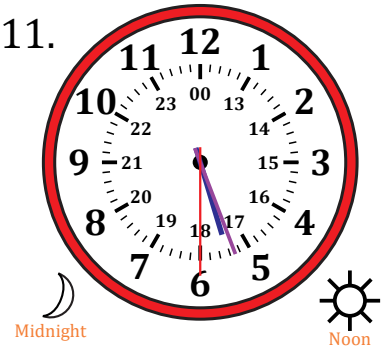

_____

12.
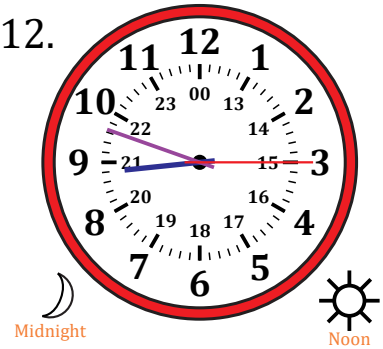

_____

Reading Time on Analog Clocks (A) Answers

Name: _____ Date: _____

Read each time and write it in the space under the clock.

1. 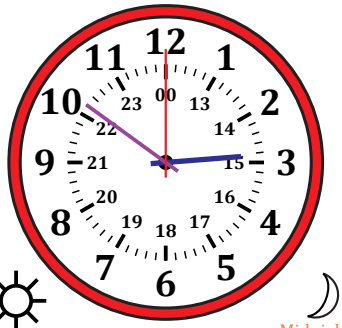

14:51:00

2. 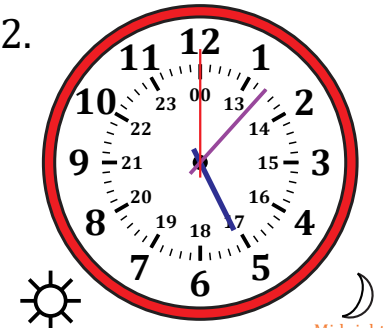

17:07:00

3. 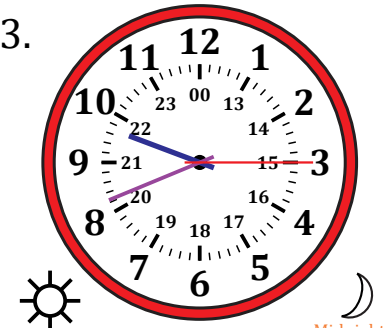

21:41:15

4. 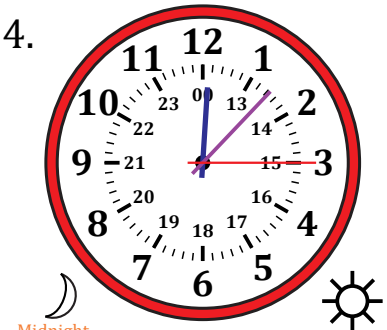

00:07:15

5. 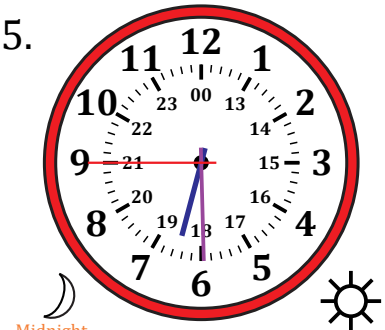

06:29:45

6. 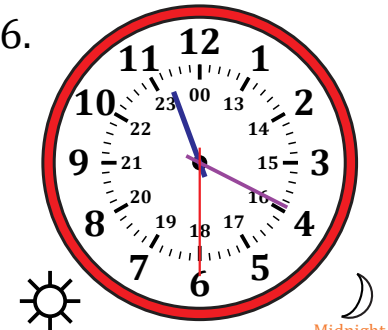

23:19:30

7. 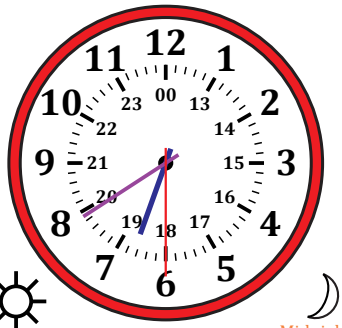

18:39:30

8. 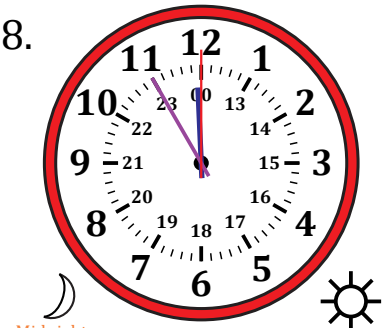

11:55:00

9. 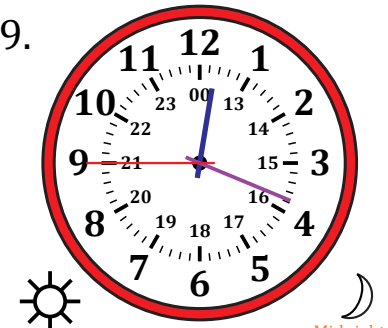

12:18:45

10. 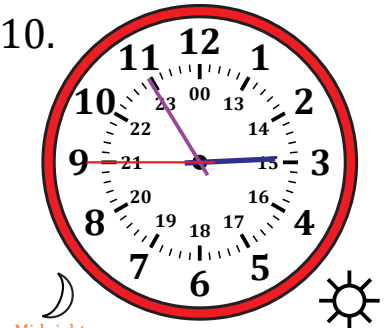

02:54:45

11. 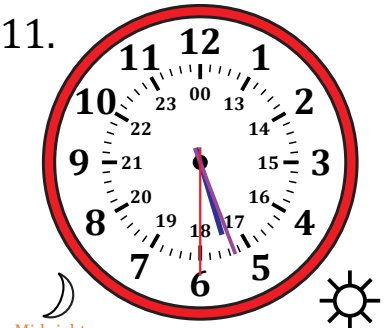

05:26:30

12. 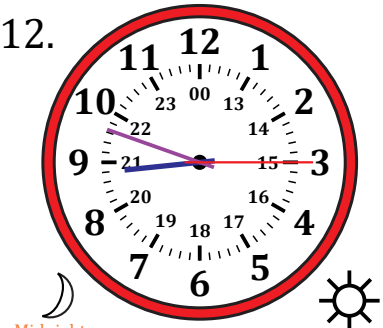

08:48:15