Reading Time on Analog Clocks (F)

Name: _____ Date: _____

Read each time and write it in the space under the clock.

1.
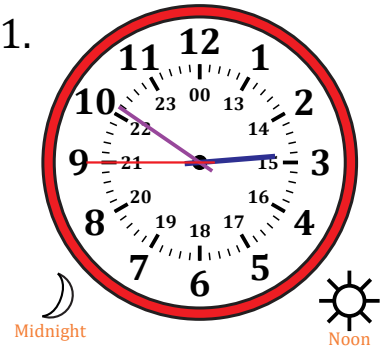

_____

2.
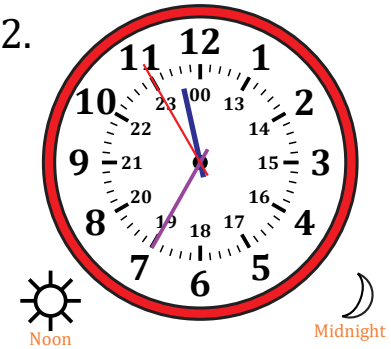

_____

3.
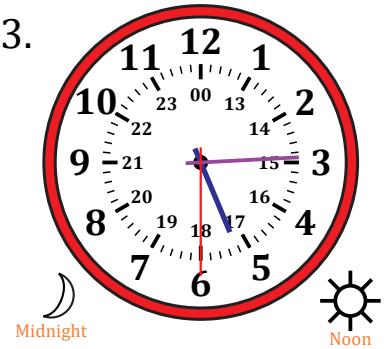

_____

4.
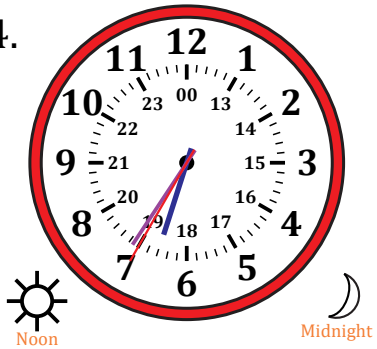

_____

5.
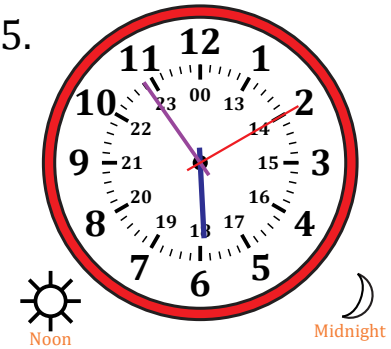

_____

6.
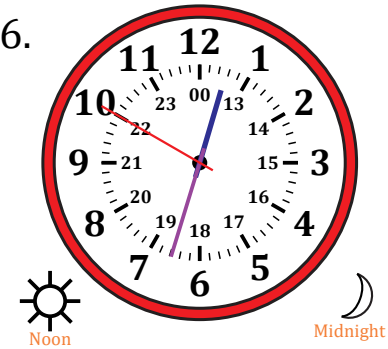

_____

7.
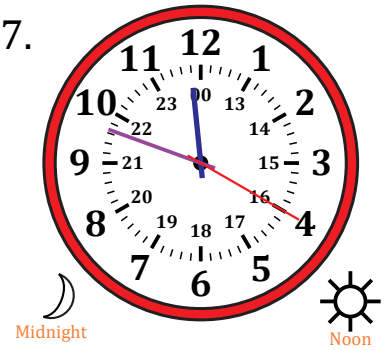

_____

8.
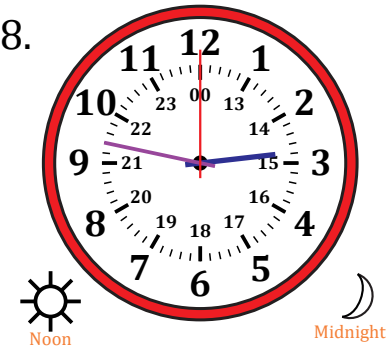

_____

9.
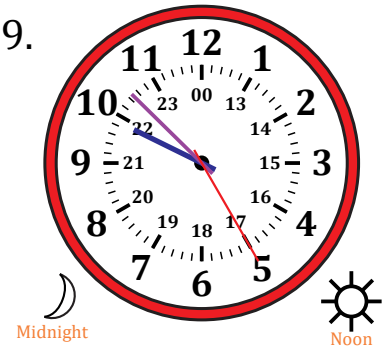

_____

10.
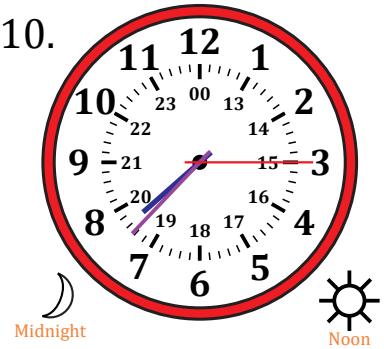

_____

11.
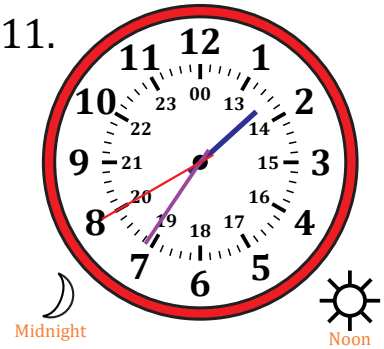

_____

12.
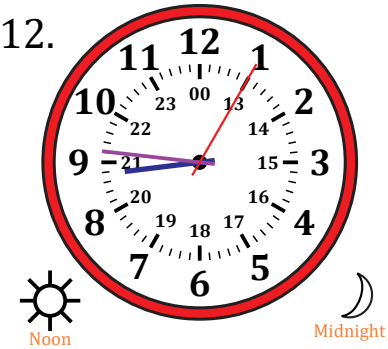

_____

Reading Time on Analog Clocks (F) Answers

Name: _____ Date: _____

Read each time and write it in the space under the clock.

1. 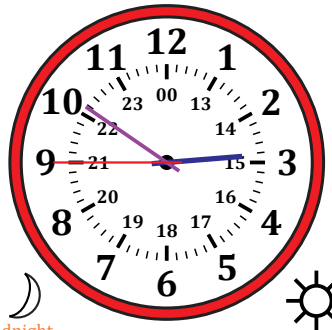

02:50:45

2. 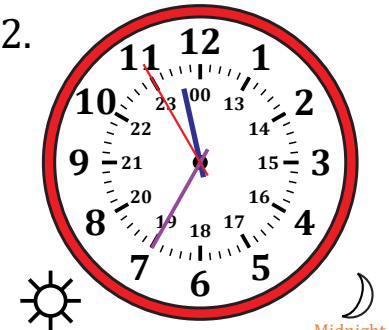

23:34:55

3. 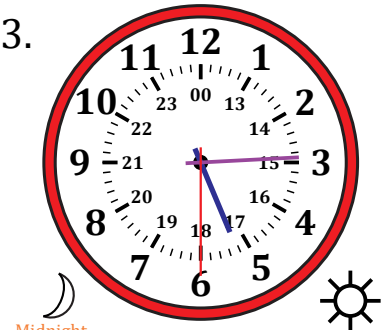

05:14:30

4. 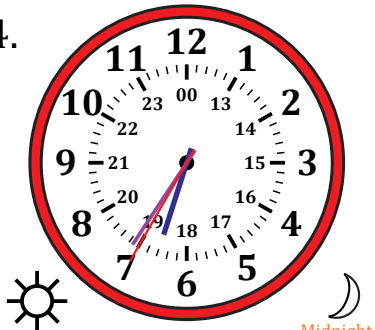

18:35:35

5. 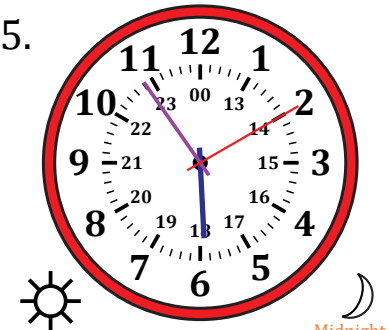

17:54:10

6. 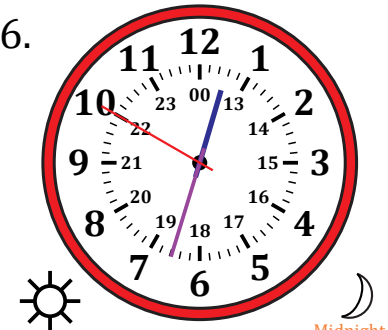

12:32:50

7. 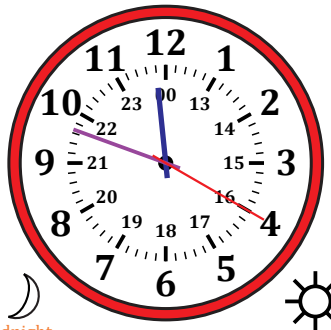

11:48:20

8. 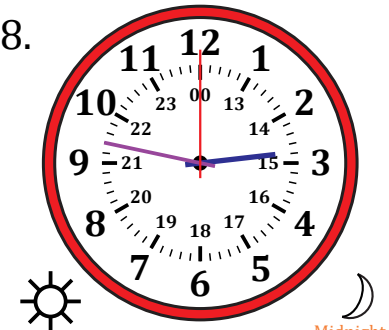

14:47:00

9. 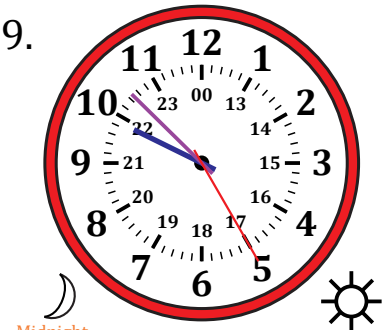

09:52:25

10. 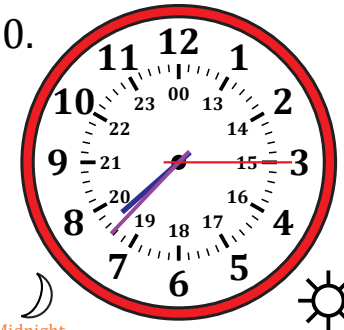

07:37:15

11. 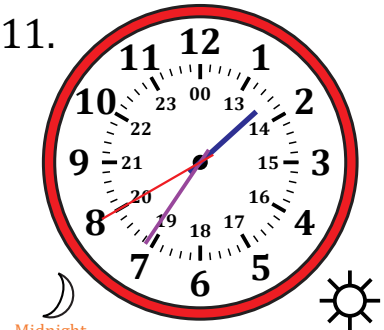

01:35:40

12. 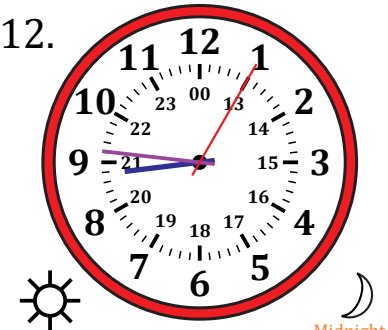

20:46:05