Reading Time on Analog Clocks (B)

Name: _____ Date: _____

Read each time and write it in the space under the clock.

1.
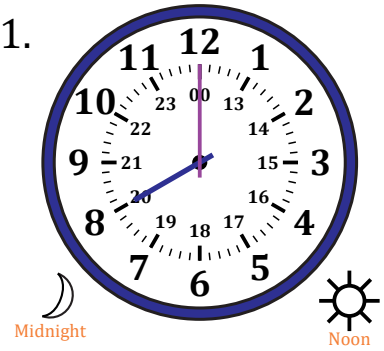

_____

2.
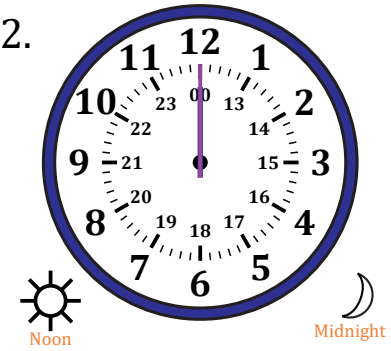

_____

3.
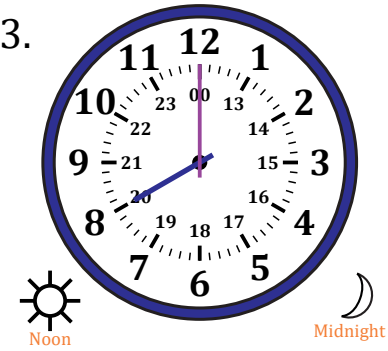

_____

4.
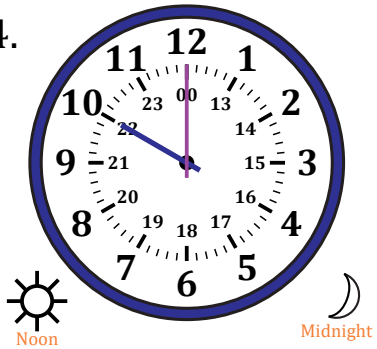

_____

5.
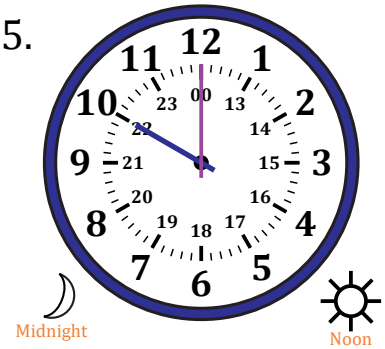

_____

6.
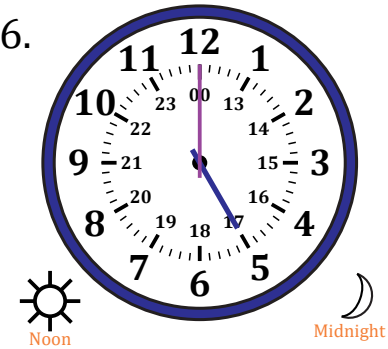

_____

7.
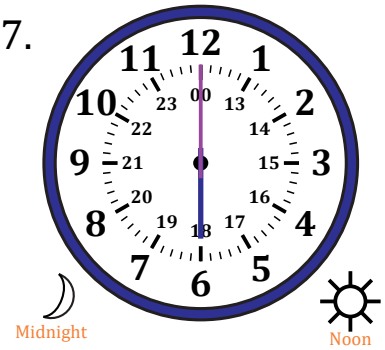

_____

8.
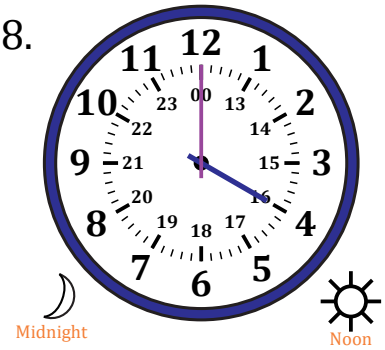

_____

9.
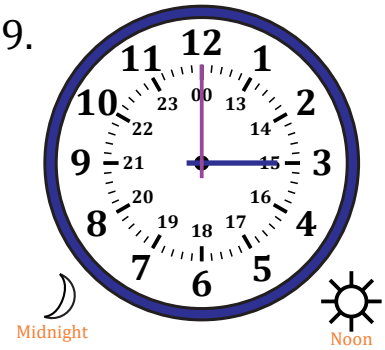

_____

10.
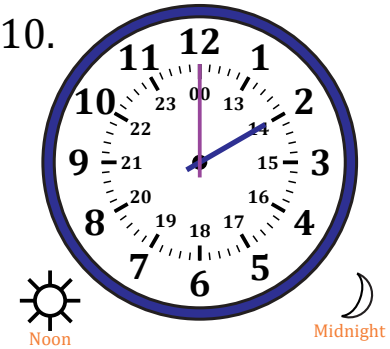

_____

11.
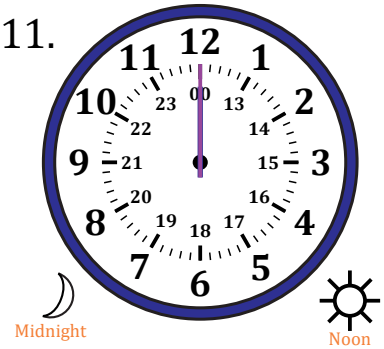

_____

12.
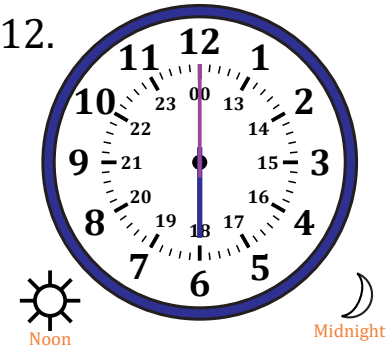

_____

Reading Time on Analog Clocks (B) Answers

Name: _____ Date: _____

Read each time and write it in the space under the clock.

1. 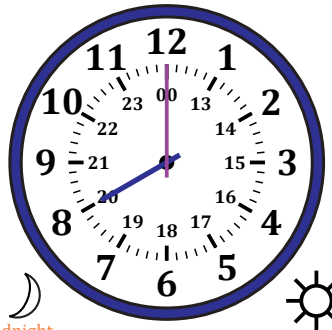

08:00

2. 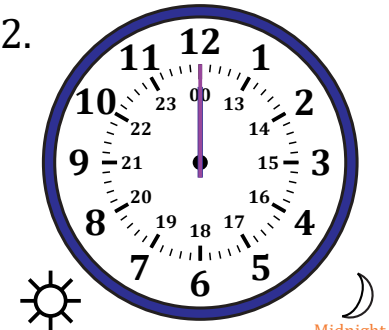

12:00

3. 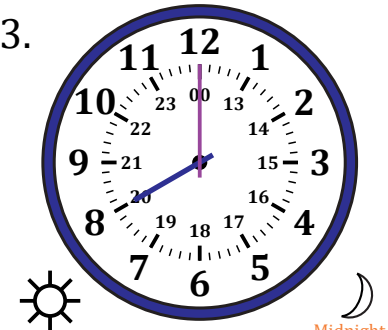

20:00

4. 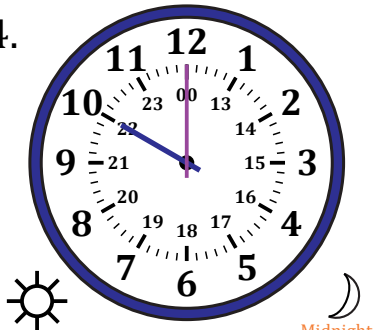

22:00

5. 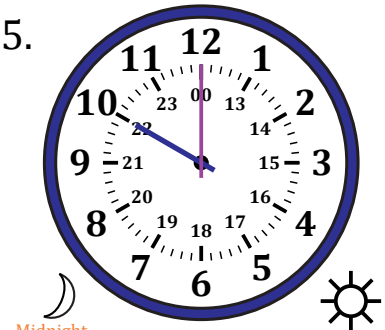

10:00

6. 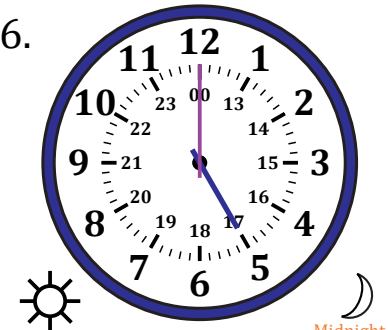

17:00

7. 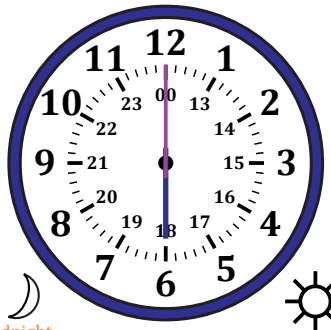

06:00

8. 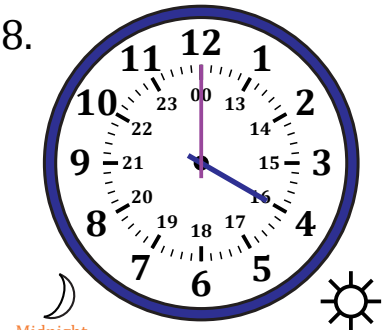

04:00

9. 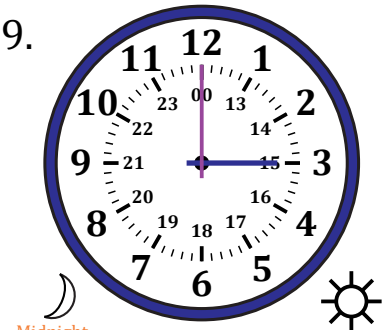

03:00

10. 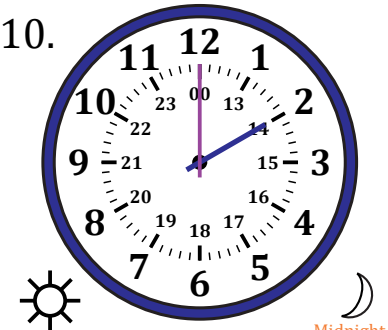

14:00

11. 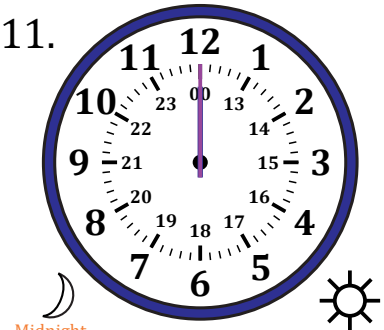

00:00

12. 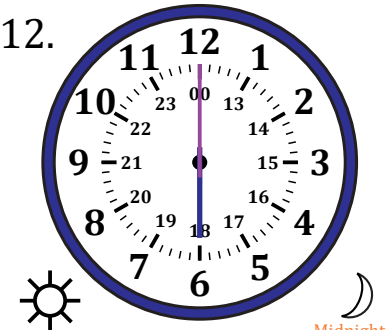

18:00