Reading Time on Analog Clocks (J)

Name: _____ Date: _____

Read each time and write it in the space under the clock.

1.
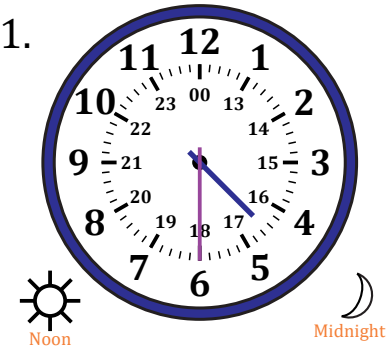

_____

2.
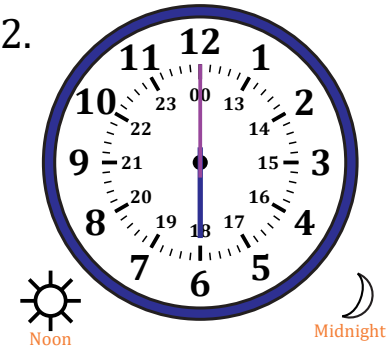

_____

3.
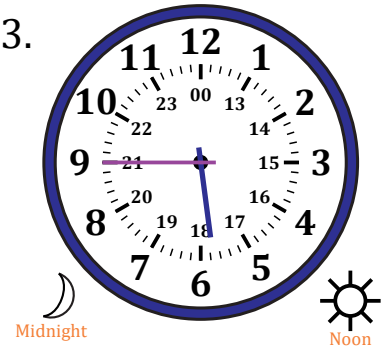

_____

4.
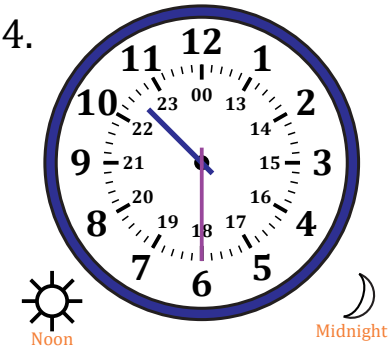

_____

5.
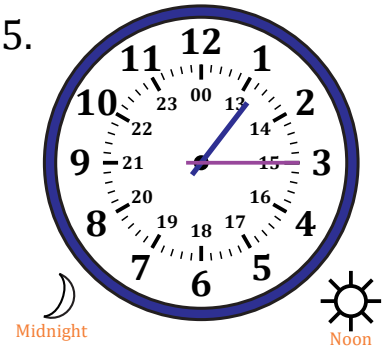

_____

6.
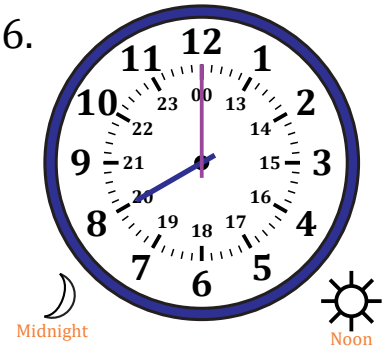

_____

7.
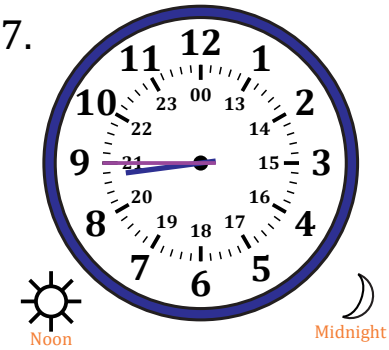

_____

8.
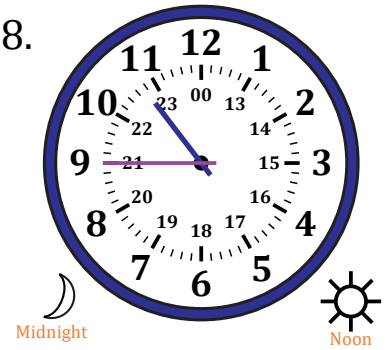

_____

9.
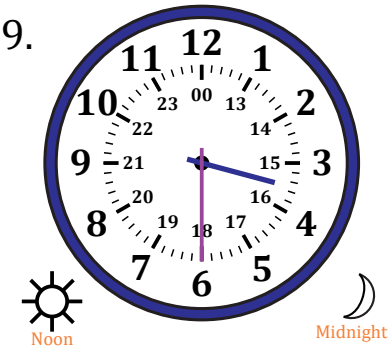

_____

10.
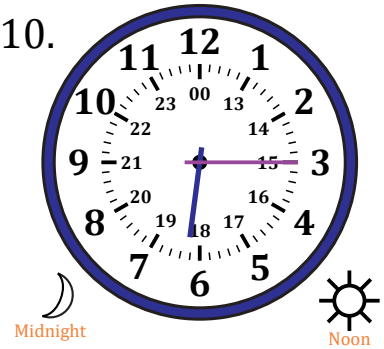

_____

11.
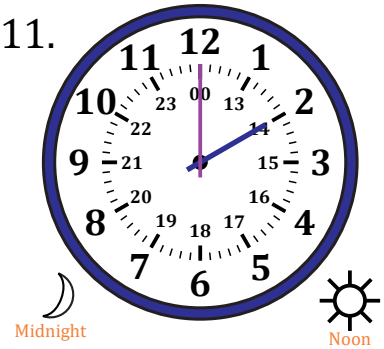

_____

12.
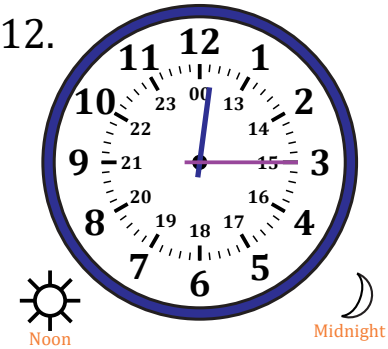

_____

Reading Time on Analog Clocks (J) Answers

Name: _____ Date: _____

Read each time and write it in the space under the clock.

1. 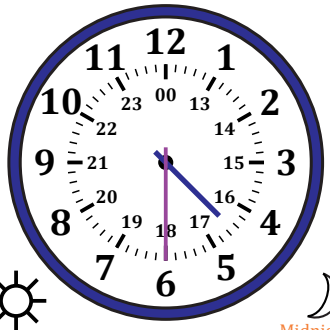

16:30

2. 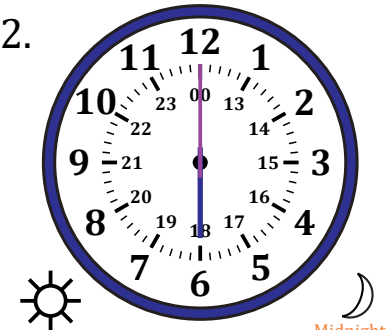

18:00

3. 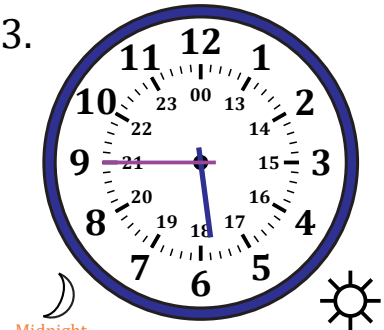

05:45

4. 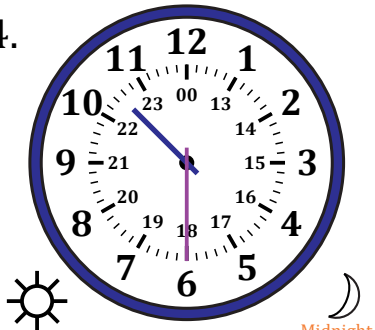

22:30

5. 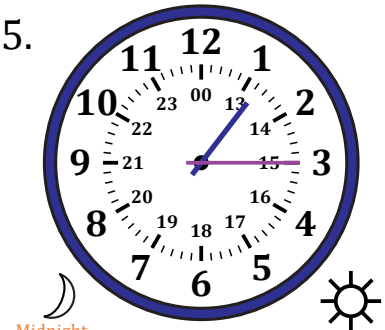

01:15

6. 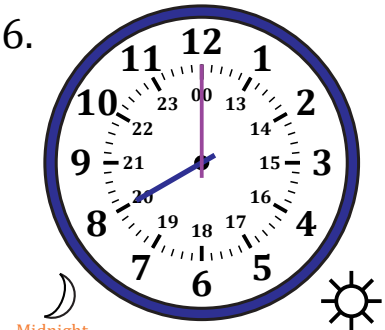

08:00

7. 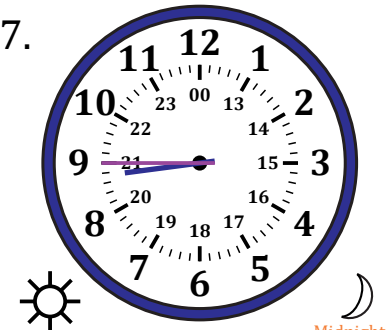

20:45

8. 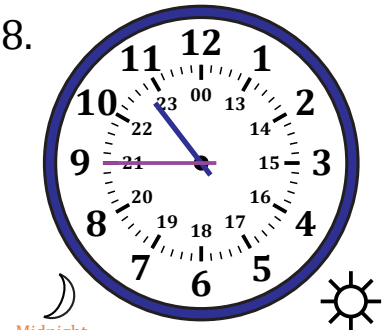

10:45

9. 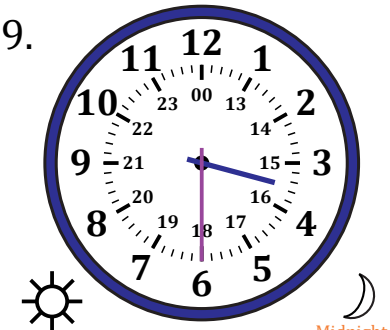

15:30

10. 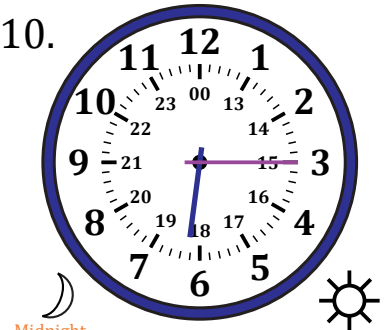

06:15

11. 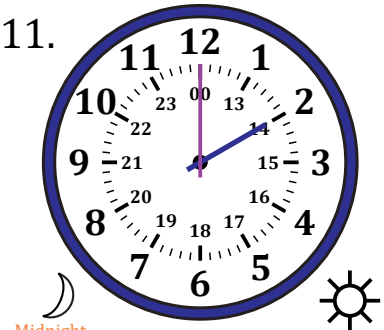

02:00

12. 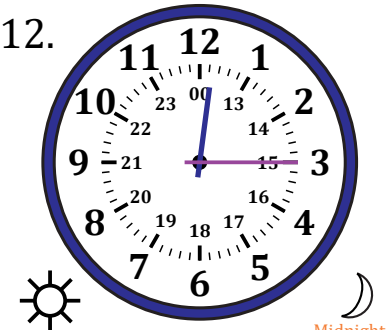

12:15