Reading Time on Analog Clocks (I)

Name: _____ Date: _____

Read each time and write it in the space under the clock.

1.
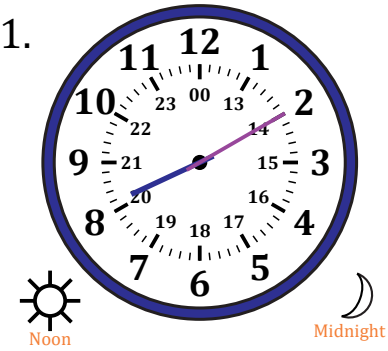

_____

2.
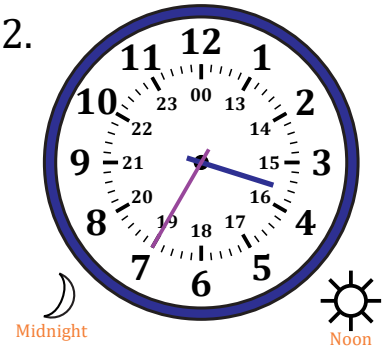

_____

3.
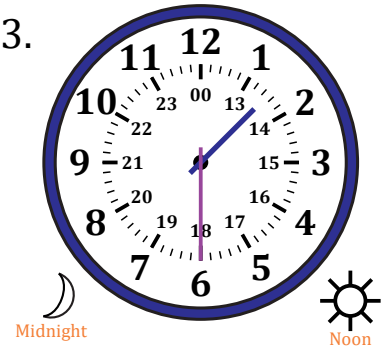

_____

4.
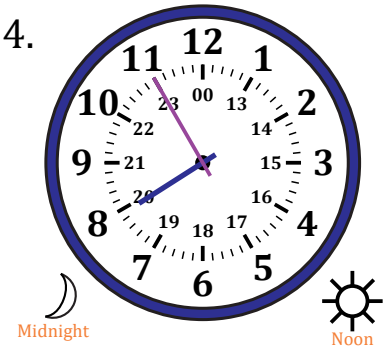

_____

5.
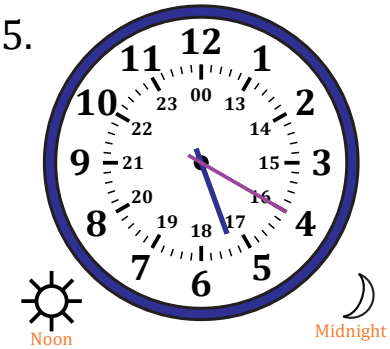

_____

6.
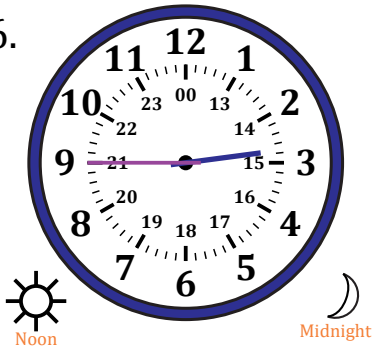

_____

7.
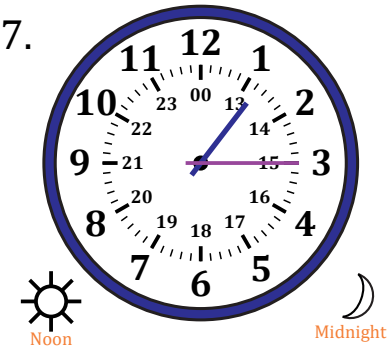

_____

8.
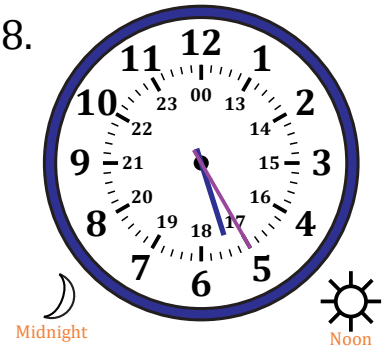

_____

9.
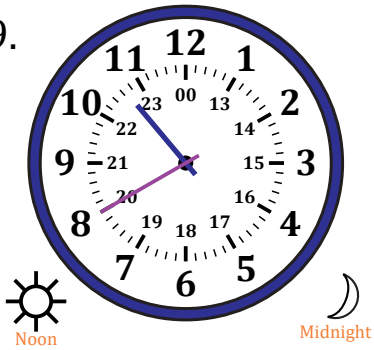

_____

10.
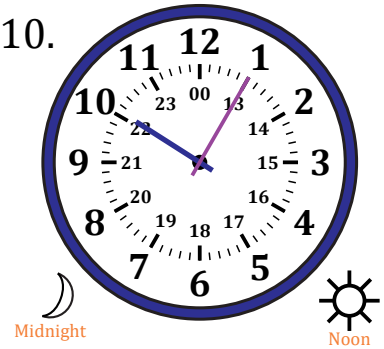

_____

11.
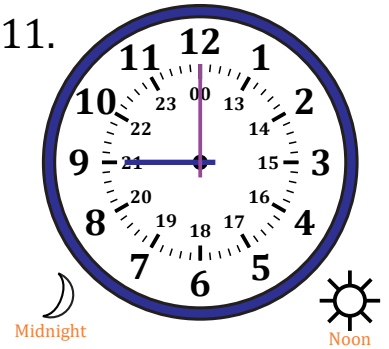

_____

12.
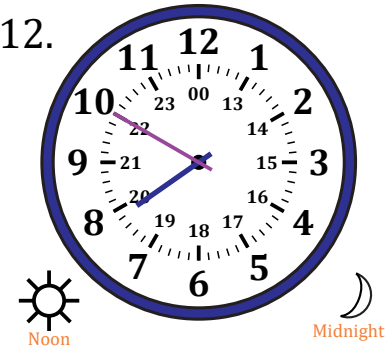

_____

Reading Time on Analog Clocks (I) Answers

Name: _____ Date: _____

Read each time and write it in the space under the clock.

1. 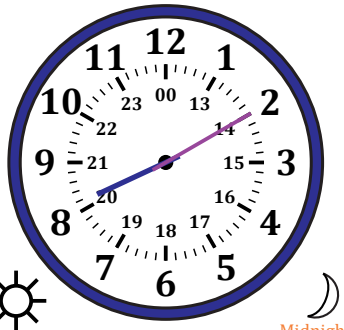

20:10

2. 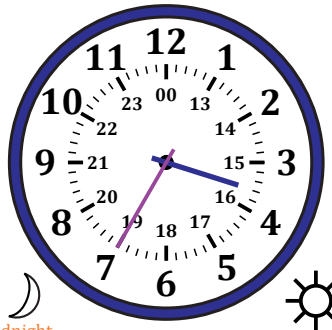

03:35

3. 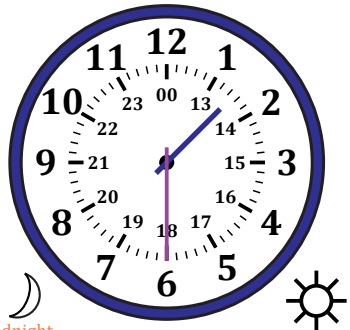

01:30

4. 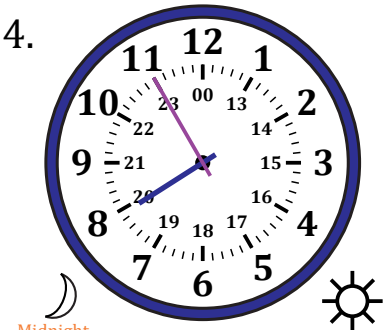

07:55

5. 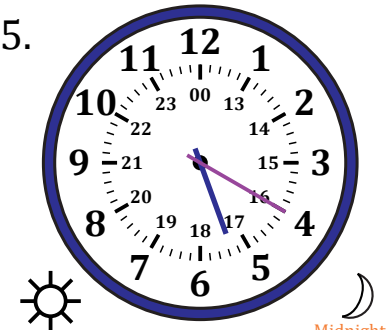

17:20

6. 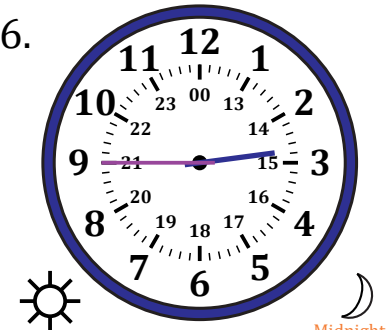

14:45

7. 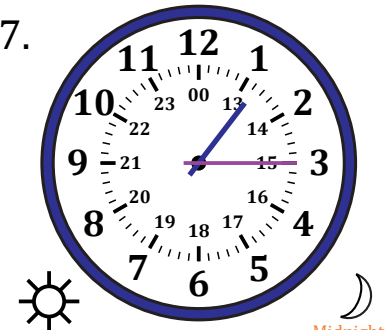

13:15

8. 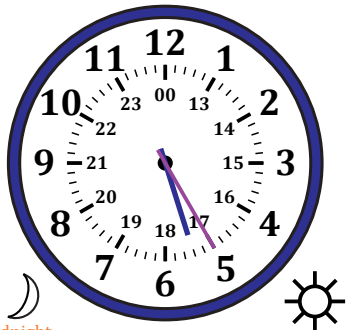

05:25

9. 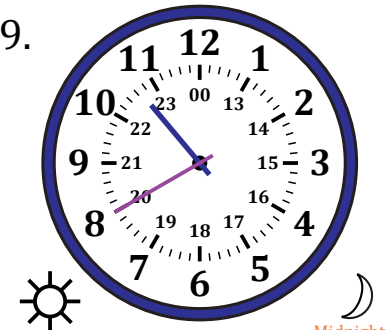

22:40

10. 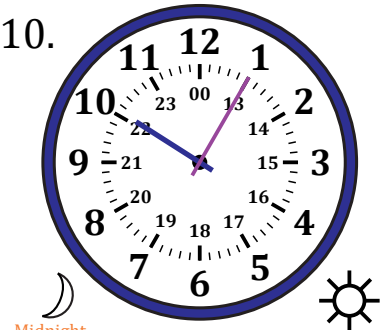

10:05

11. 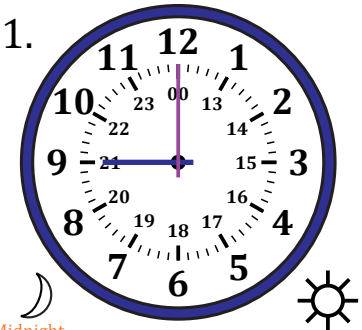

09:00

12. 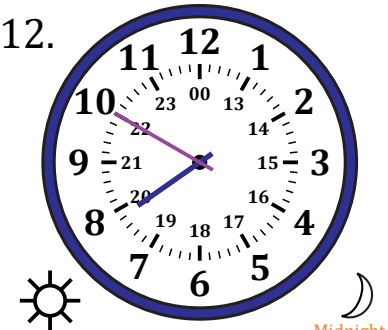

19:50