Reading Time on Analog Clocks (D)

Name: _____ Date: _____

Read each time and write it in the space under the clock.

1.
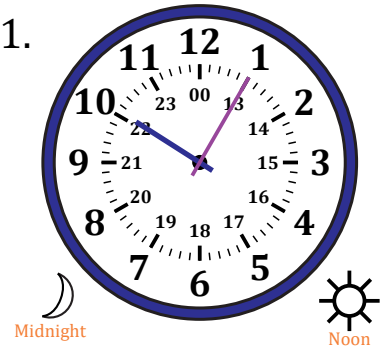

_____

2.
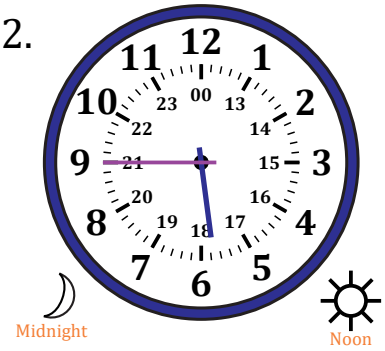

_____

3.
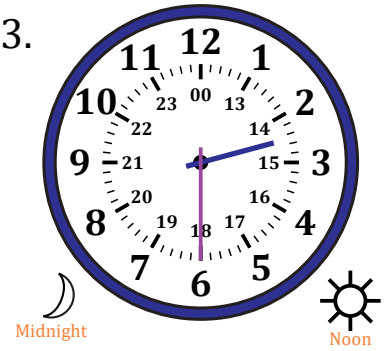

_____

4.
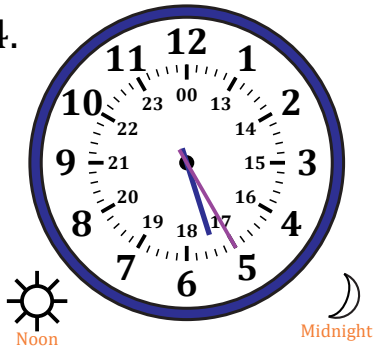

_____

5.
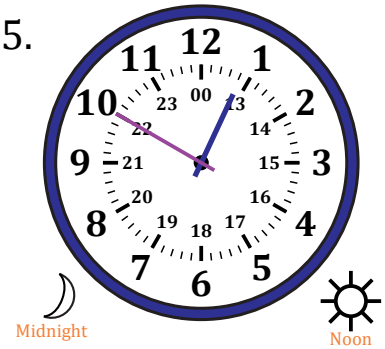

_____

6.
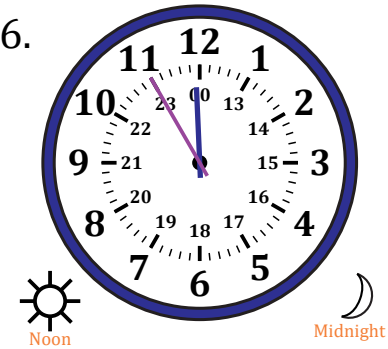

_____

7.
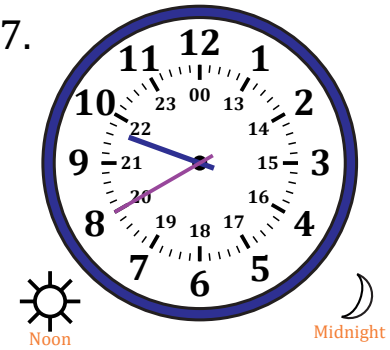

_____

8.
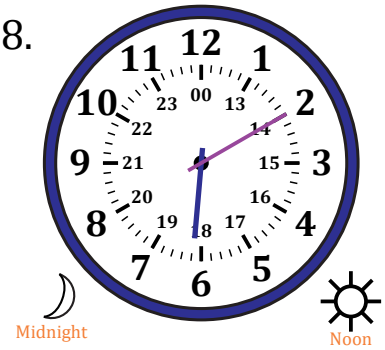

_____

9.
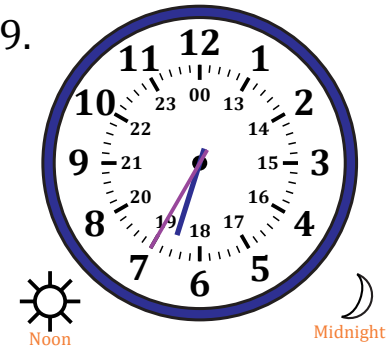

_____

10.
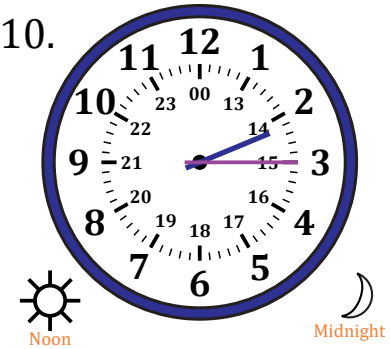

_____

11.
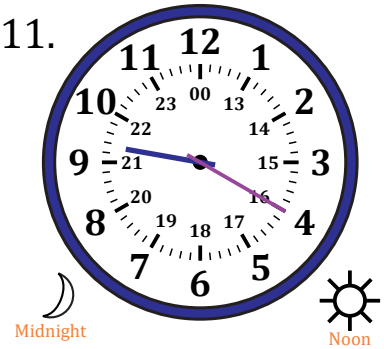

_____

12.
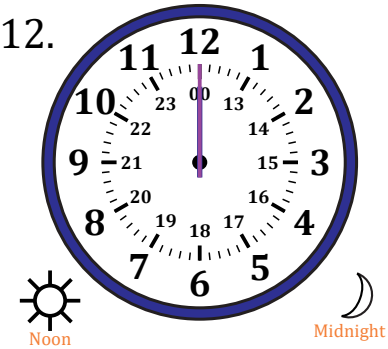

_____

Reading Time on Analog Clocks (D) Answers

Name: _____ Date: _____

Read each time and write it in the space under the clock.

1. 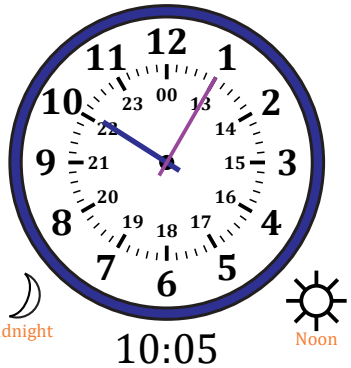

10:05

2. 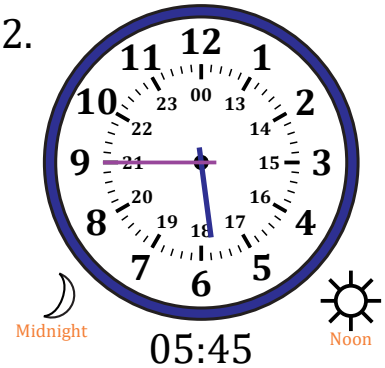

05:45

3. 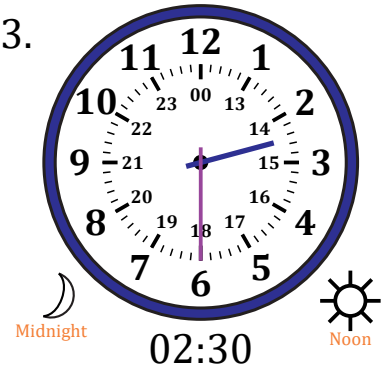

02:30

4. 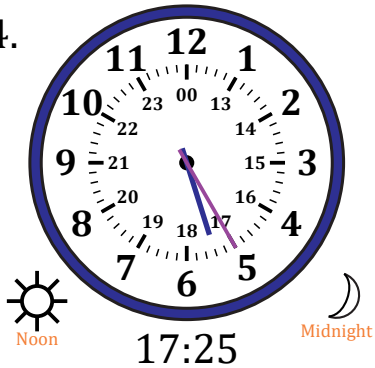

17:25

5. 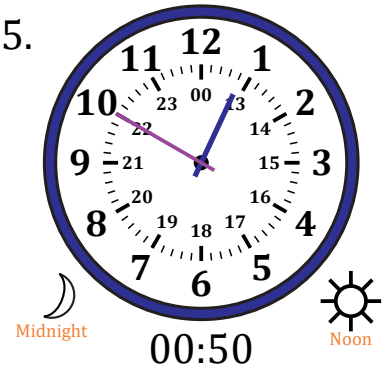

00:50

6. 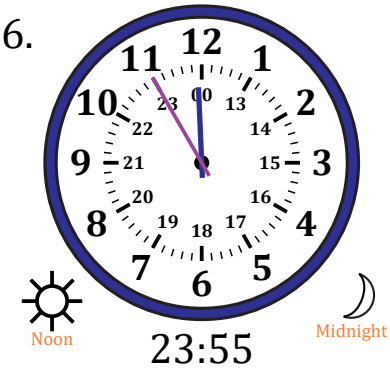

23:55

7. 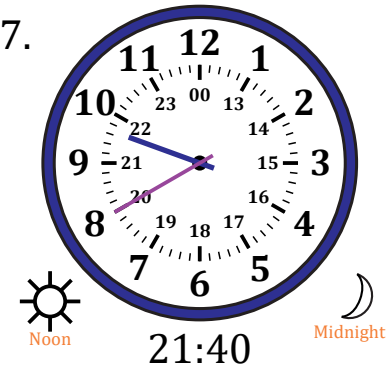

21:40

8. 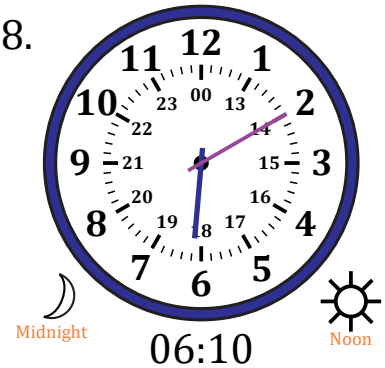

06:10

9. 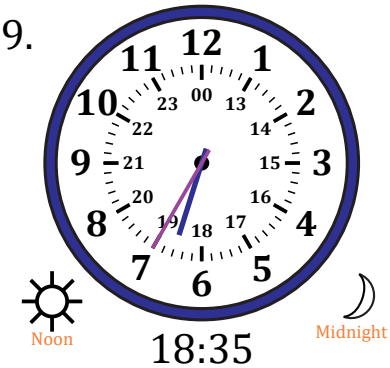

18:35

10. 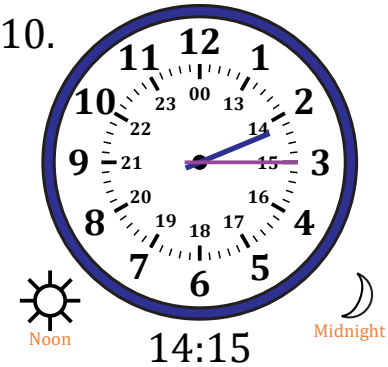

14:15

11. 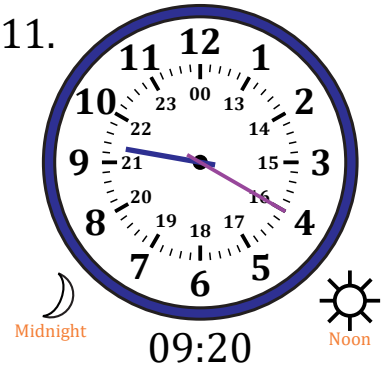

09:20

12. 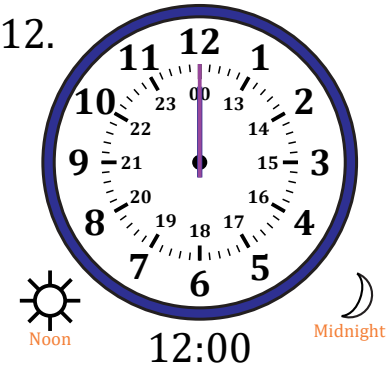

12:00