Reading Time on Analog Clocks (A)

Name: _____ Date: _____

Read each time and write it in the space under the clock.

1.
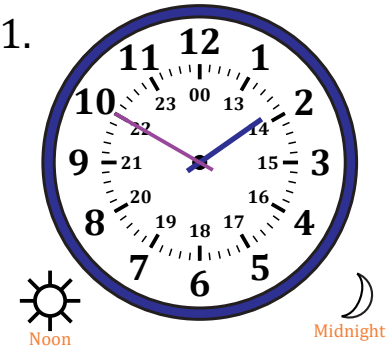

_____

2.
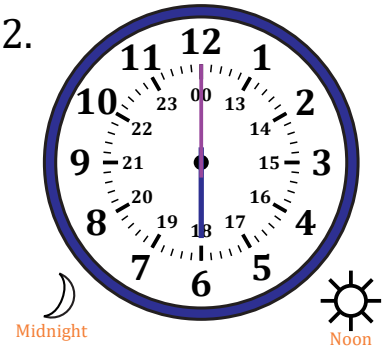

_____

3.
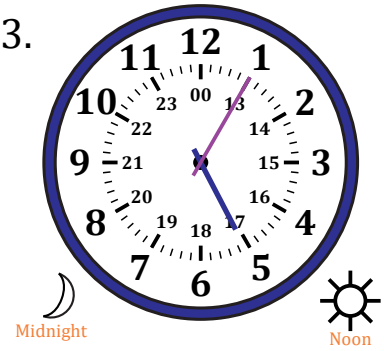

_____

4.
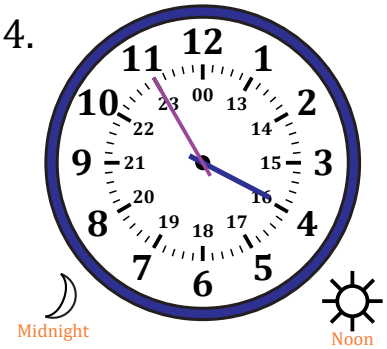

_____

5.
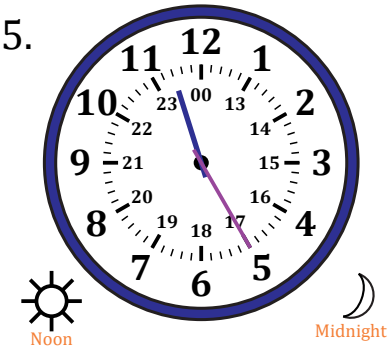

_____

6.
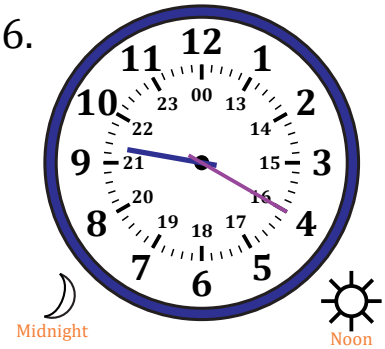

_____

7.
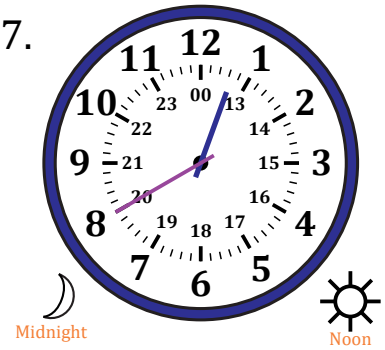

_____

8.
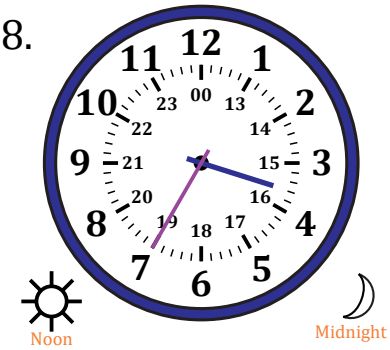

_____

9.
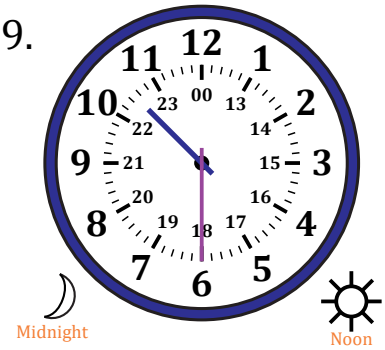

_____

10.
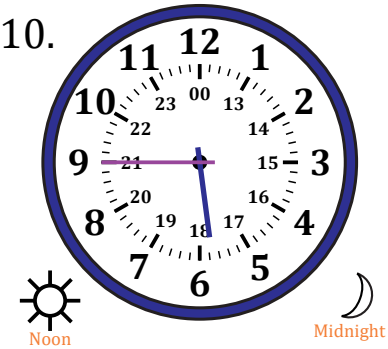

_____

11.
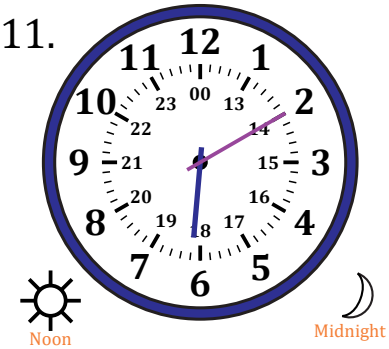

_____

12.
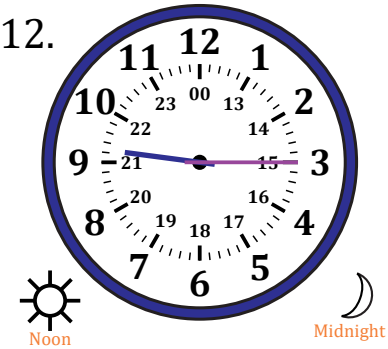

_____

Reading Time on Analog Clocks (A) Answers

Name: _____ Date: _____

Read each time and write it in the space under the clock.

1. 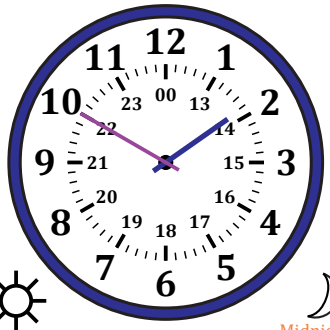

13:50

2. 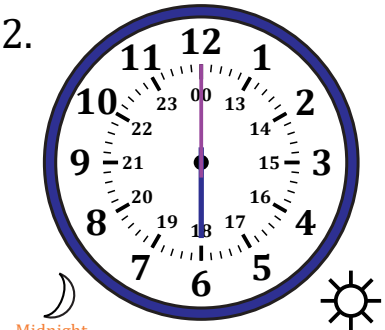

06:00

3. 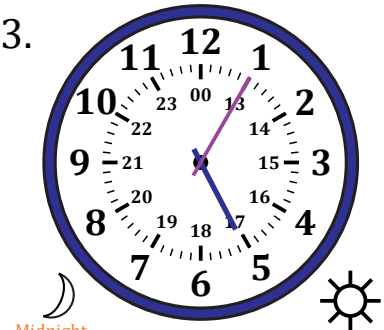

05:05

4. 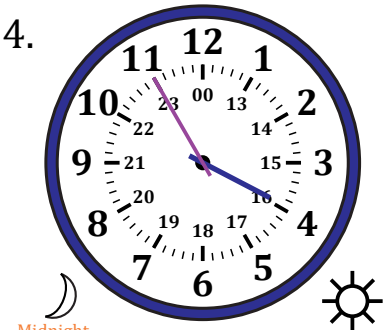

03:55

5. 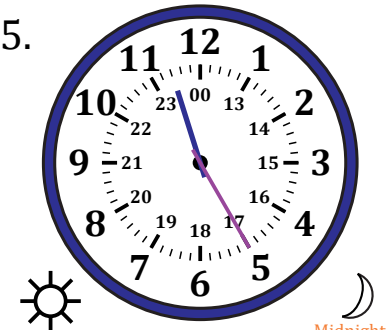

23:25

6. 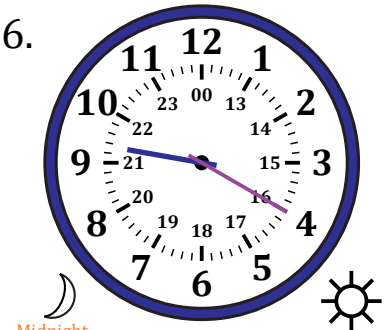

09:20

7. 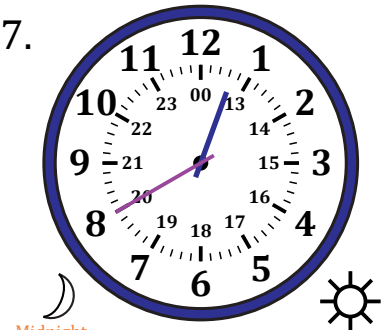

00:40

8. 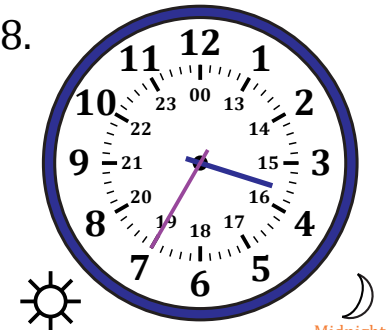

15:35

9. 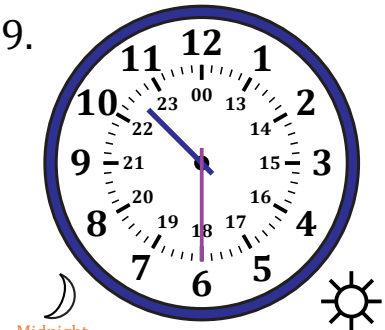

10:30

10. 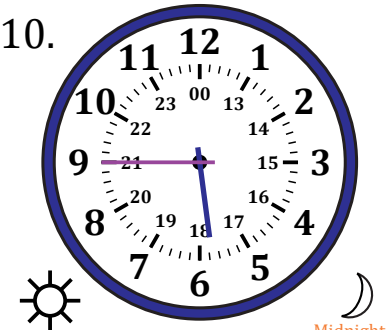

17:45

11. 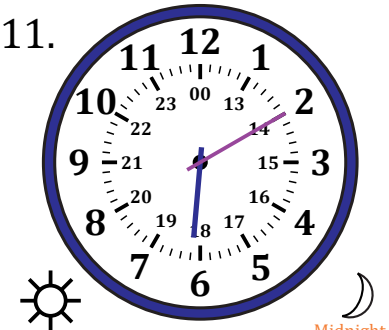

18:10

12. 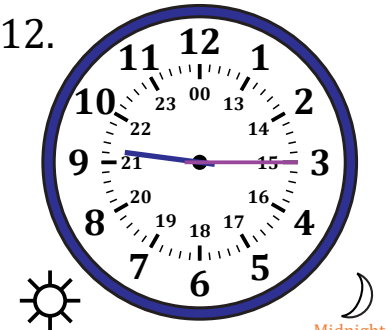

21:15