# Reading Time on Analog Clocks (G)

Name: _____ Date: _____

Read each time and write it in the space under the clock.

1.

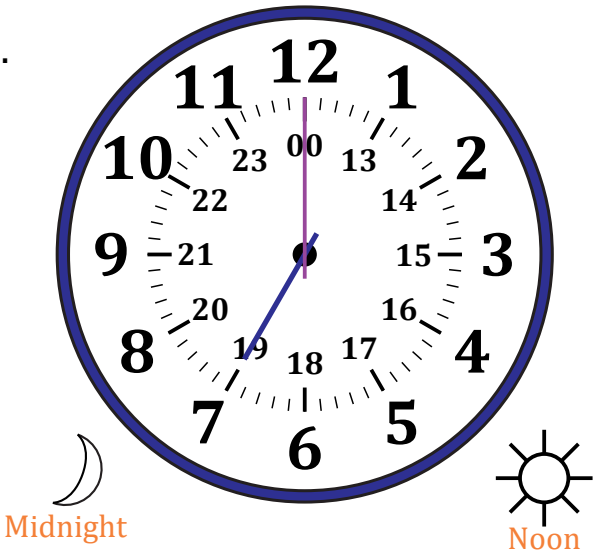


_____

2.

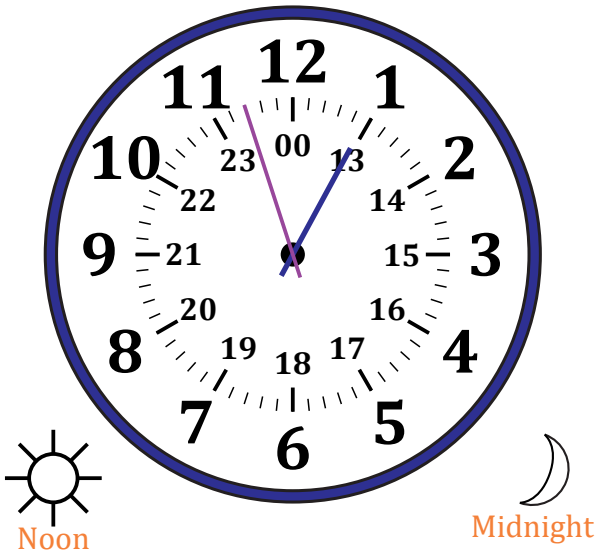


_____

3.

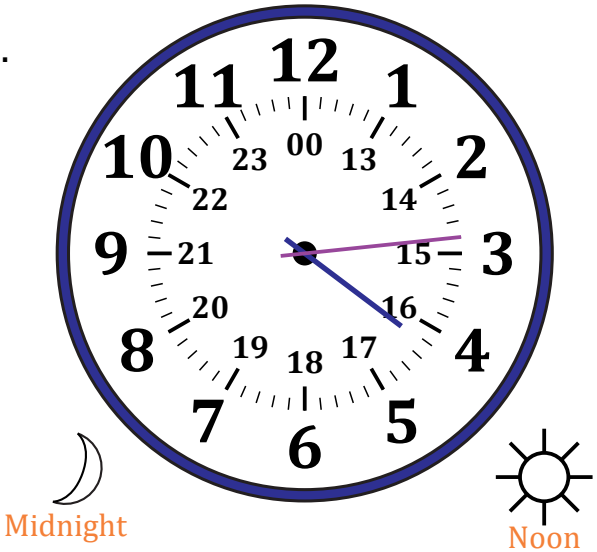


_____

4.

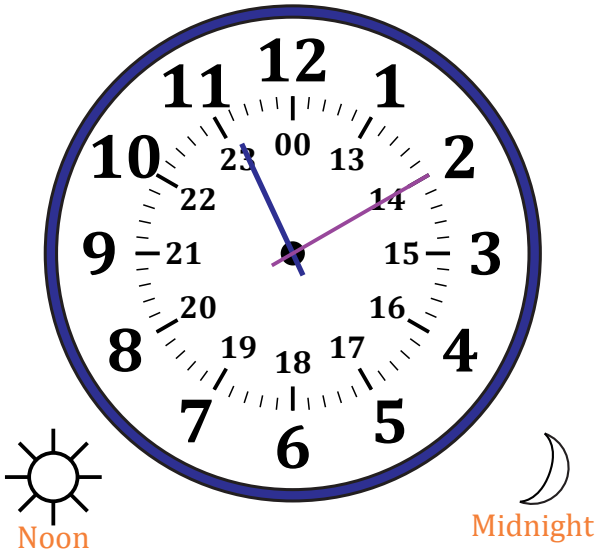


_____

# Reading Time on Analog Clocks (G) Answers

Name: _____ Date: _____

Read each time and write it in the space under the clock.

1.

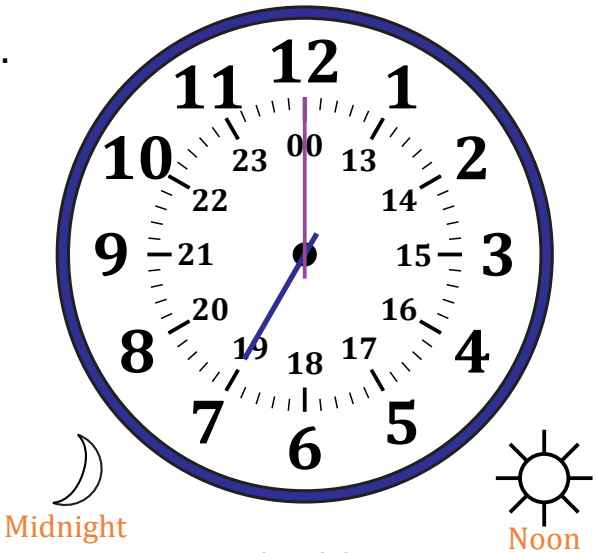


07:00

2.

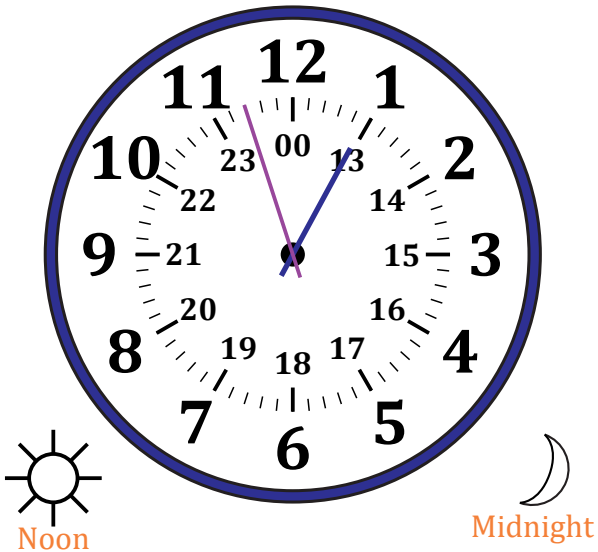


12:57

3.

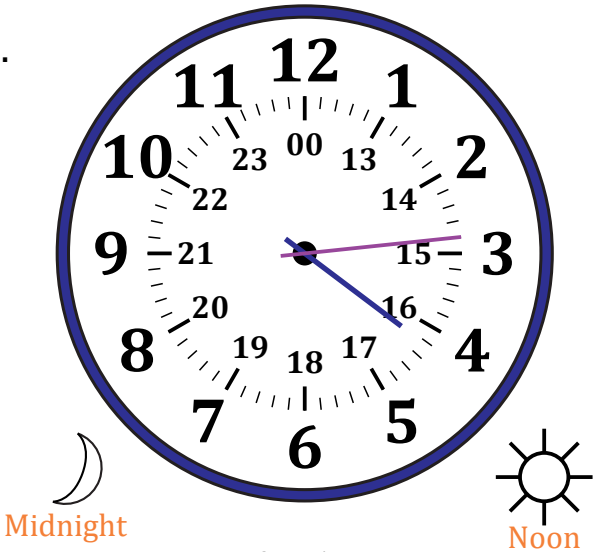


04:14

4.

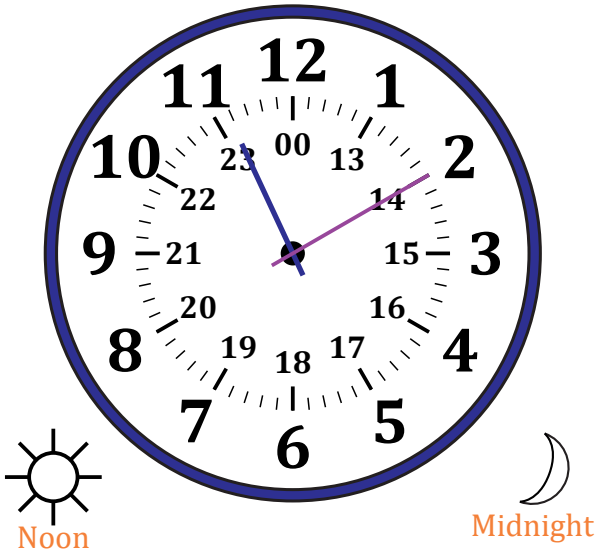


23:10