Reading Time on Analog Clocks (G)

Name: _____ Date: _____

Read each time and write it in the space under the clock.

1.
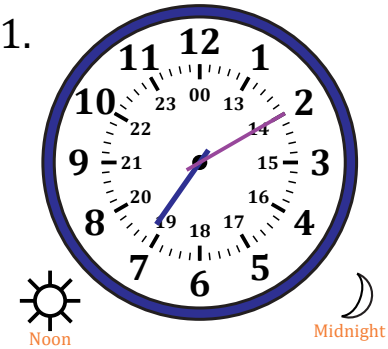

_____

2.
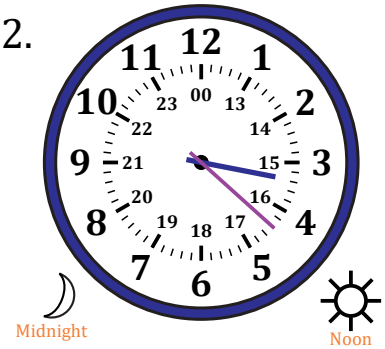

_____

3.
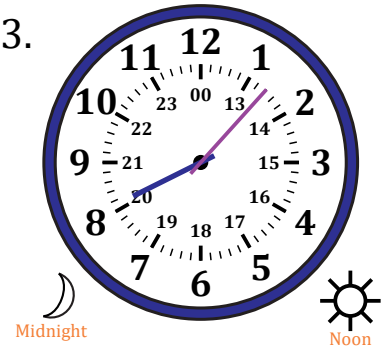

_____

4.
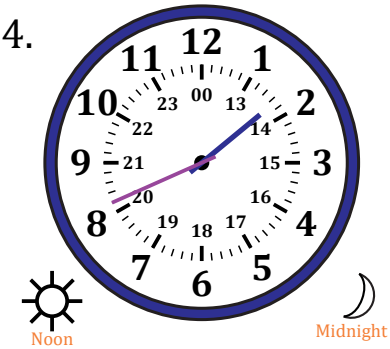

_____

5.
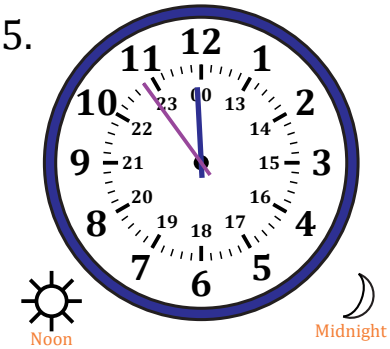

_____

6.
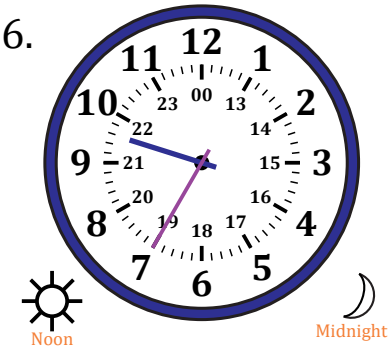

_____

7.
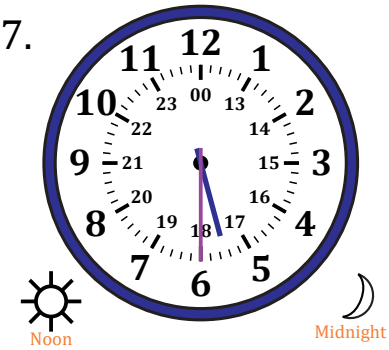

_____

8.
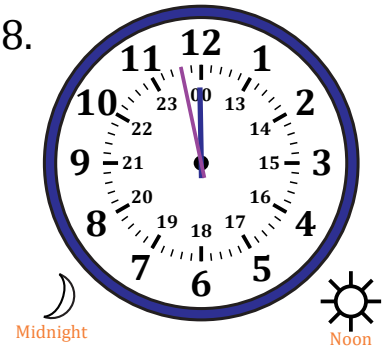

_____

9.
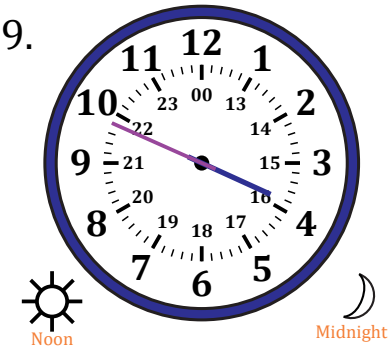

_____

10.
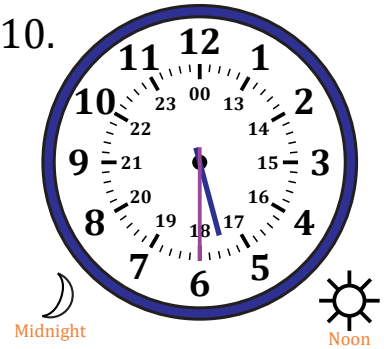

_____

11.
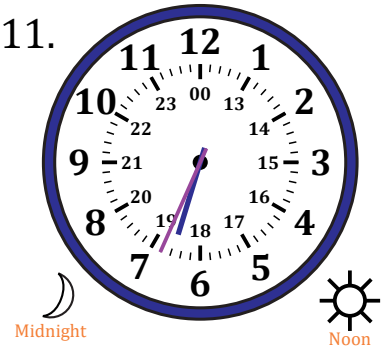

_____

12.
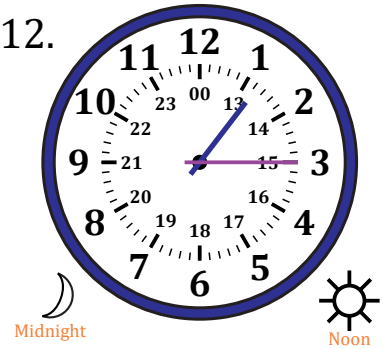

_____

Reading Time on Analog Clocks (G) Answers

Name: _____ Date: _____

Read each time and write it in the space under the clock.

1. 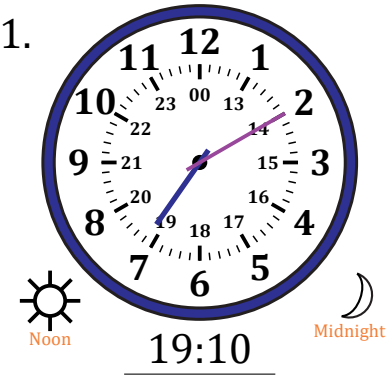

19:10

2. 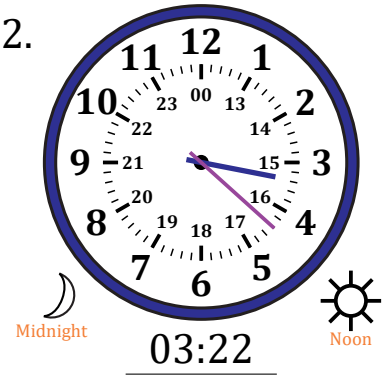

03:22

3. 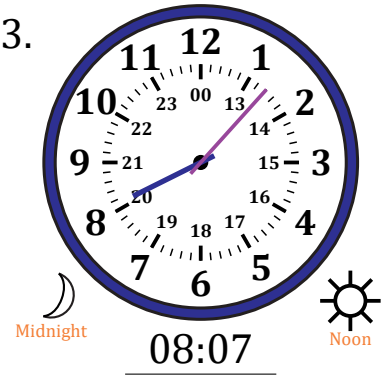

08:07

4. 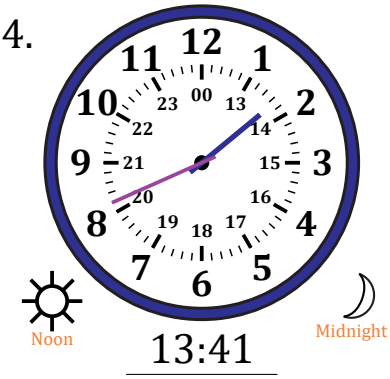

13:41

5. 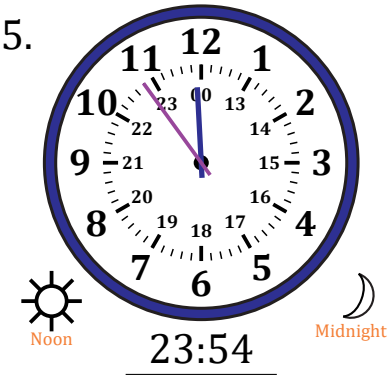

23:54

6. 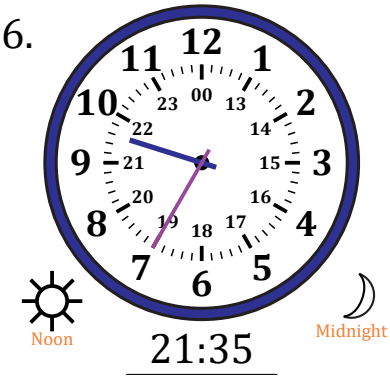

21:35

7. 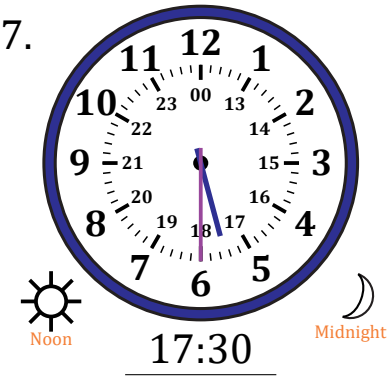

17:30

8. 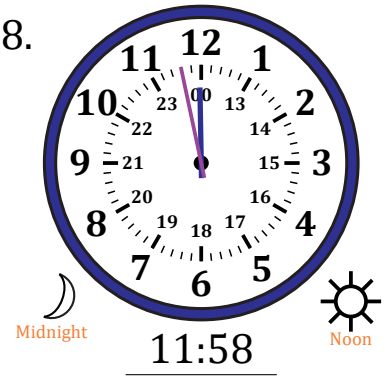

11:58

9. 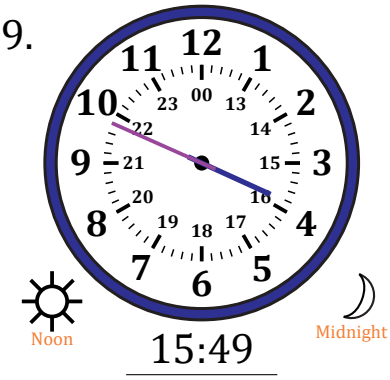

15:49

10. 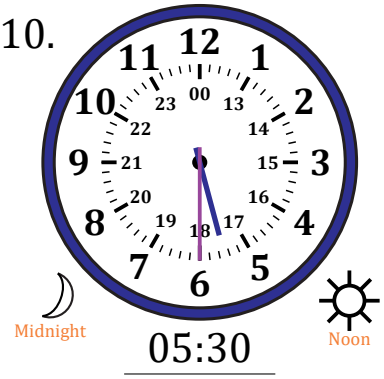

05:30

11. 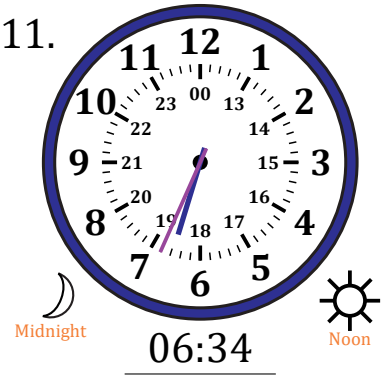

06:34

12. 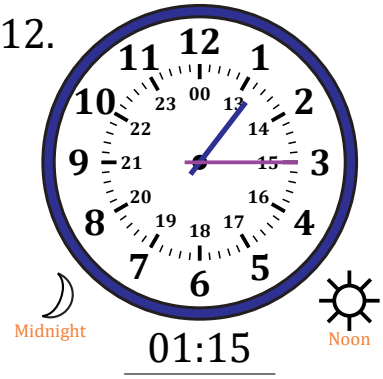

01:15