Reading Time on Analog Clocks (E)

Name: _____ Date: _____

Read each time and write it in the space under the clock.

1.
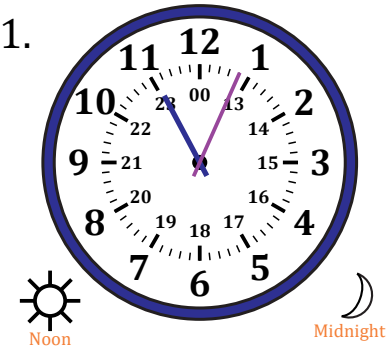

_____

2.
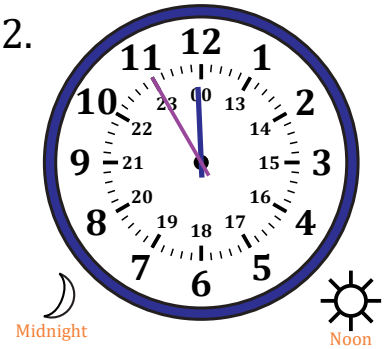

_____

3.
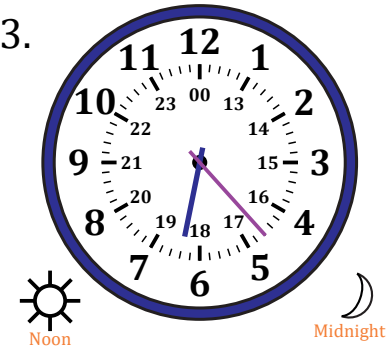

_____

4.
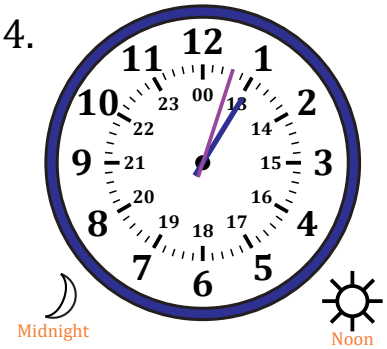

_____

5.
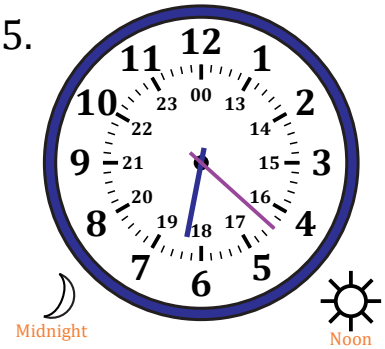

_____

6.
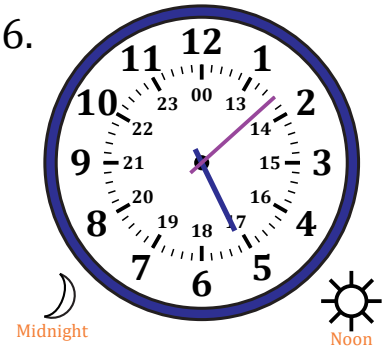

_____

7.
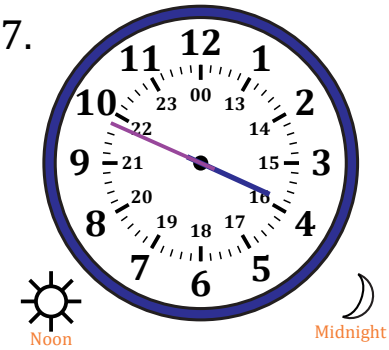

_____

8.
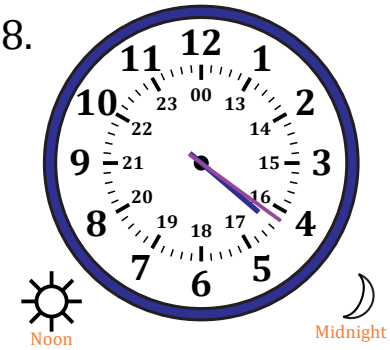

_____

9.
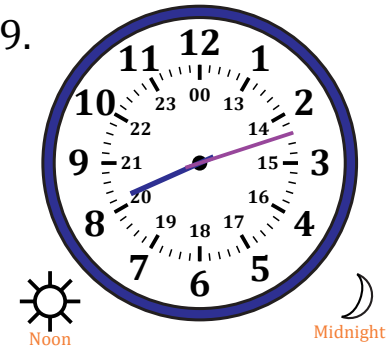

_____

10.
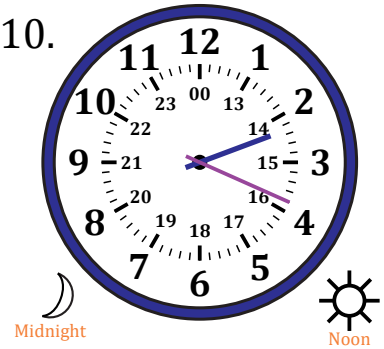

_____

11.
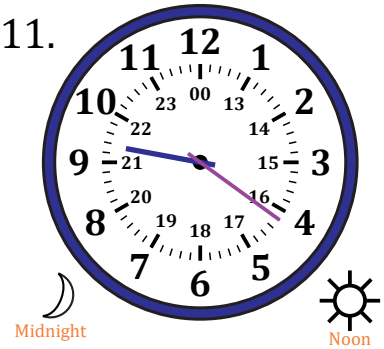

_____

12.
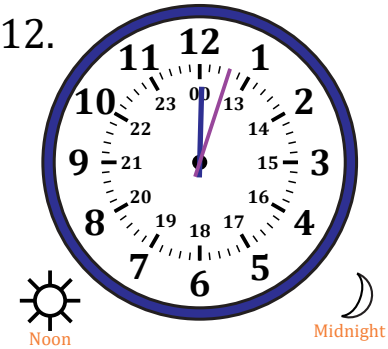

_____

Reading Time on Analog Clocks (E) Answers

Name: _____ Date: _____

Read each time and write it in the space under the clock.

1. 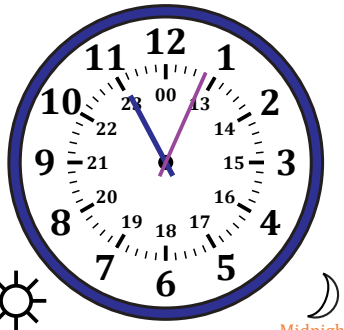

23:04

2. 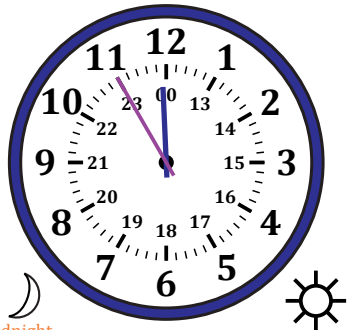

11:55

3. 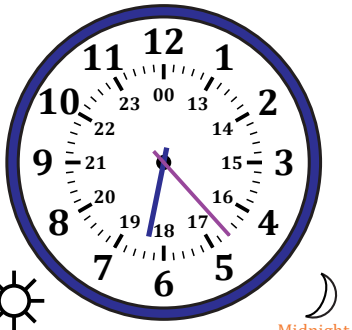

18:23

4. 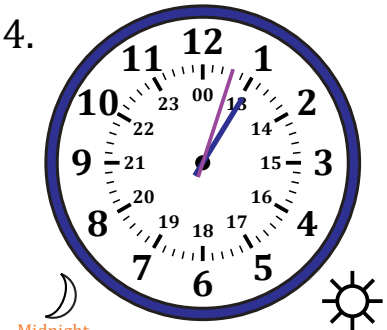

01:03

5. 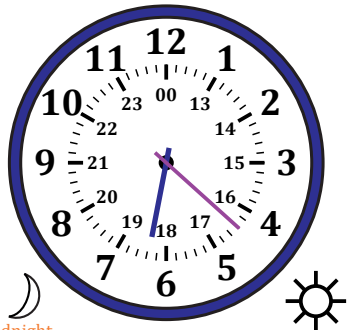

06:22

6. 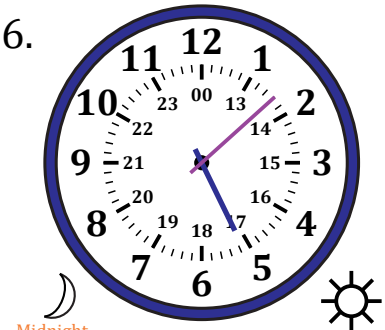

05:08

7. 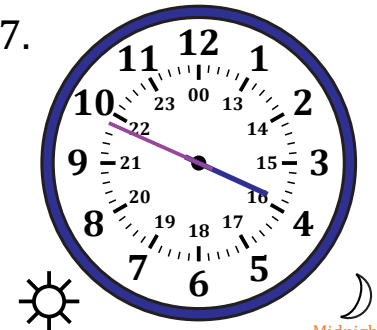

15:49

8. 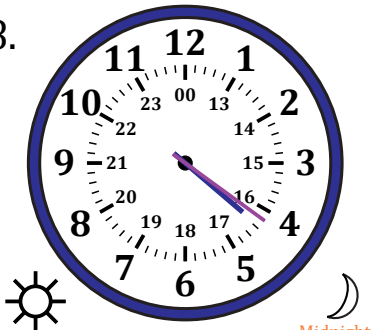

16:21

9. 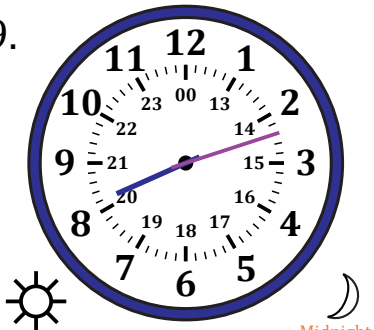

20:12

10. 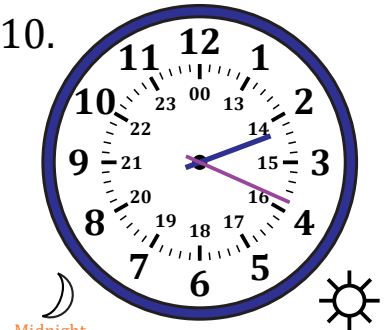

02:19

11. 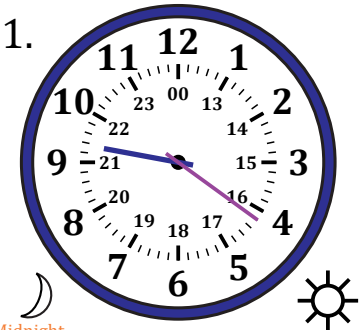

09:21

12. 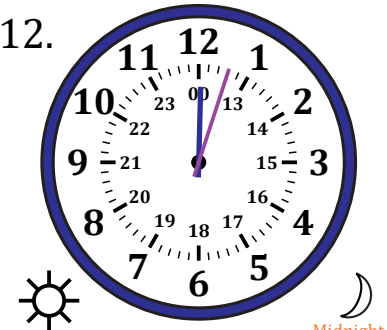

12:03