


Autumn Trees Picture Ratios (H)

Name: _____


Date: _____

Determine each ratio and simplify if necessary.






 :  =

 :  =




 :  =

 :  =



 :  =

 :  =



 :  =


 :  =

Autumn Trees Picture Ratios (H) Answers

Name: _____


Date: _____

Determine each ratio and simplify if necessary.



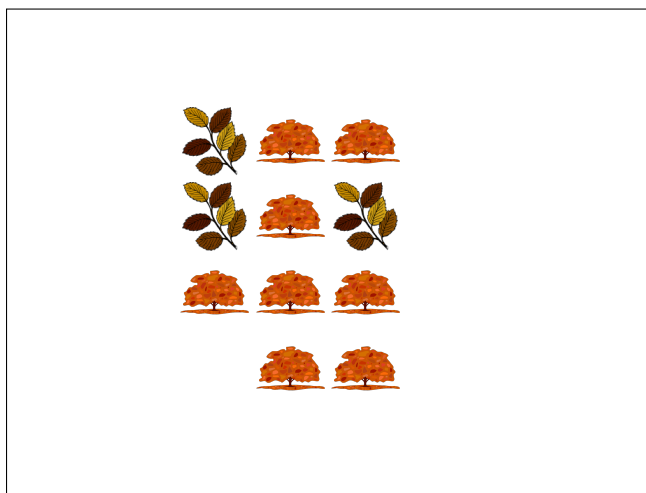
$$\text{orange leaf} : \text{yellow-green leaf} = 19 : 15$$

$$\text{yellow-green leaf} : \text{orange leaf} = 15 : 19$$




$$\text{yellow-orange leaf} : \text{orange leaf} = 11 : 5$$

$$\text{orange leaf} : \text{yellow-orange leaf} = 5 : 11$$



$$\text{orange tree} : \text{green/brown tree} = 3 : 8$$

$$\text{green/brown tree} : \text{orange tree} = 8 : 3$$



$$\text{acorn} : \text{yellow tree} = 7 : 2$$

$$\text{yellow tree} : \text{acorn} = 2 : 7$$