Autumn Trees Picture Ratios (I)

Name: _____ Date: _____

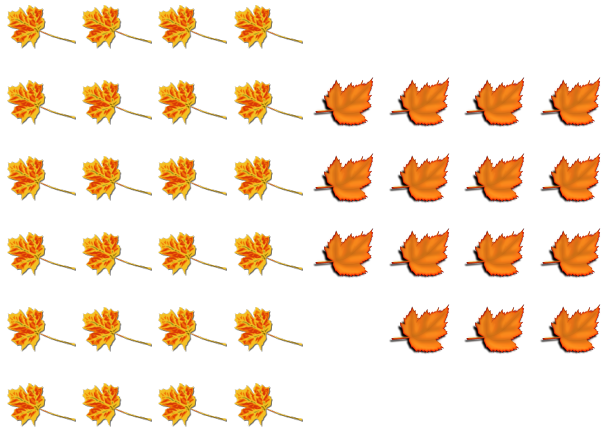

Determine each ratio and simplify if necessary.

: =

: =

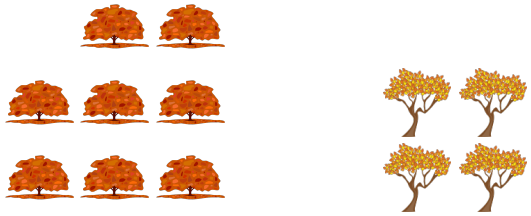

: =

: =

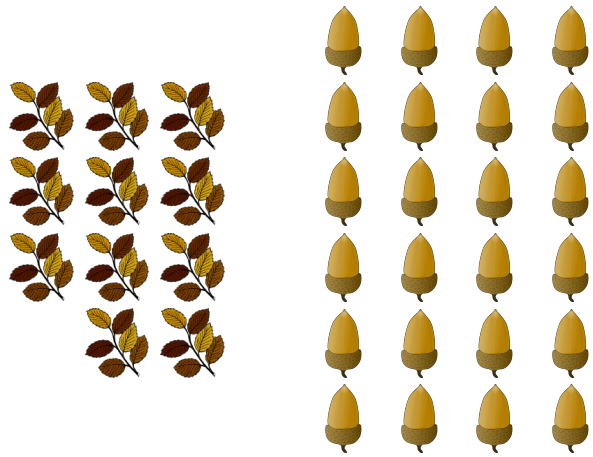

: =

: =

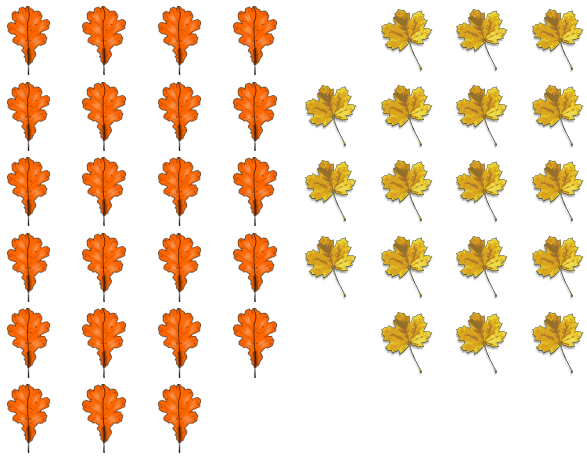

: =

: =

Autumn Trees Picture Ratios (I) Answers

Name: _____ Date: _____

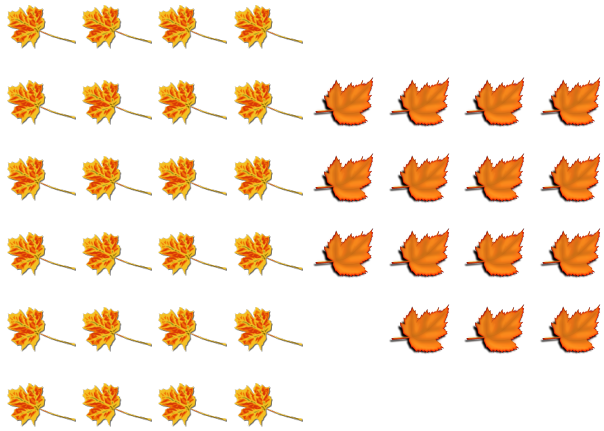

Determine each ratio and simplify if necessary.

: = 24 : 15 = 8 : 5

: = 15 : 24 = 5 : 8

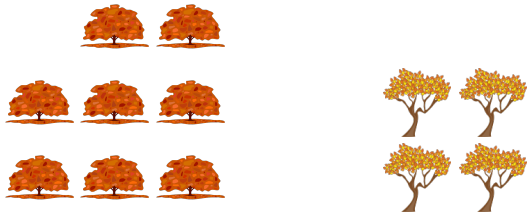

: = 8 : 4 = 2 : 1

: = 4 : 8 = 1 : 2

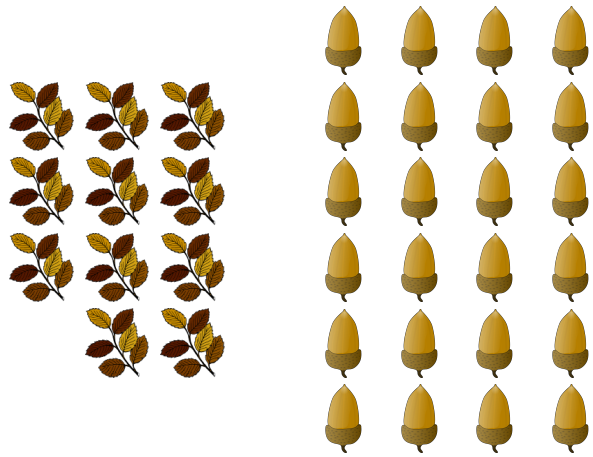

: = 11 : 24

: = 24 : 11

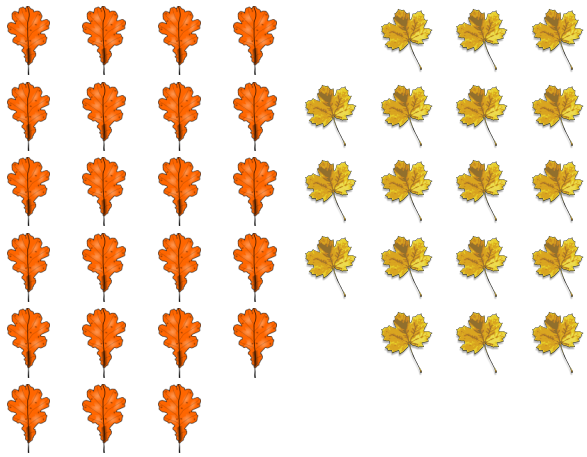

: = 23 : 18

: = 18 : 23