Counting by 11's (G)

Fill in the blanks.

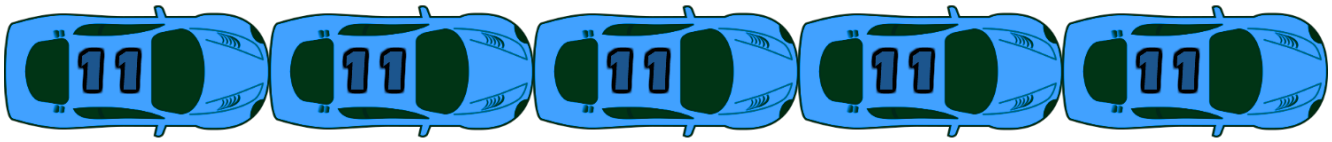

11 22 __ 44 __

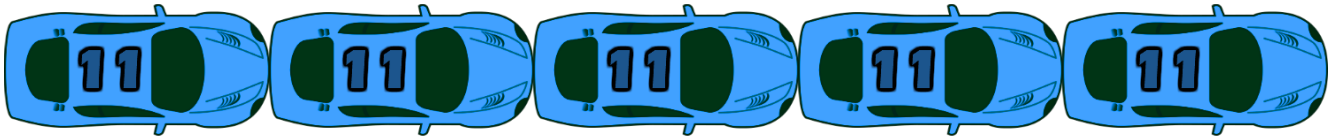

66 __ __ __ 110

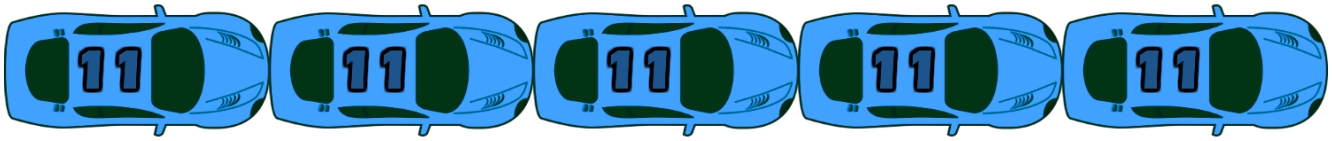

____ ____ ____ 154 ____

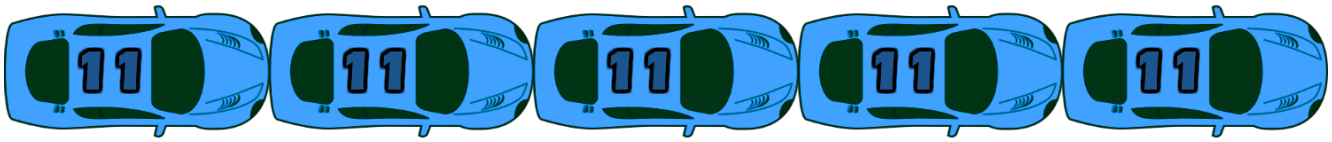

176 187 ____ ____ ____

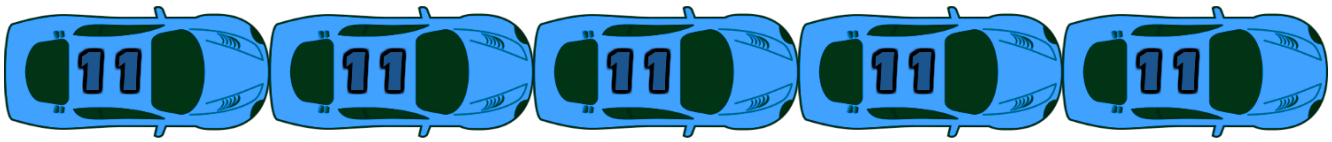

____ ____ ____ ____ ____

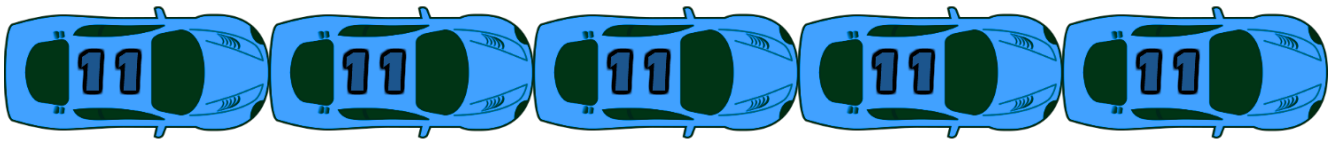

____ ____ ____ ____ ____

Images from Openclipart.org

Counting by 11's (G) Answers

Fill in the blanks.

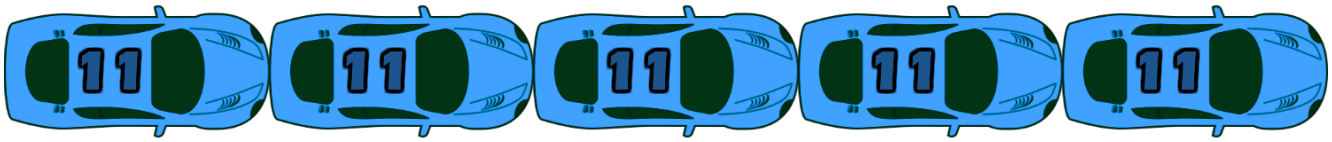

11 22 33 44 55

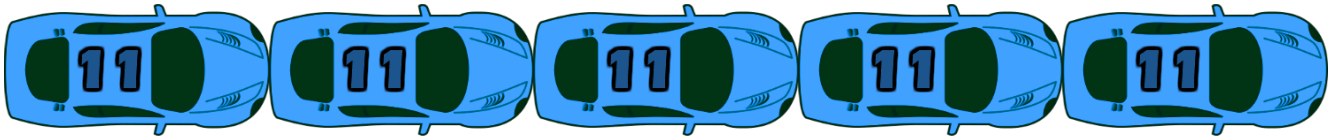

66 77 88 99 110

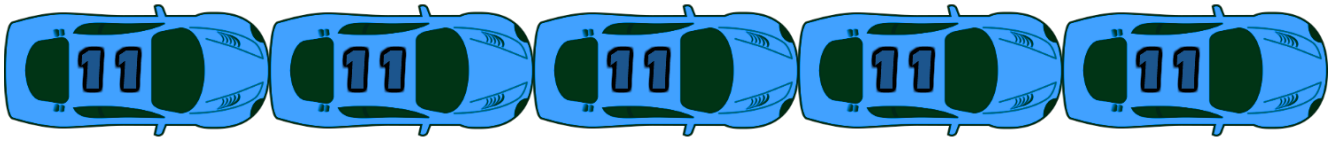

121 132 143 154 165

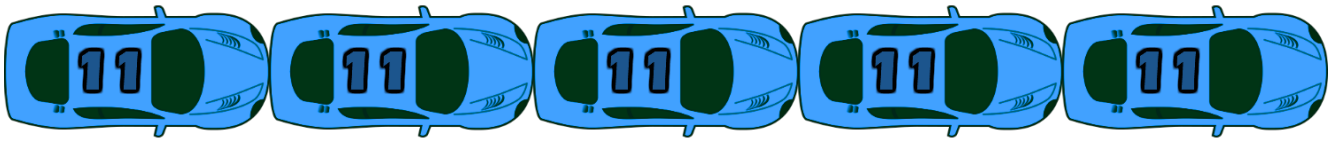

176 187 198 209 220

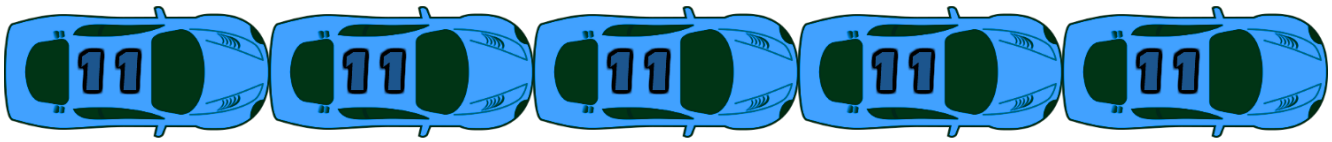

231 242 253 264 275

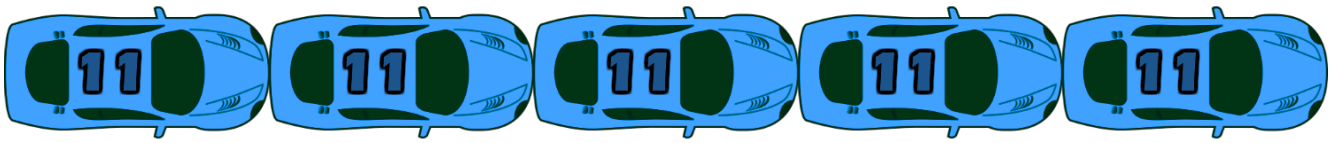

286 297 308 319 330

Images from Openclipart.org