Counting by 11's (F)

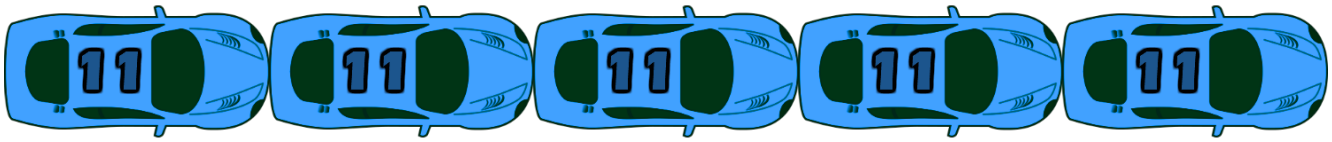

Fill in the blanks.

11 ___ ___ ___ ___

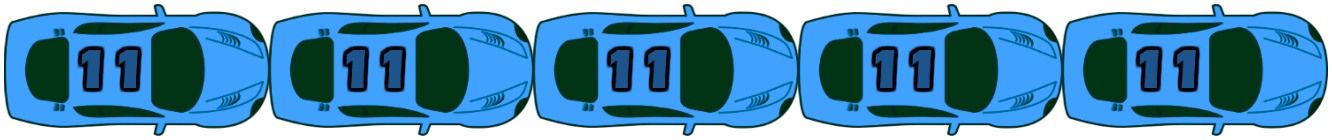

___ 77 ___ 99 110

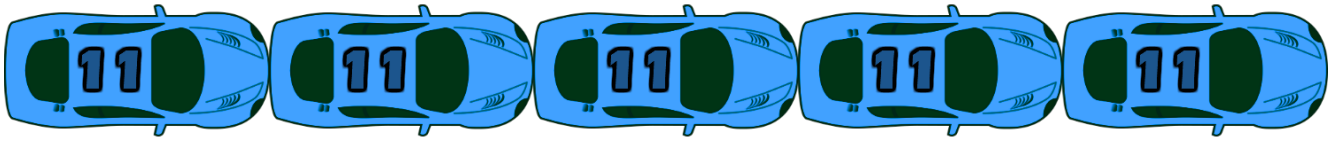

121 132 ____ ____ ____

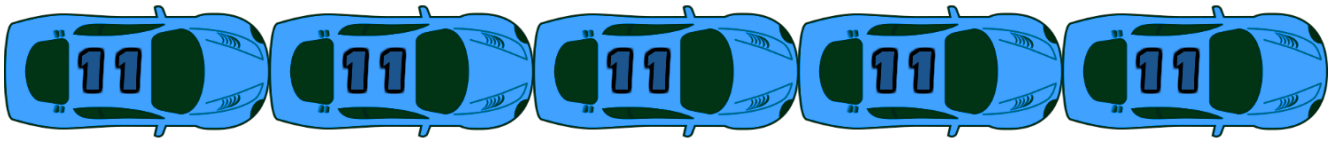

176 187 198 ____ ____

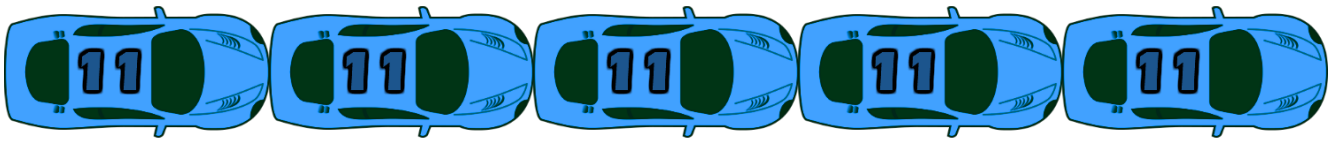

____ 242 ____ ____ ____

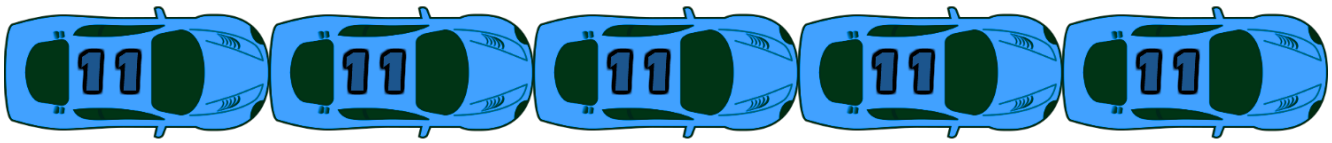

____ 297 ____ ____ ____

Images from Openclipart.org