Counting by 9's (D)

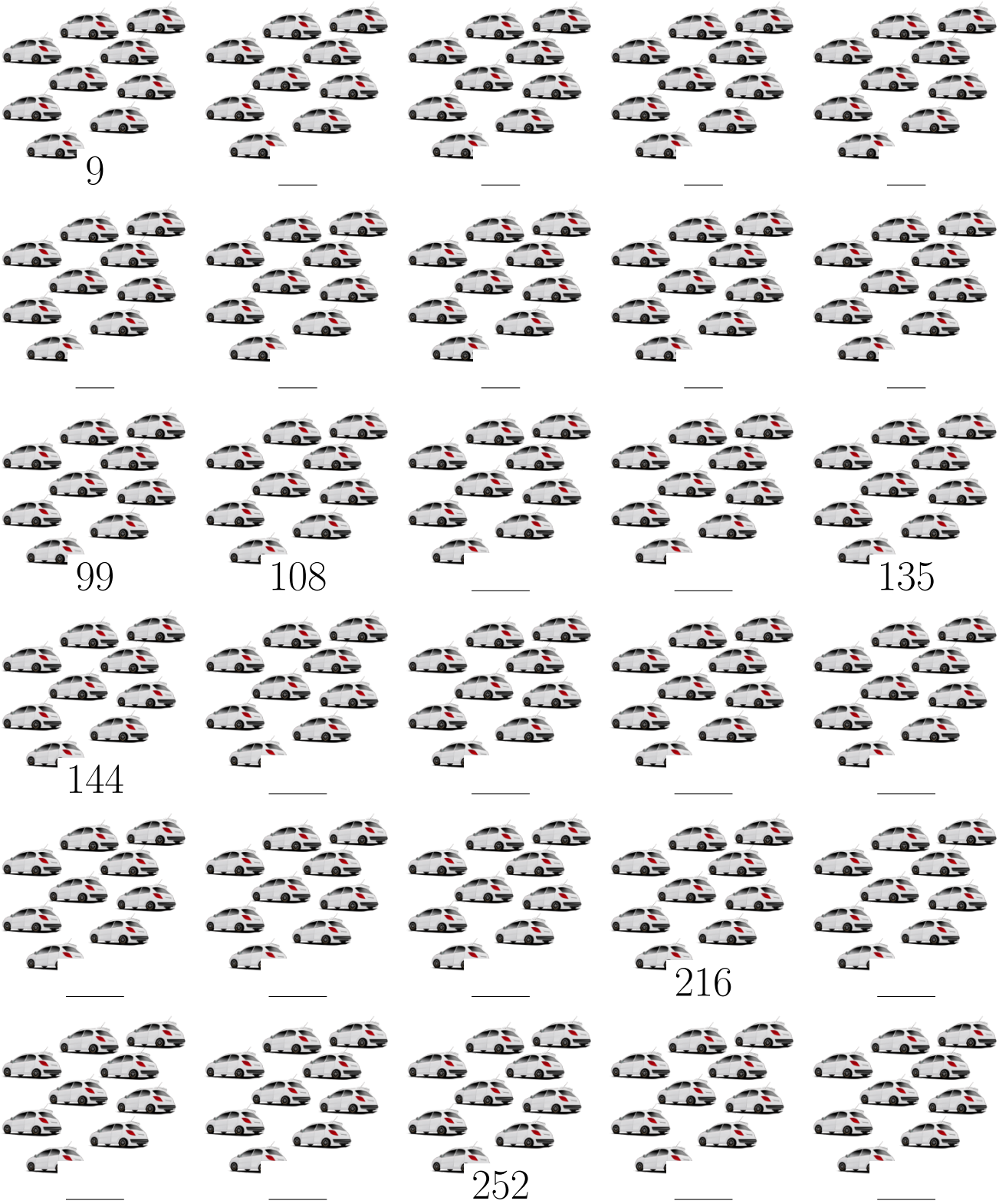

Fill in the blanks.

Images from Openclipart.org