Counting by 7's (C)

Fill in the blanks.

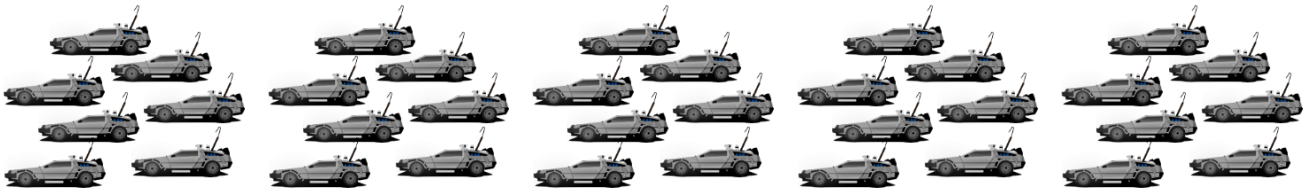

7 ___ ___ ___ ___

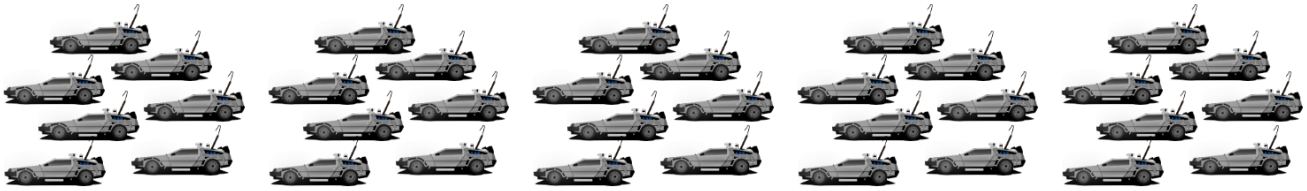

___ 49 ___ ___ 70

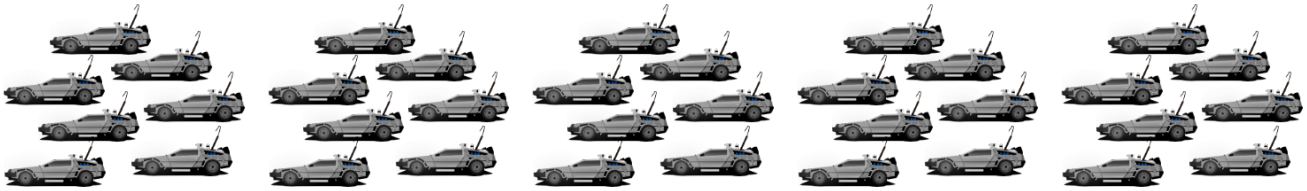

___ ___ ___ ___ 105

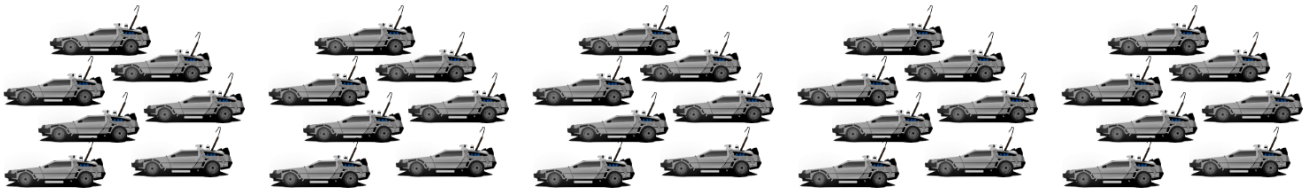

___ 119 ___ 133 140

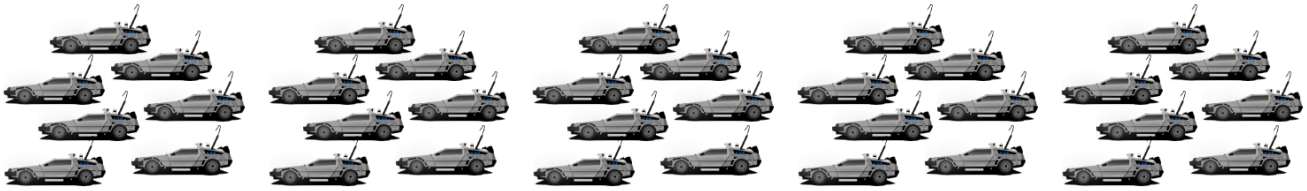

___ ___ 161 ___ ___

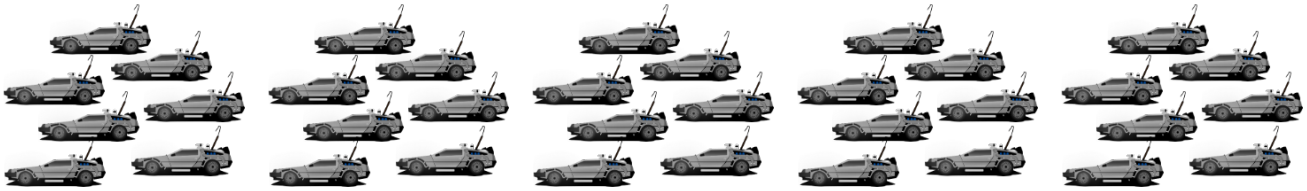

182 189 ___ ___ 210

Images from Openclipart.org