Counting Animals (H)

Count the number of animals in each group.

____

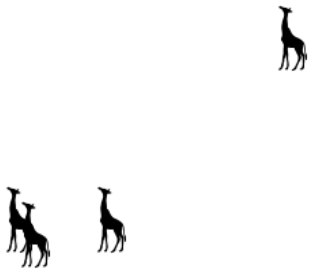

____

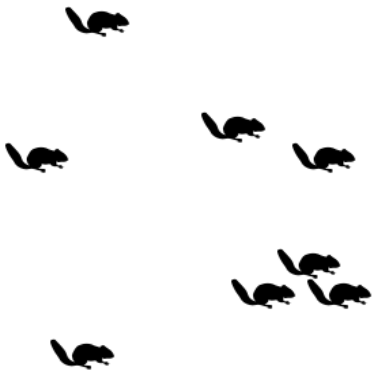

____

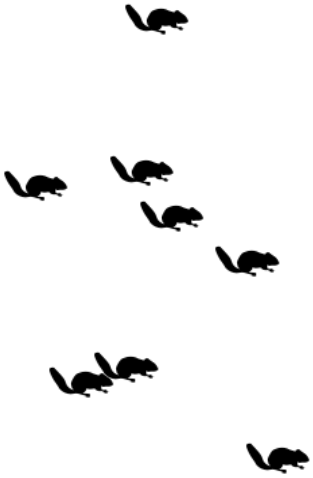

____

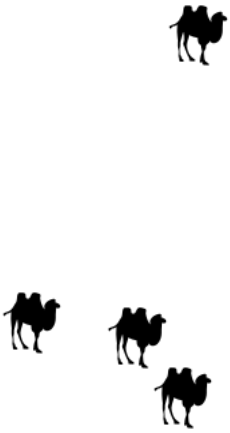

Counting Animals (H) Answers

Count the number of animals in each group.

4

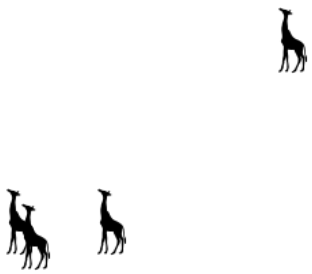

8

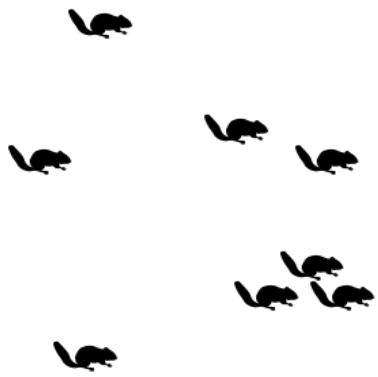

8

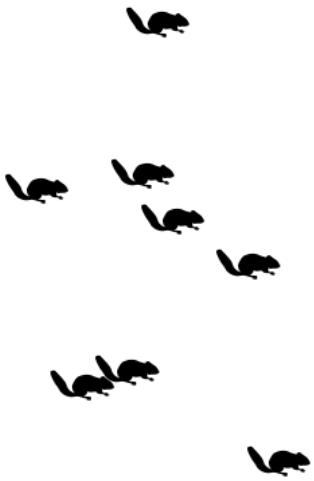

4

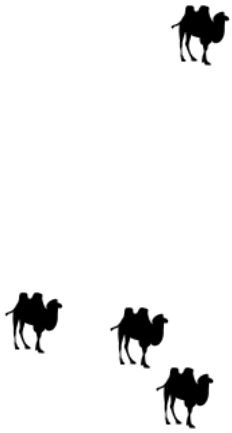