# Counting Animals (F)

Count the number of animals in each group.

____

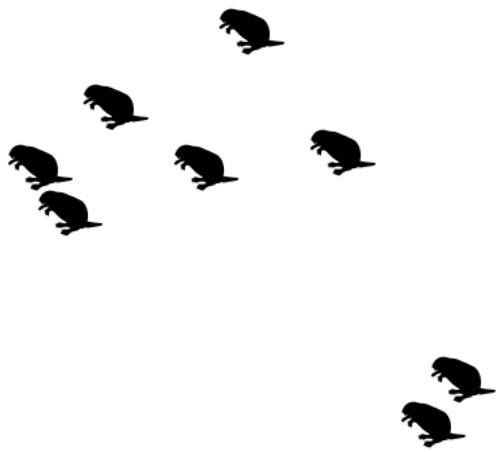

____

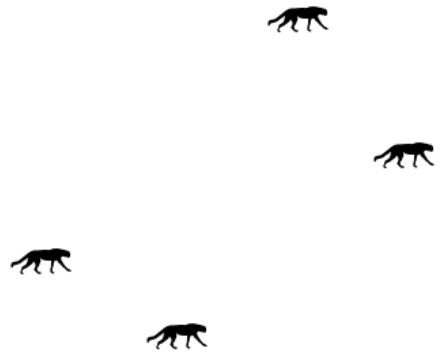

____

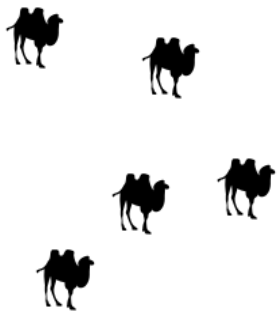

____

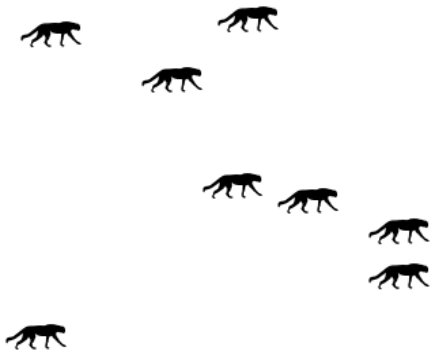

# Counting Animals (F) Answers

Count the number of animals in each group.

8

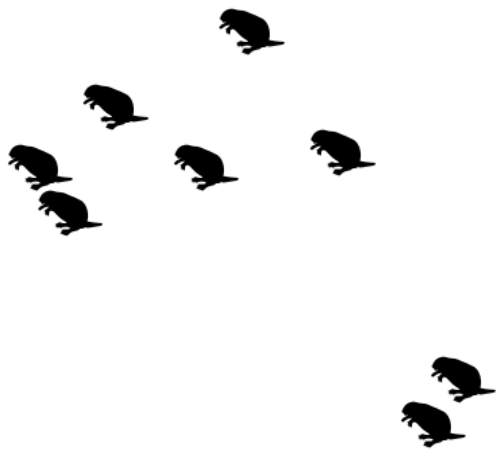

4

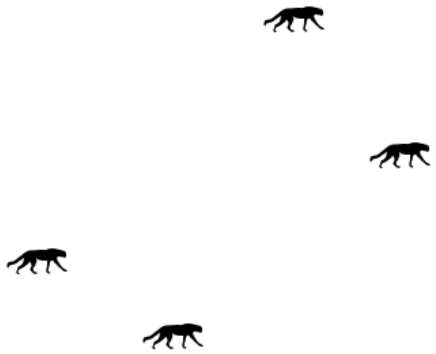

5

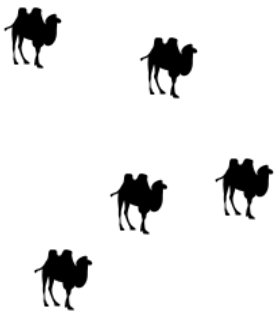

8

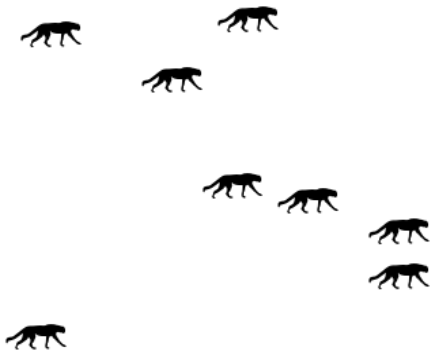