Counting Animals (E)

Count the number of animals in each group.

____

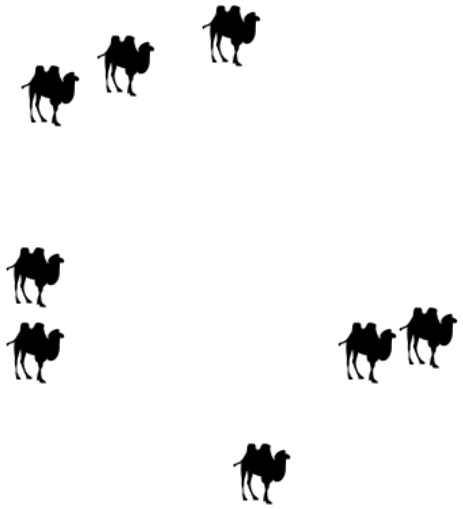

____

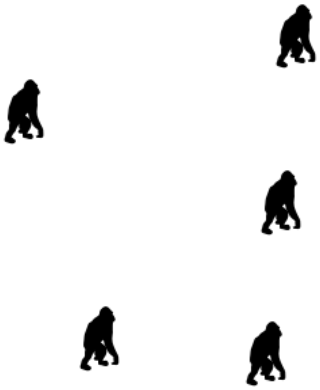

____

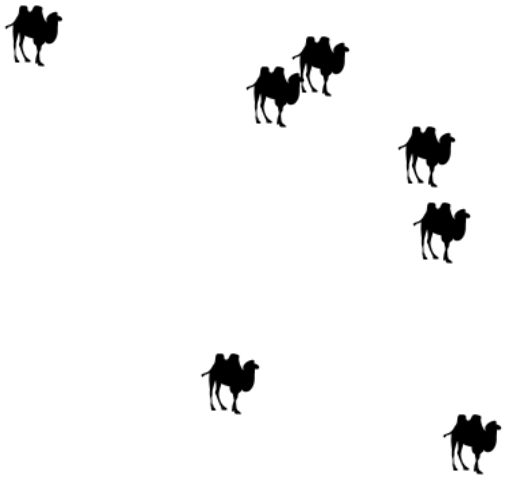

____

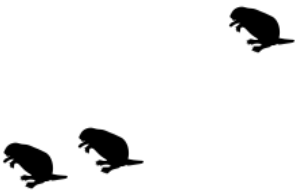

Counting Animals (E) Answers

Count the number of animals in each group.

8

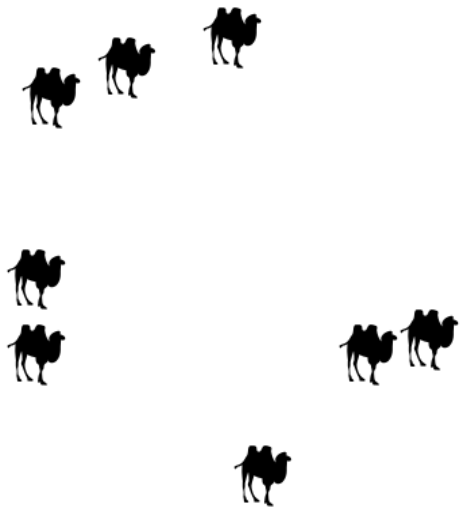

5

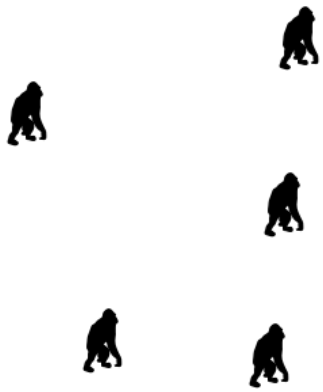

7

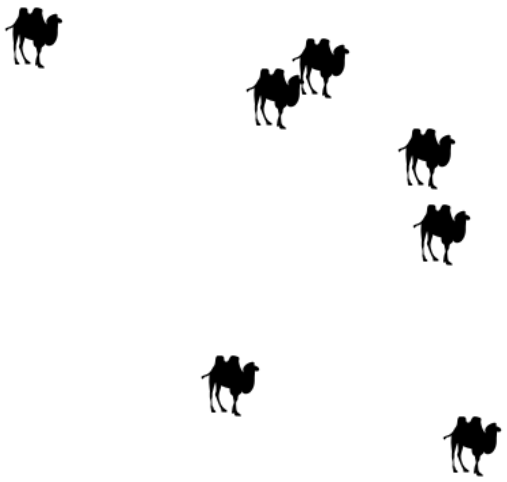

3

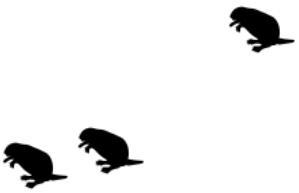