Counting Animals (D)

Count the number of animals in each group.

____

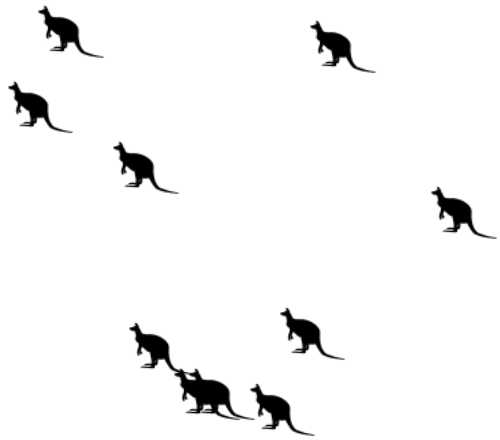

____

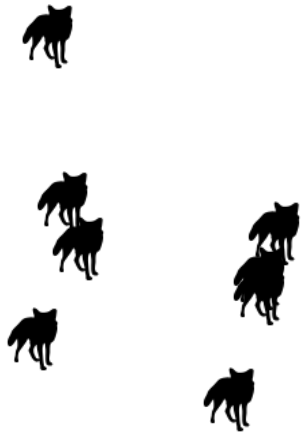

____

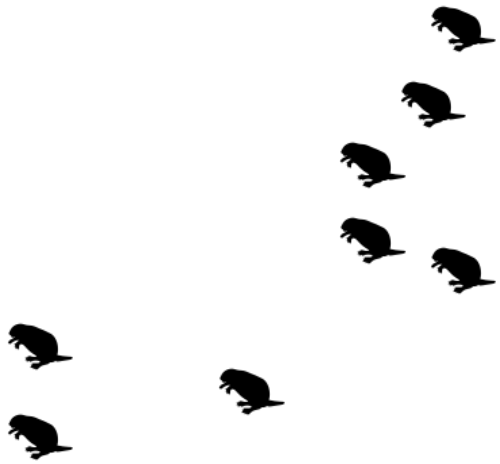

____

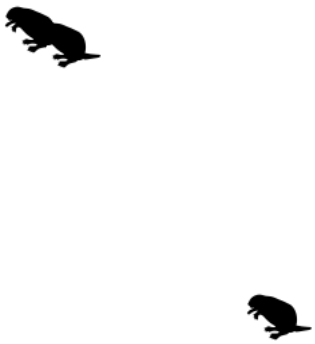

Counting Animals (D) Answers

Count the number of animals in each group.

10

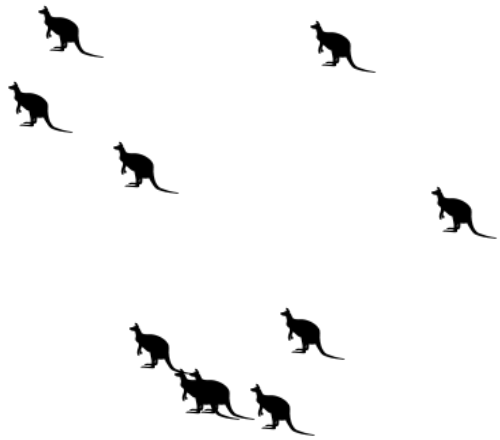

8

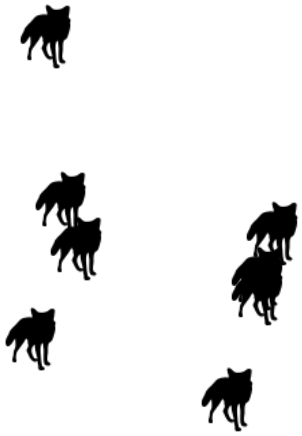

8

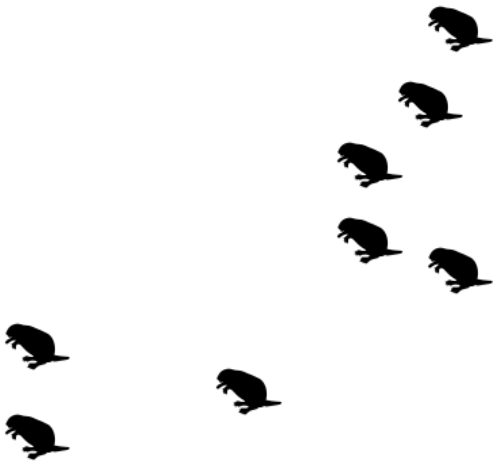

3

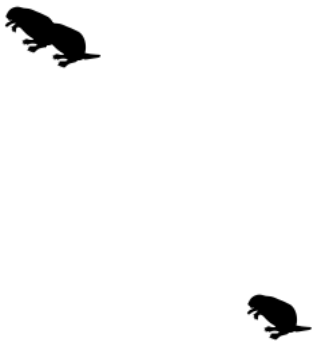