Counting Animals (C)

Count the number of animals in each group.

____

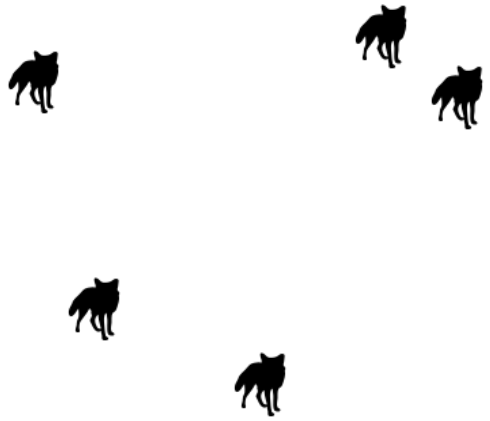

____

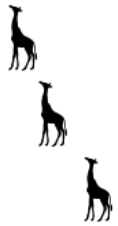

____

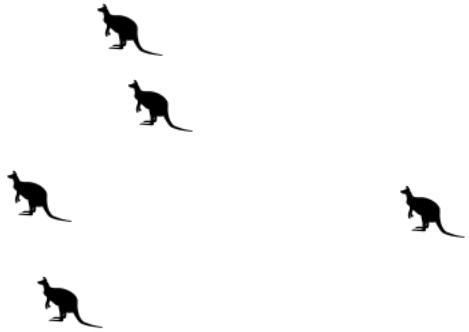

____

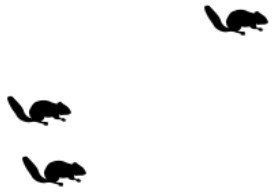

Counting Animals (C) Answers

Count the number of animals in each group.

5

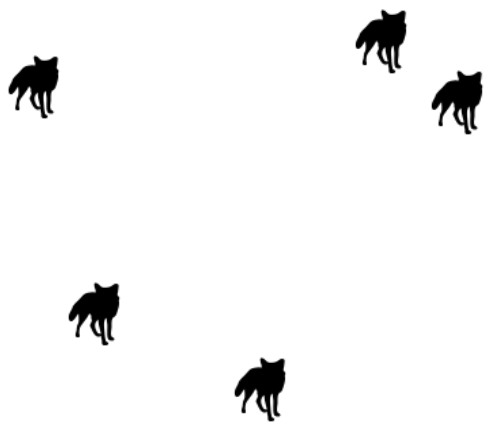

3

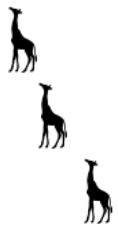

5

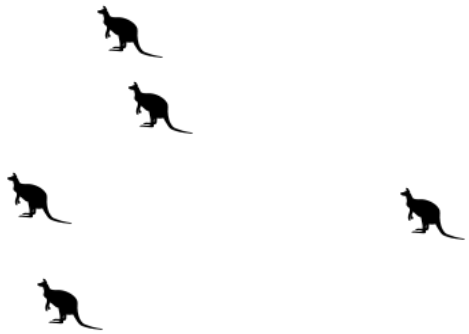

3

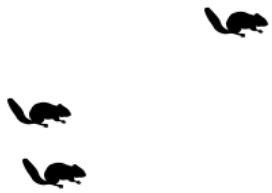