# Counting Animals (I)

Count the number of animals in each group.

____

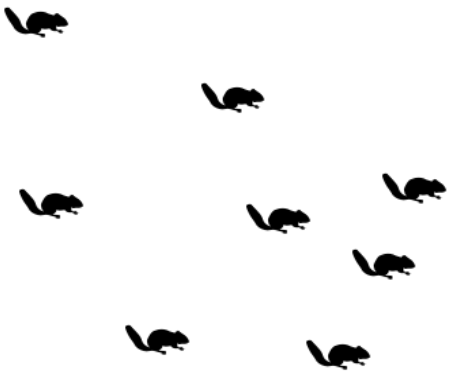

____

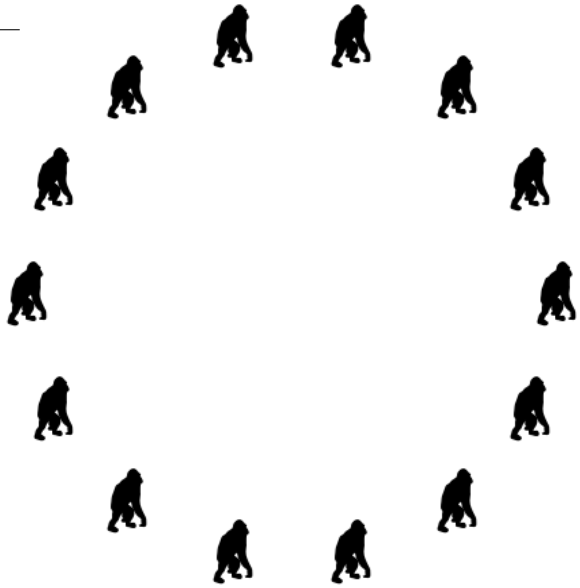

____

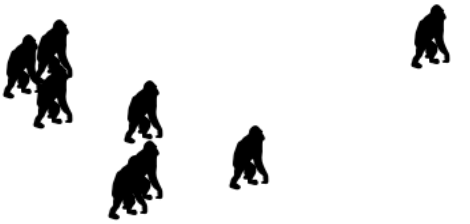

____

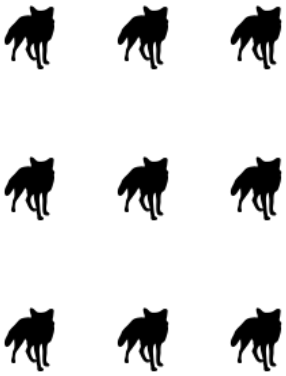

# Counting Animals (I) Answers

Count the number of animals in each group.

8

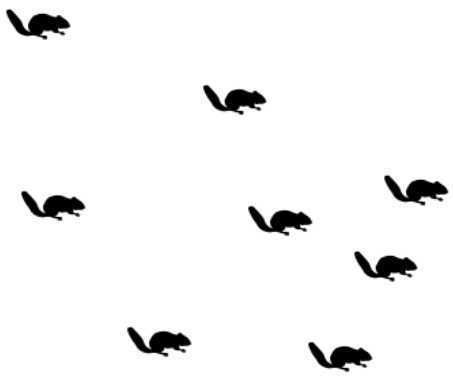

14

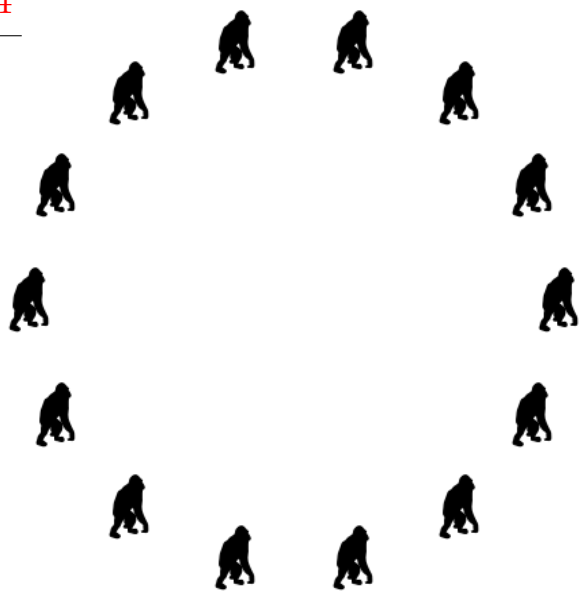

10

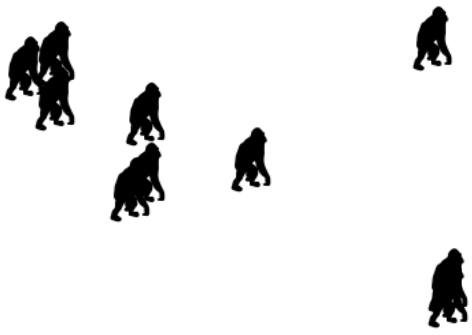

9

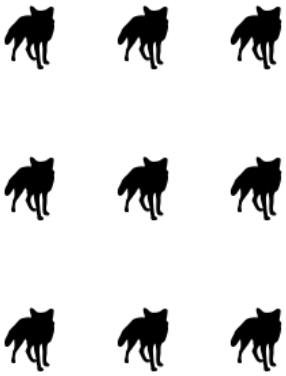