Counting Animals (D)

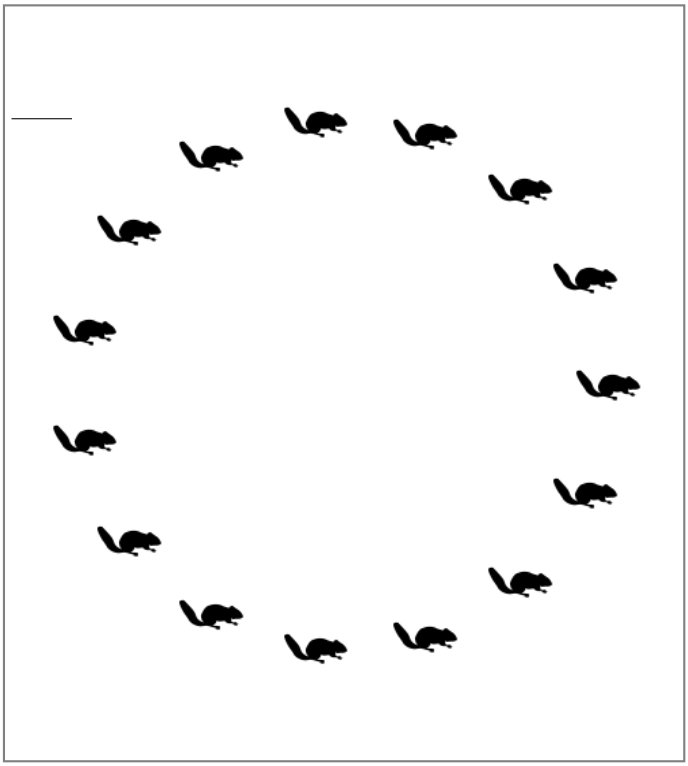

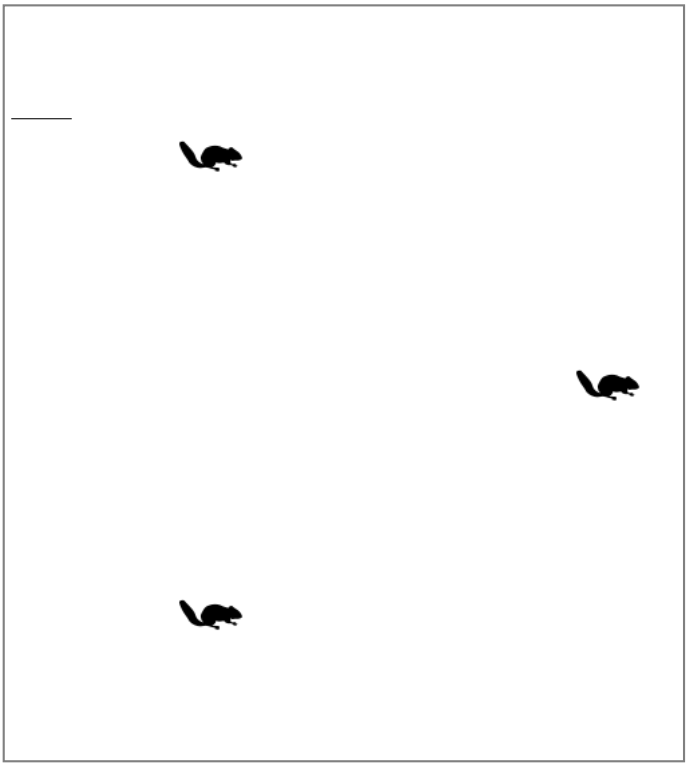

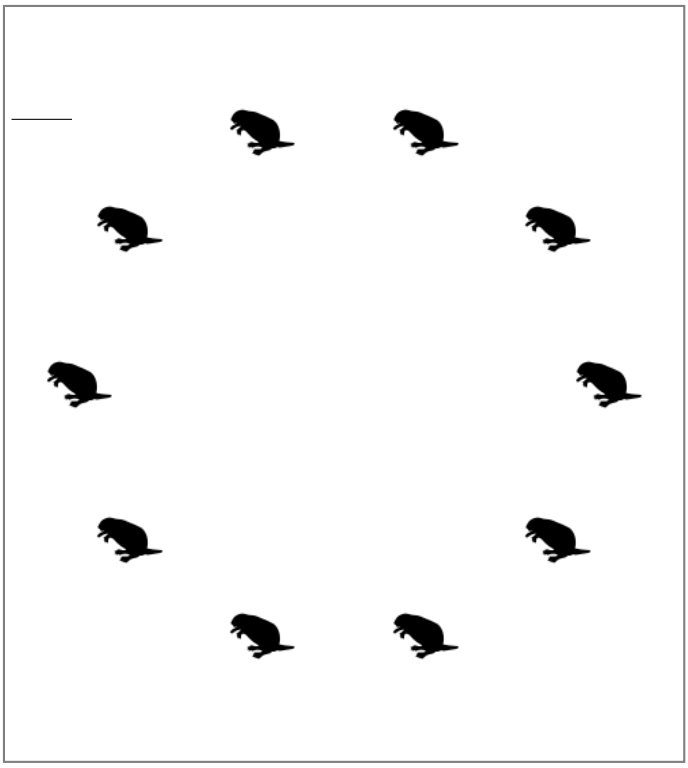

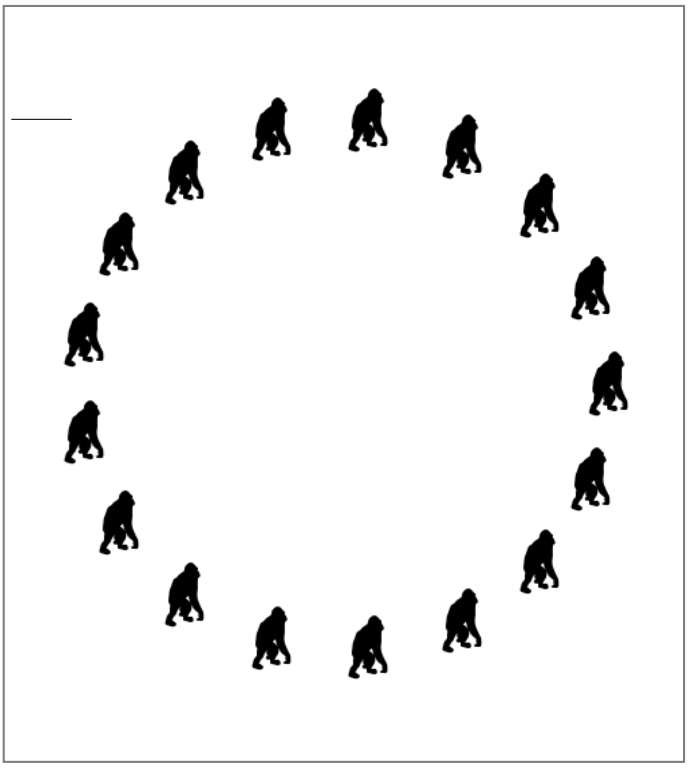

Count the number of animals in each group.

Counting Animals (D) Answers

Count the number of animals in each group.

15

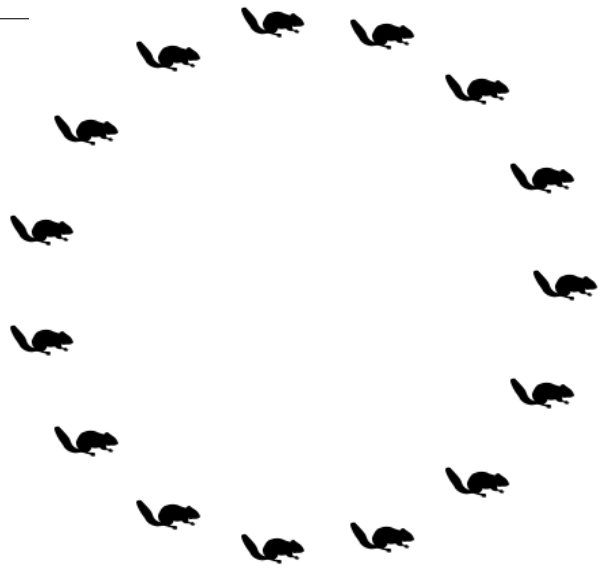

3

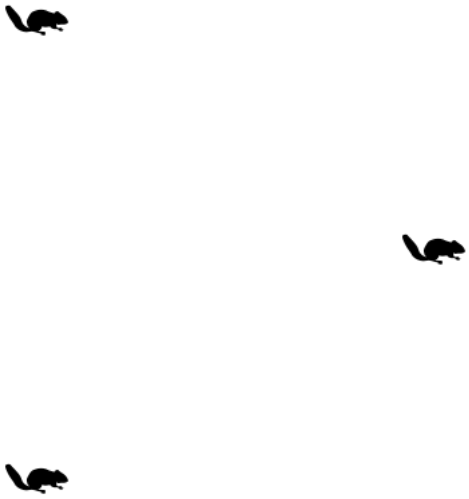

10

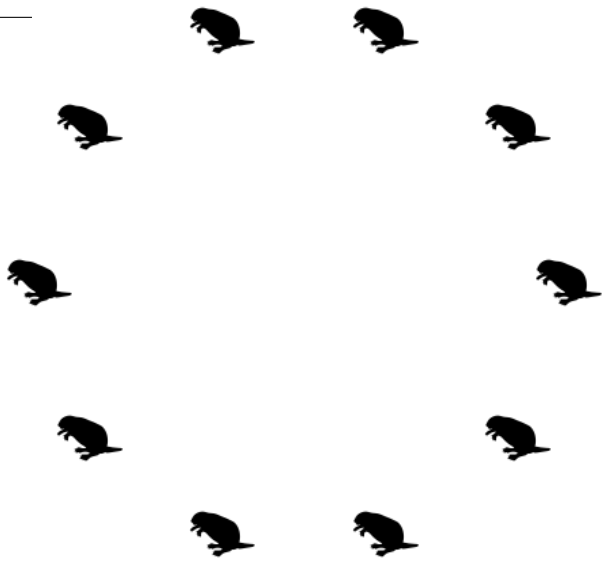

17

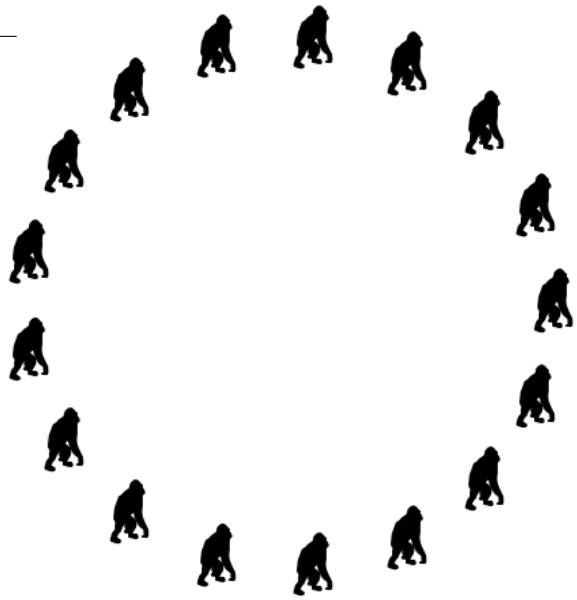