Counting Animals (B)

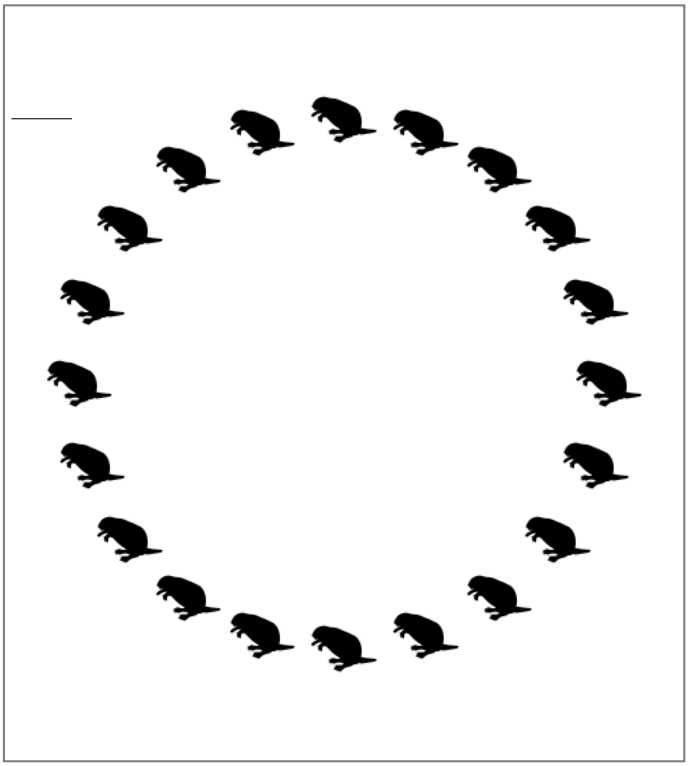

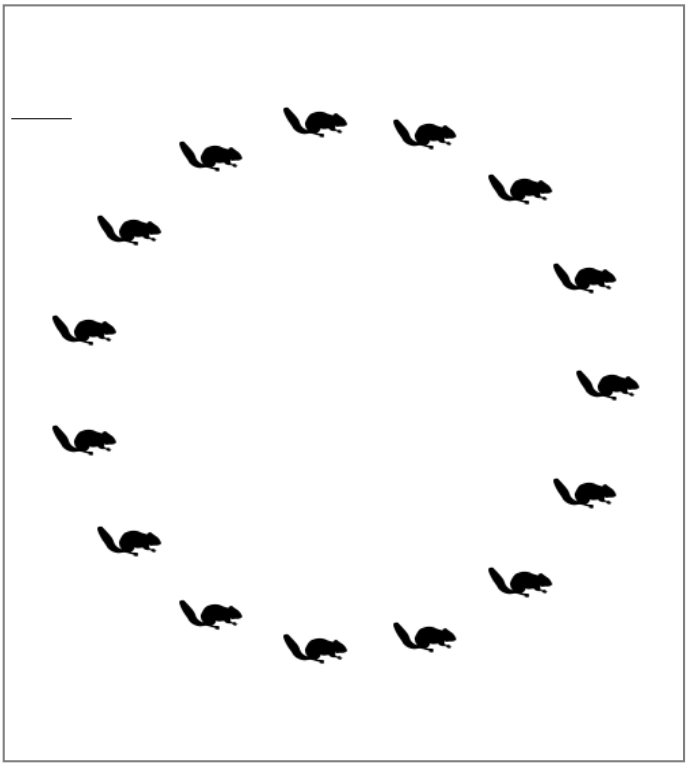

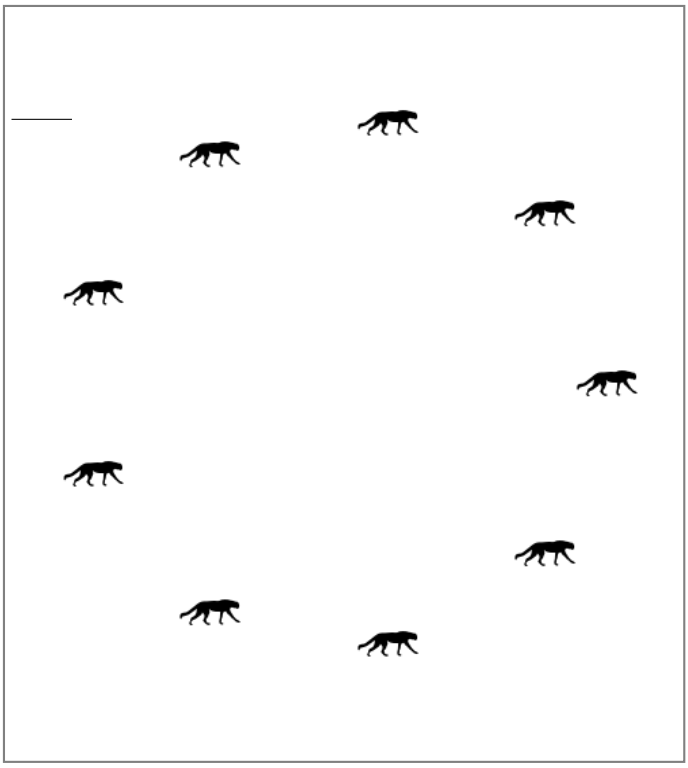

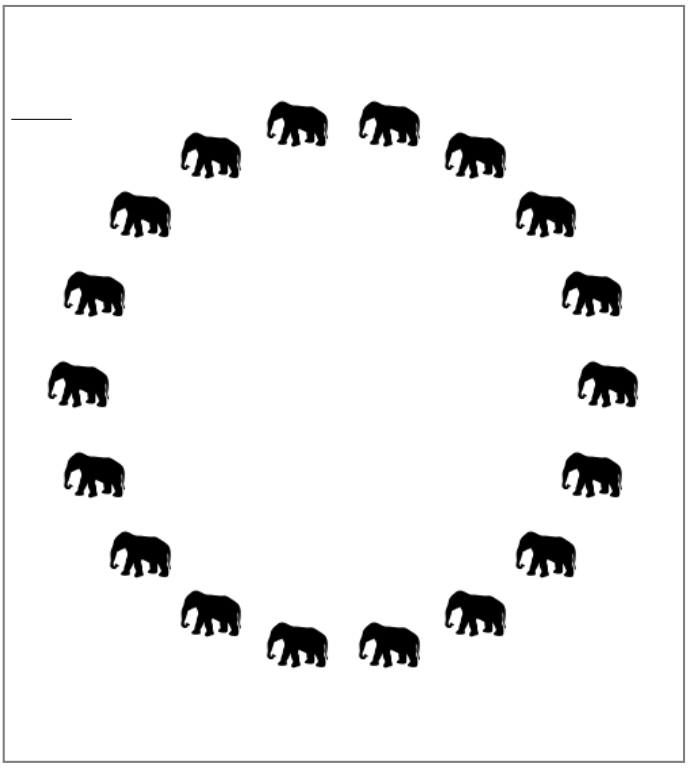

Count the number of animals in each group.

Counting Animals (B) Answers

Count the number of animals in each group.

20

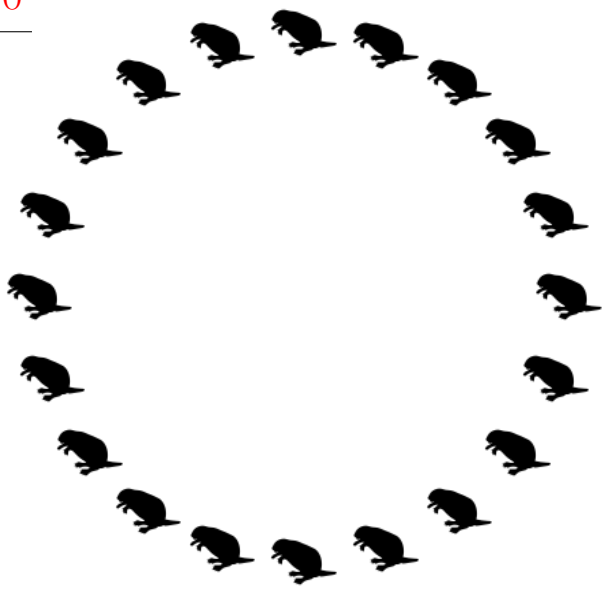

15

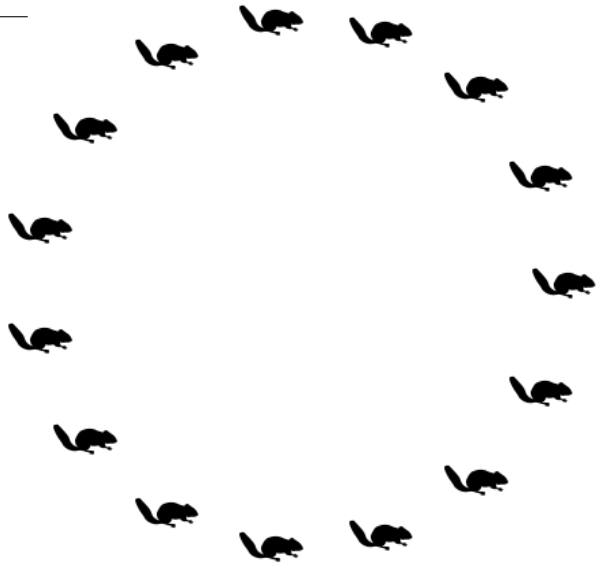

9

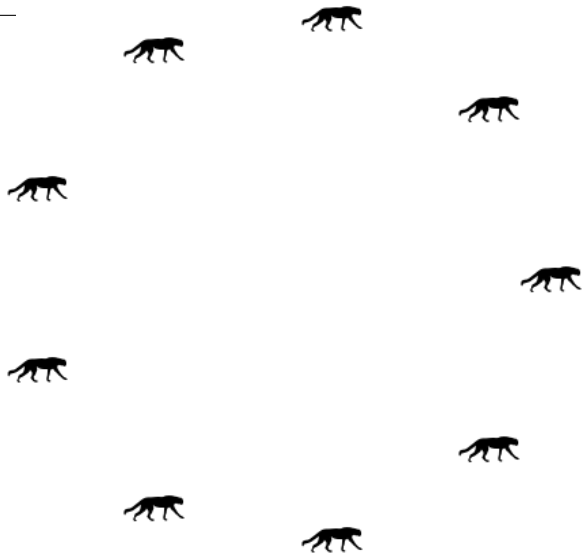

18

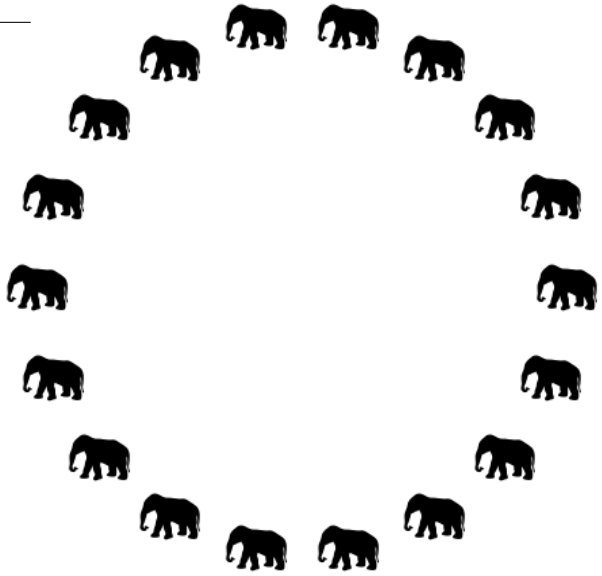