Placing Numbers on Number Lines (I)

Name: _____ Date: _____ Score: _____

Draw a star at the place on the number line where you would find each number.

77 918

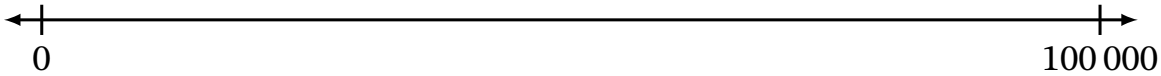

37 106

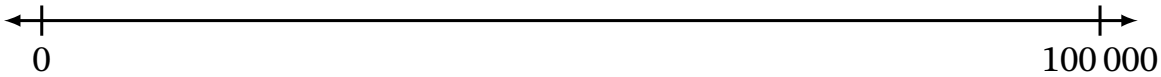

65 921

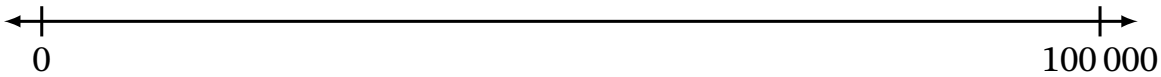

3931

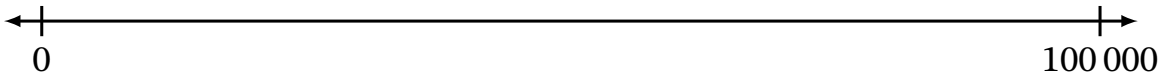

42 410

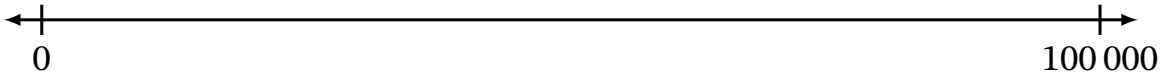

16 931

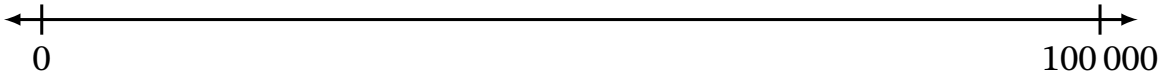

53 009

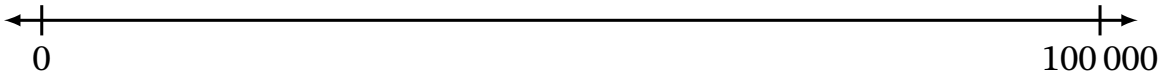

85 348

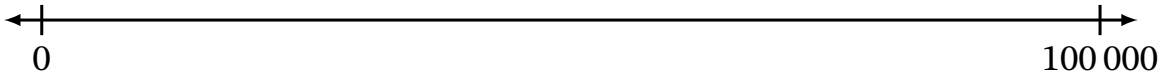

26 237

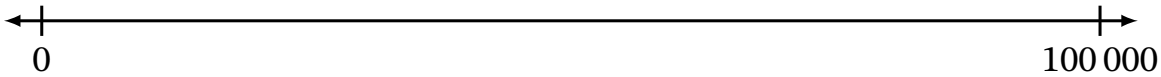

98 714

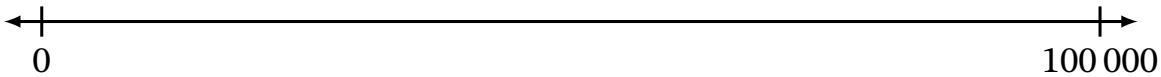

Placing Numbers on Number Lines (I) Answers

Name: _____ Date: _____ Score: _____

Draw a star at the place on the number line where you would find each number.

77 918

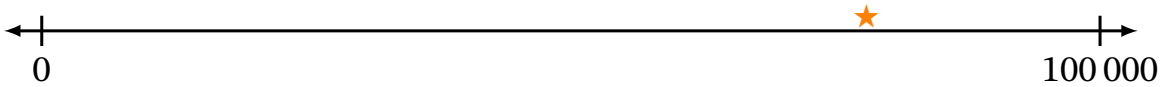

37 106

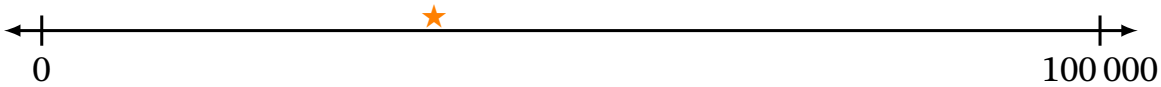

65 921

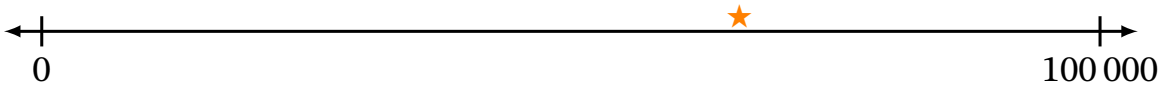

3931

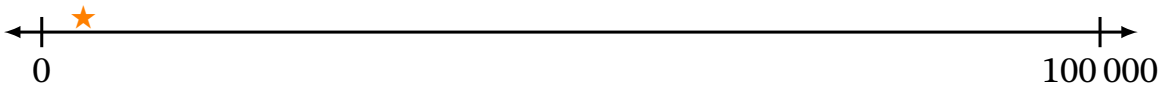

42 410

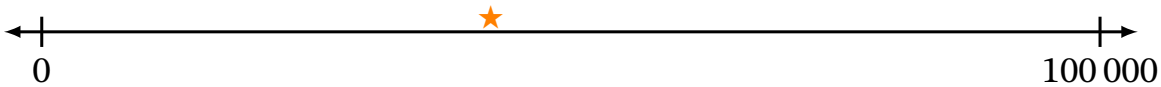

16 931

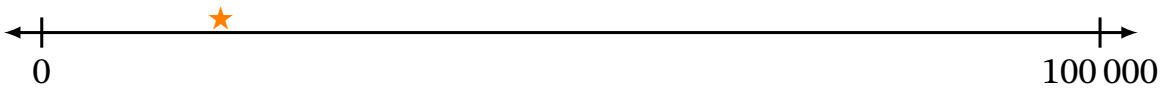

53 009

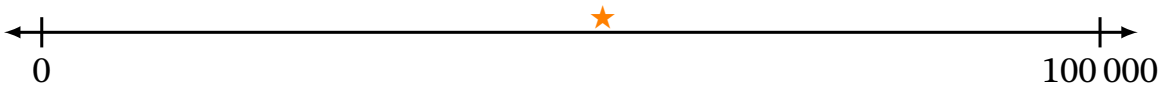

85 348

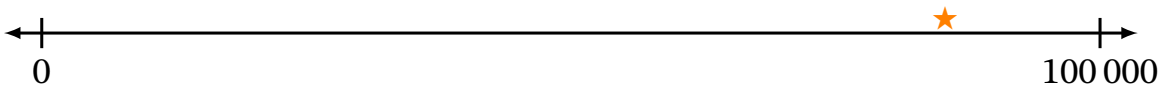

26 237

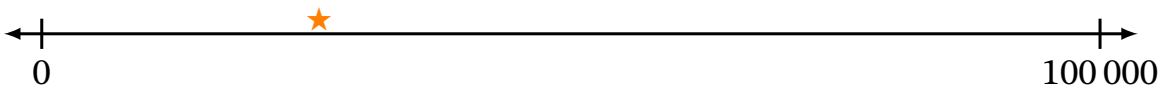

98 714

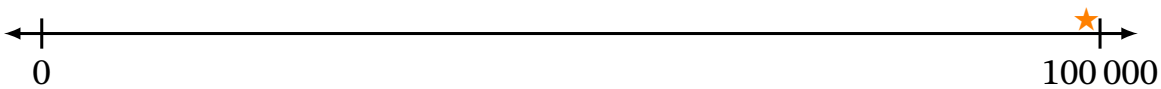