Placing Numbers on Number Lines (H)

Name: _____ Date: _____ Score: _____

Draw a star at the place on the number line where you would find each number.

68 778

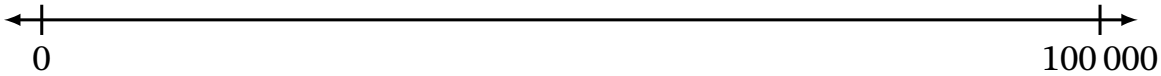

9288

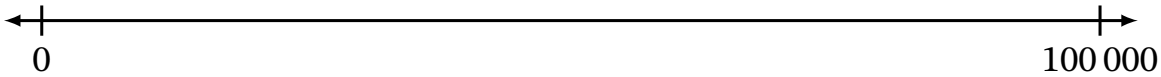

95 933

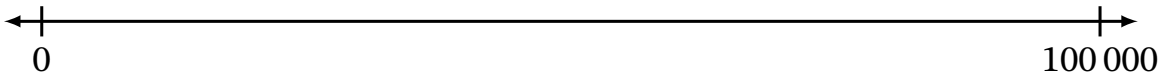

20 728

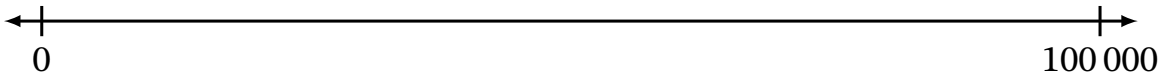

78 014

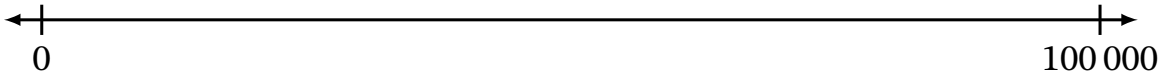

85 160

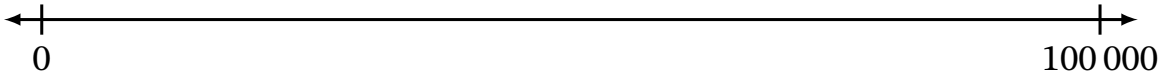

17 432

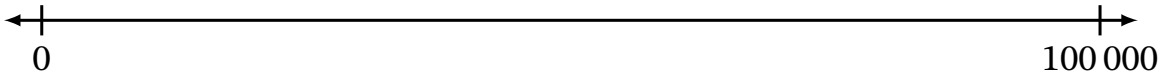

59 426

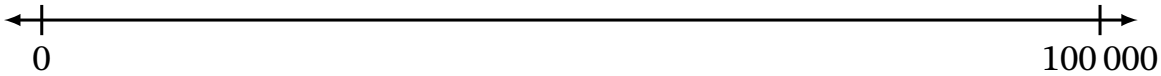

47 262

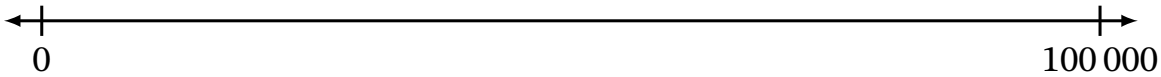

36 676

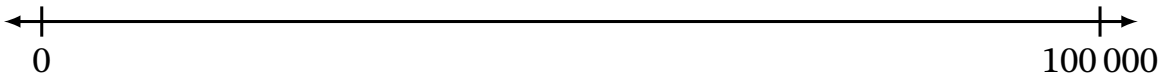

Placing Numbers on Number Lines (H) Answers

Name: _____ Date: _____ Score: _____

Draw a star at the place on the number line where you would find each number.

68 778

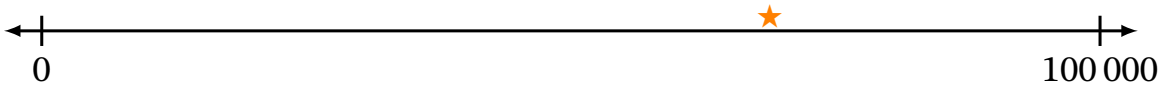

9288

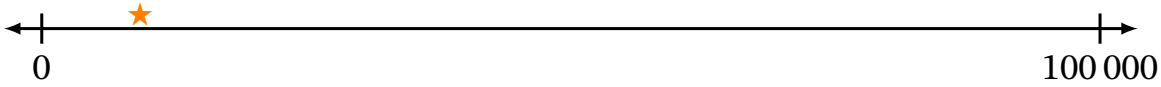

95 933

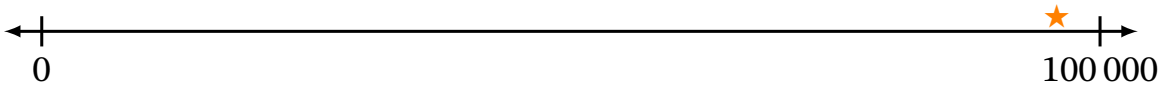

20 728

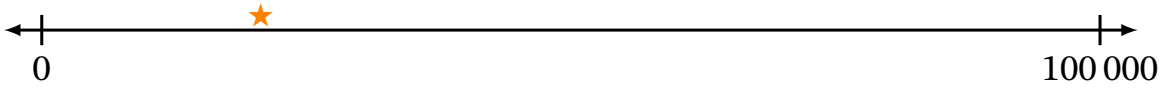

78 014

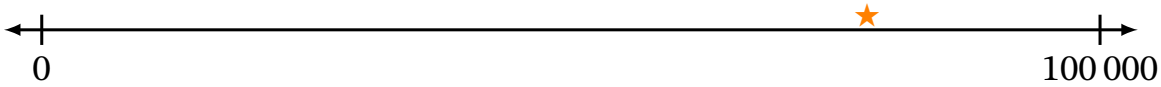

85 160

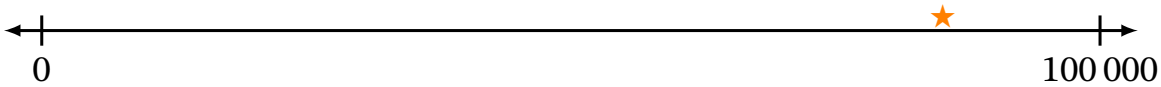

17 432

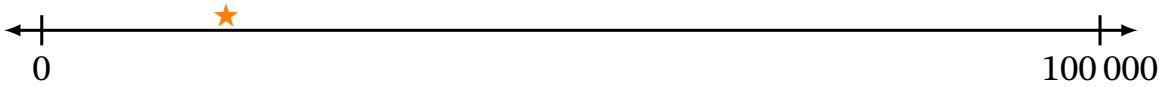

59 426

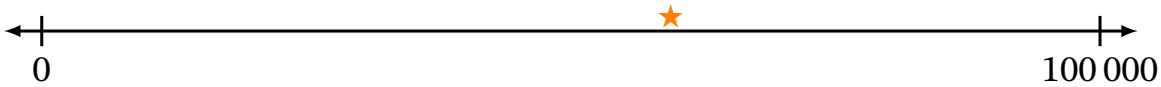

47 262

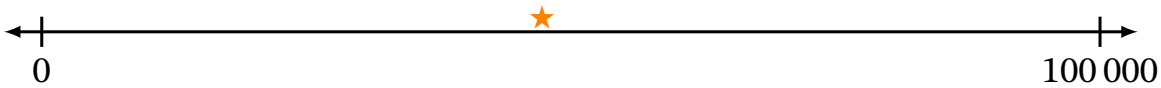

36 676

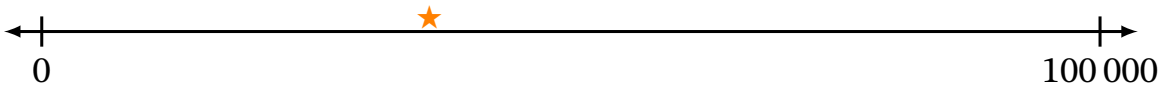