Placing Numbers on Number Lines (G)

Name: _____ Date: _____ Score: _____

Draw a star at the place on the number line where you would find each number.

32 586

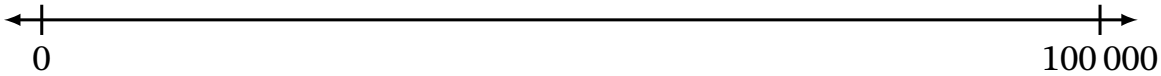

59 261

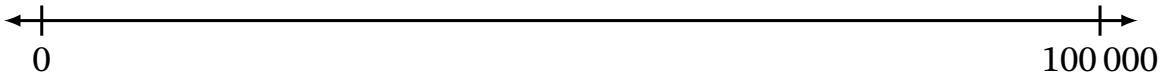

41 368

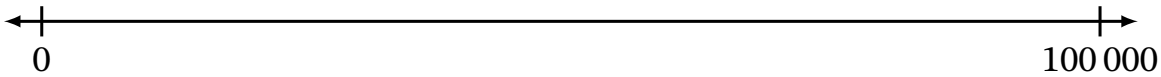

84 674

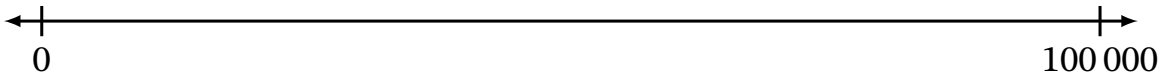

71 958

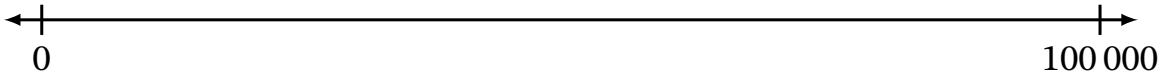

60 365

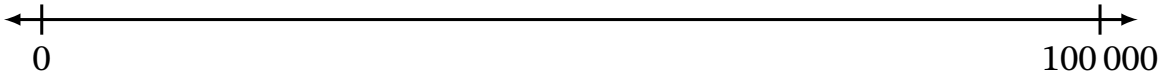

17 097

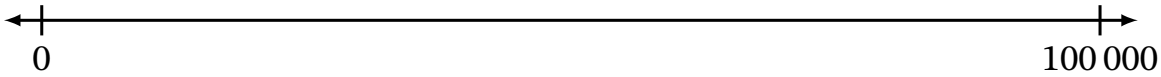

24 027

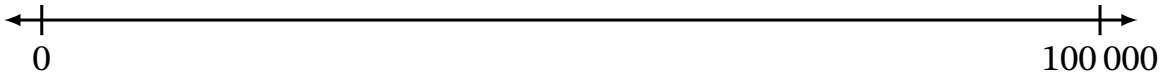

6070

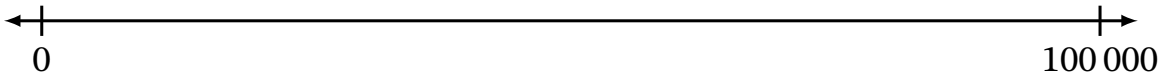

93 730

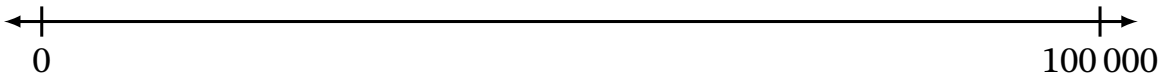

Placing Numbers on Number Lines (G) Answers

Name: _____ Date: _____ Score: _____

Draw a star at the place on the number line where you would find each number.

32 586

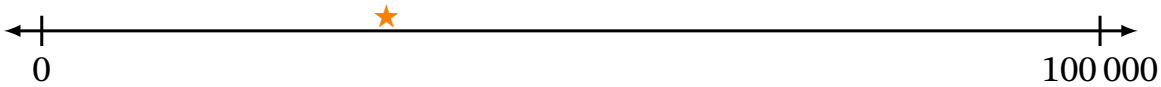

59 261

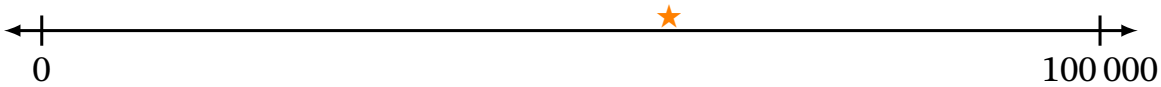

41 368

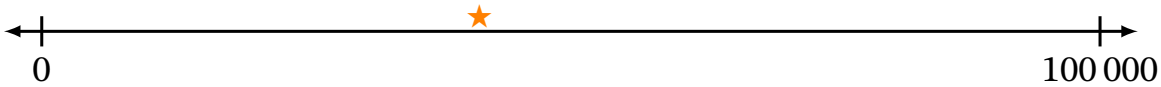

84 674

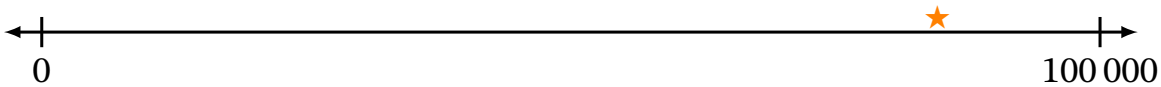

71 958

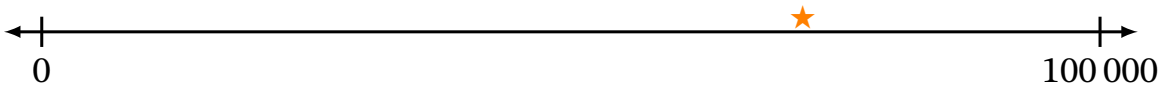

60 365

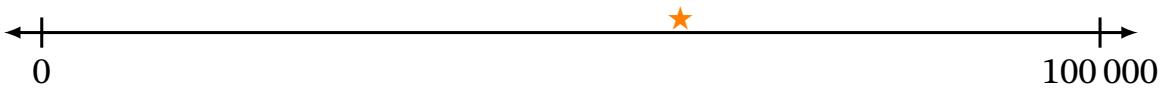

17 097

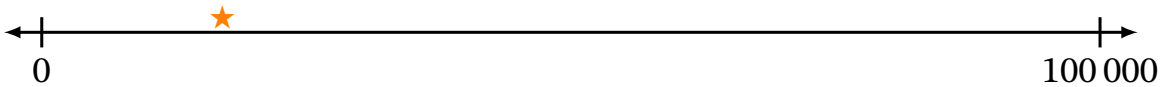

24 027

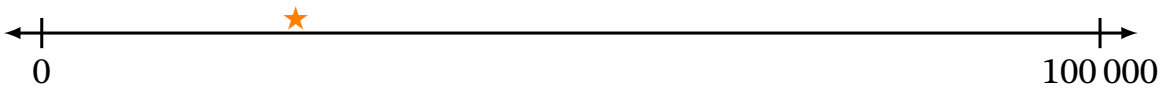

6070

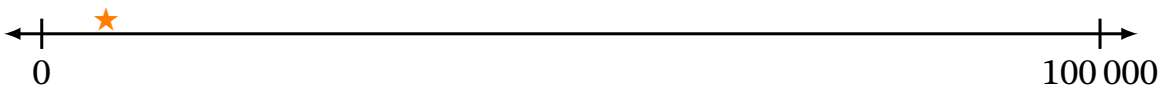

93 730

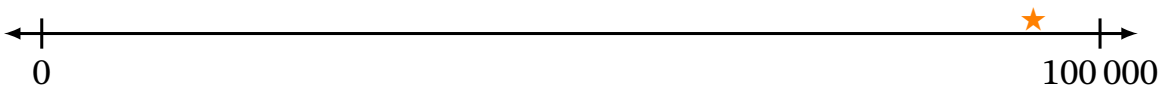