# Placing Numbers on Number Lines (E)

Name: _____ Date: _____ Score: _____

Draw a star at the place on the number line where you would find each number.

59 124

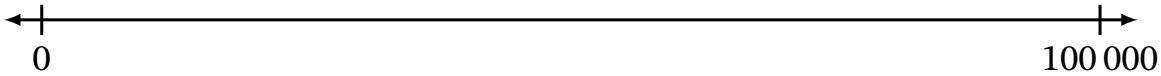


11 384

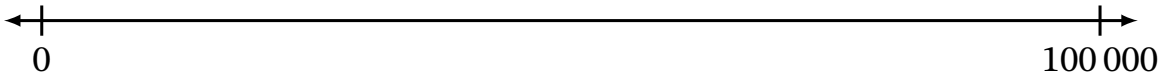


34 662

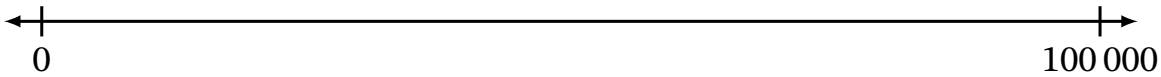


78 462

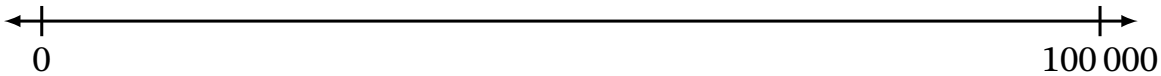


89 780

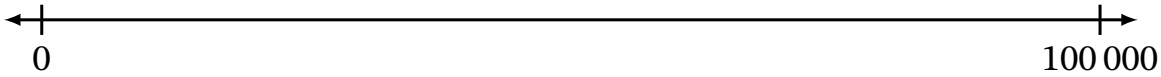


65 442

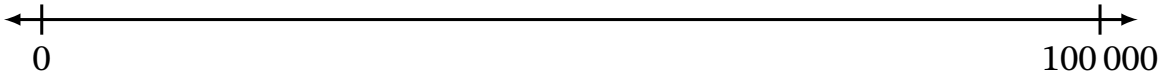


21 649

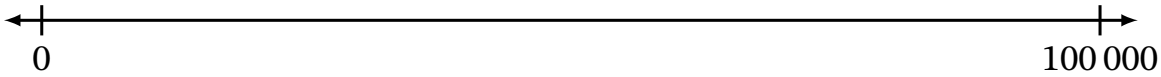


4303

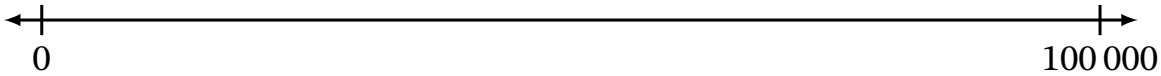


43 714

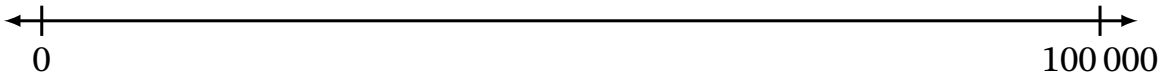


94 274

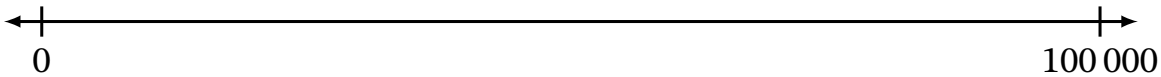

# Placing Numbers on Number Lines (E) Answers

Name: _____ Date: _____ Score: _____

Draw a star at the place on the number line where you would find each number.

59 124

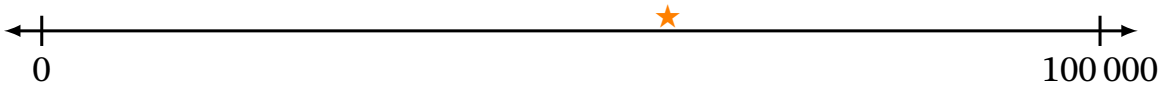


11 384

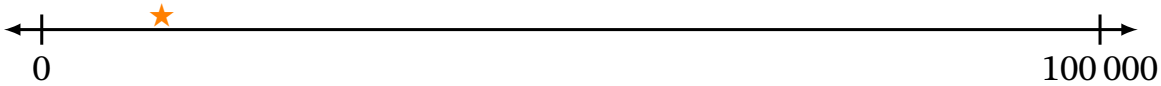


34 662

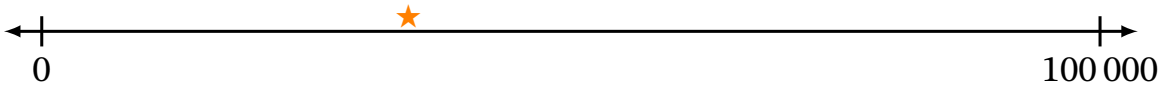


78 462

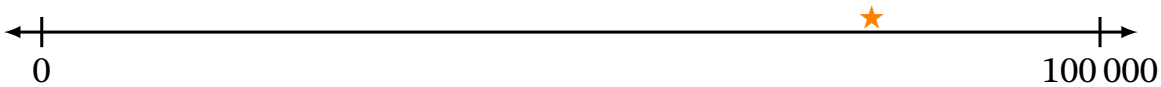


89 780

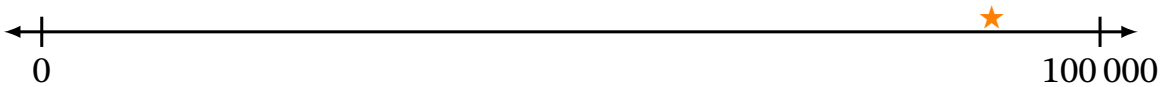


65 442

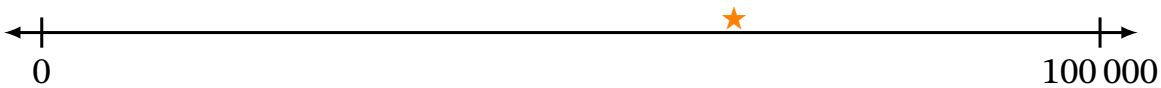


21 649

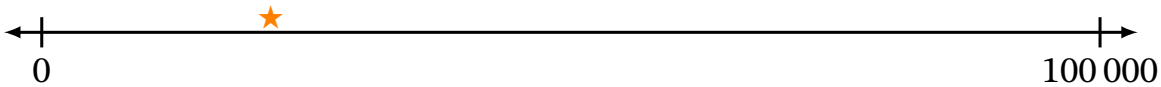


4303

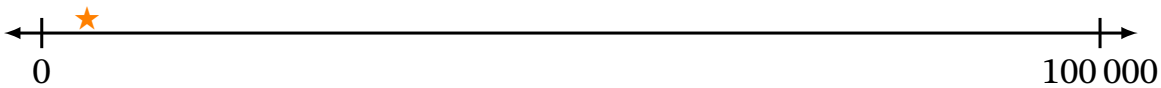


43 714

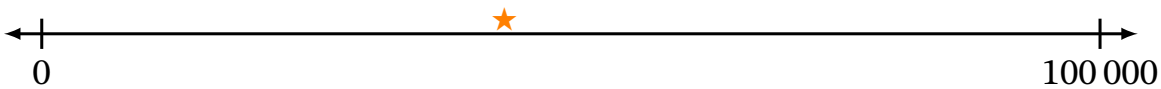


94 274

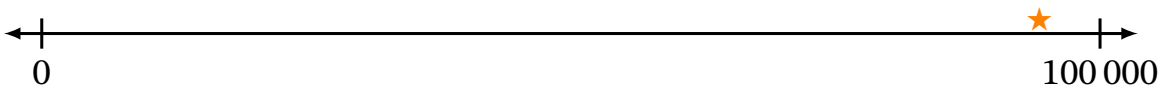