Placing Numbers on Number Lines (D)

Name: _____ Date: _____ Score: _____

Draw a star at the place on the number line where you would find each number.

73 787

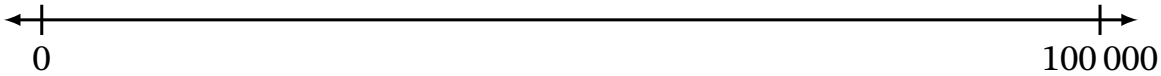

15 014

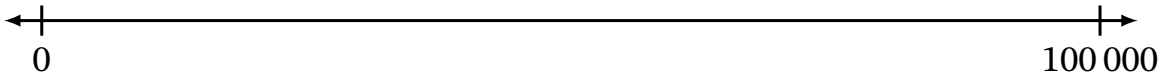

46 846

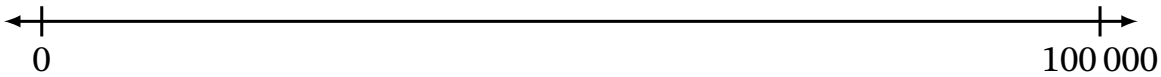

24 835

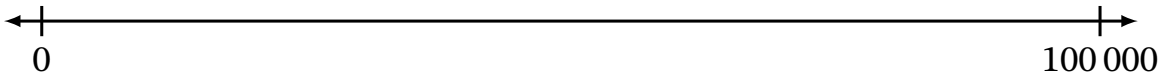

61 998

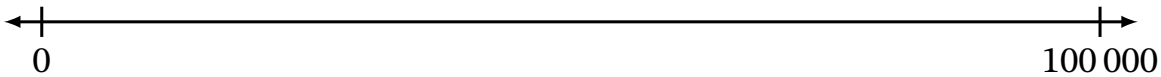

85 946

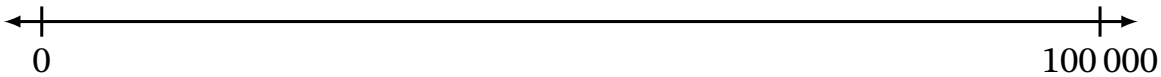

99 451

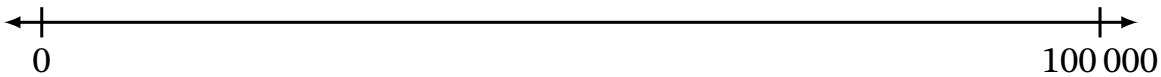

3857

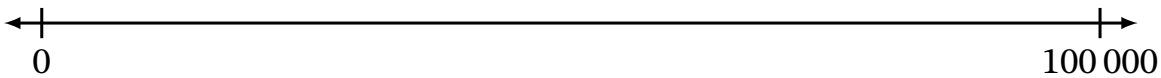

32 838

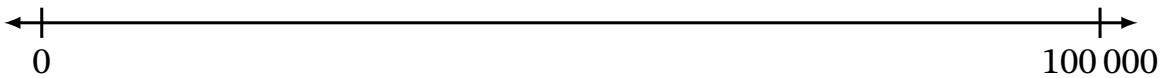

59 943

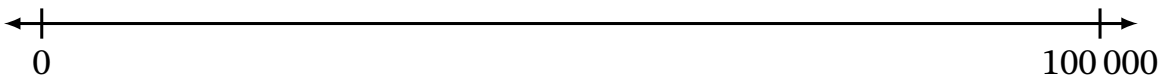

Placing Numbers on Number Lines (D) Answers

Name: _____ Date: _____ Score: _____

Draw a star at the place on the number line where you would find each number.

73 787

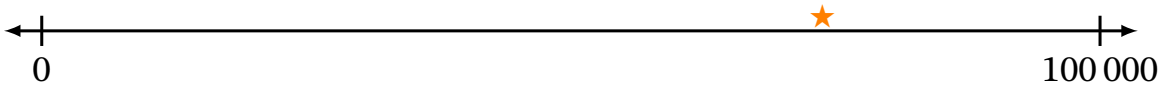

15 014

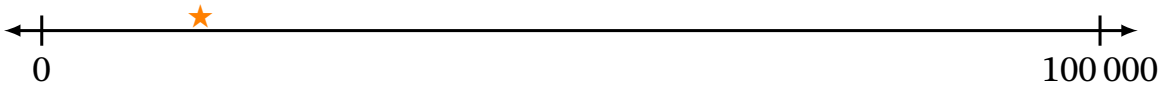

46 846

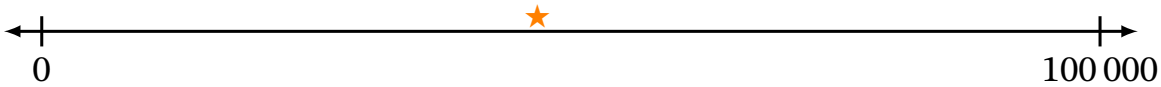

24 835

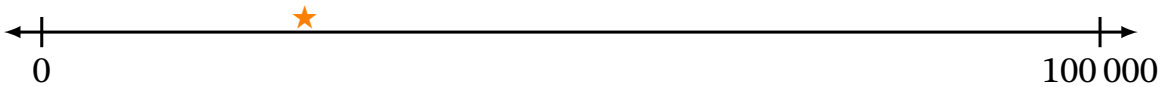

61 998

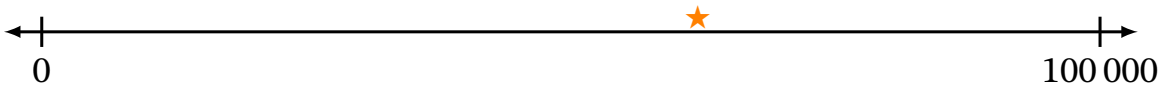

85 946

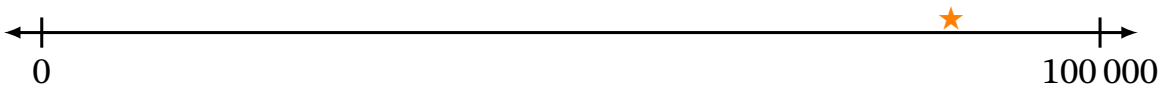

99 451

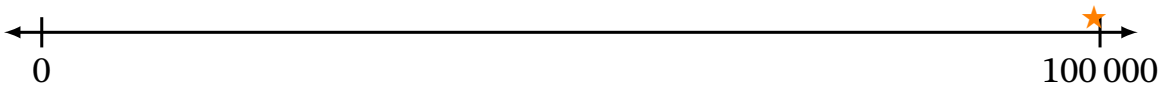

3857

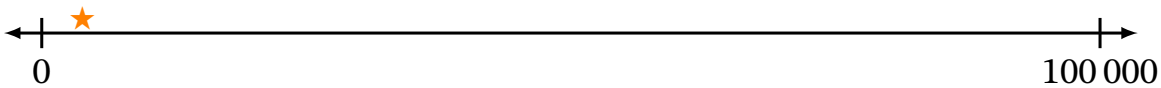

32 838

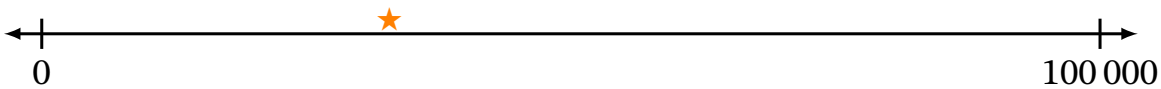

59 943

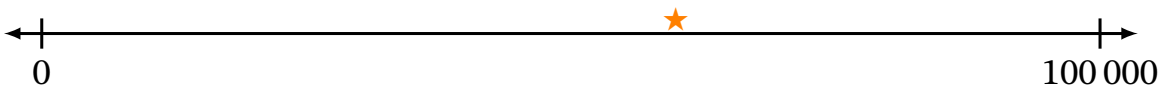