Placing Numbers on Number Lines (C)

Name: _____ Date: _____ Score: _____

Draw a star at the place on the number line where you would find each number.

14 588

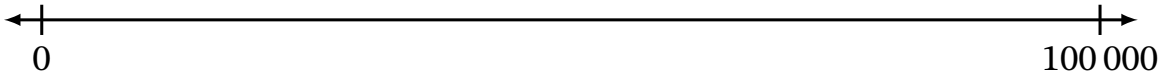

69 709

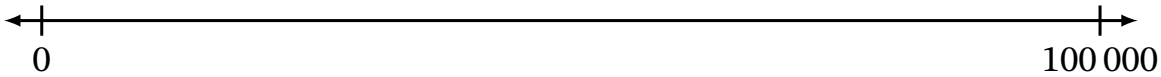

77 185

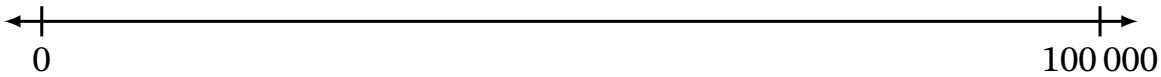

94 947

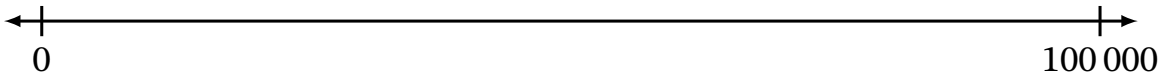

37 458

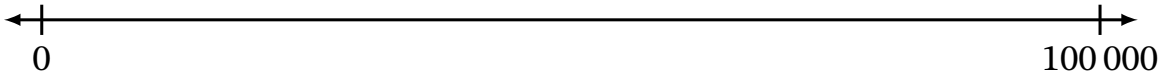

4069

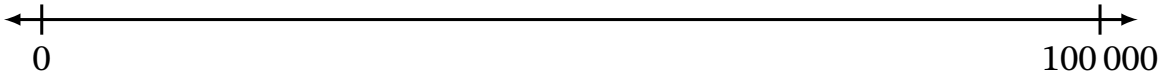

86 216

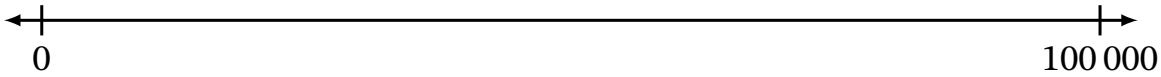

26 210

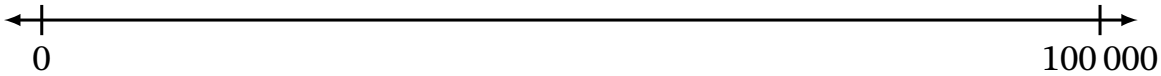

45 433

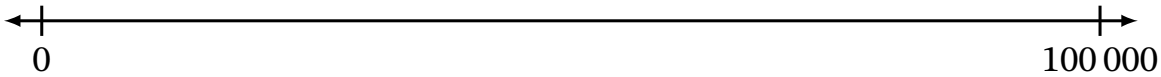

54 952

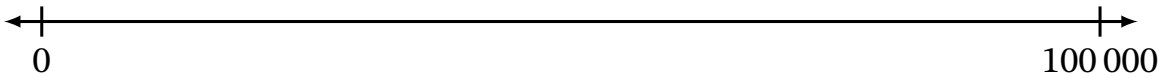

Placing Numbers on Number Lines (C) Answers

Name: _____ Date: _____ Score: _____

Draw a star at the place on the number line where you would find each number.

14 588

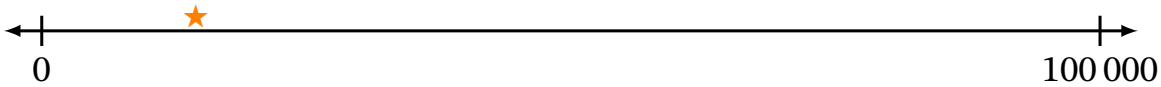

69 709

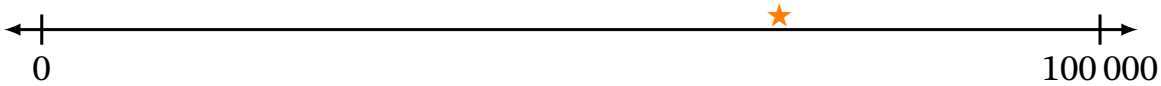

77 185

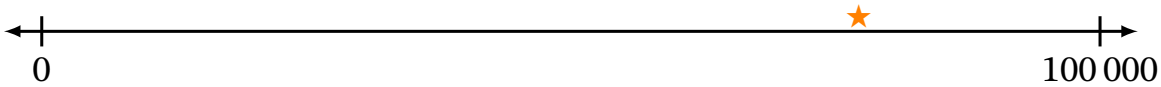

94 947

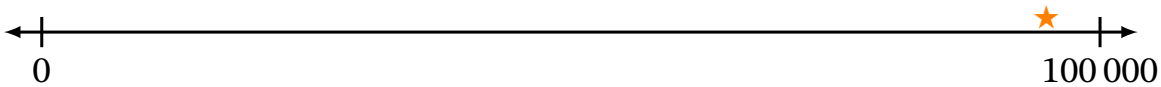

37 458

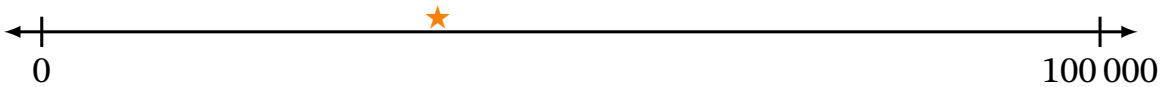

4069

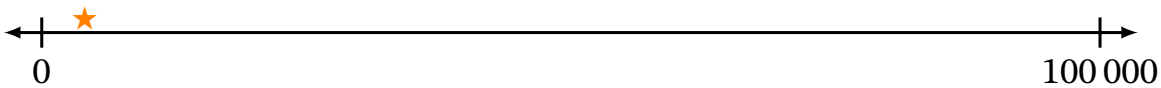

86 216

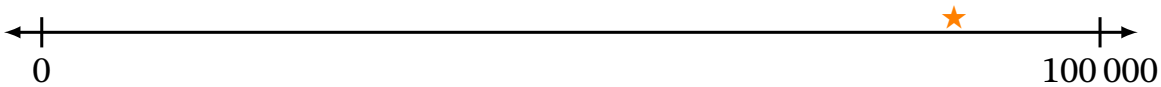

26 210

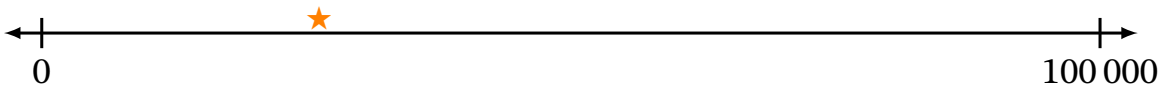

45 433

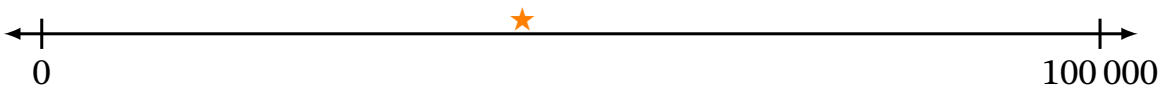

54 952

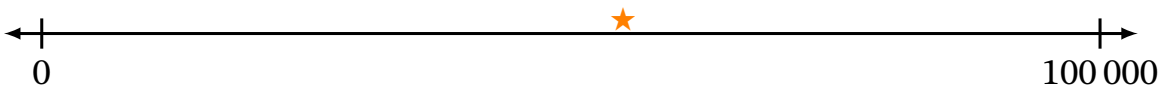