Placing Numbers on Number Lines (B)

Name: _____ Date: _____ Score: _____

Draw a star at the place on the number line where you would find each number.

38 533

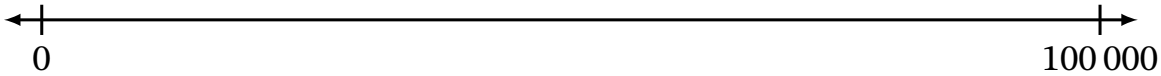

43 948

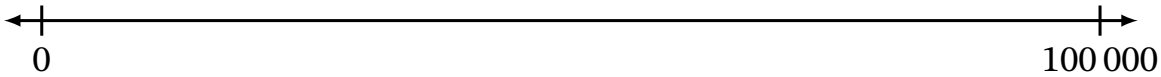

2797

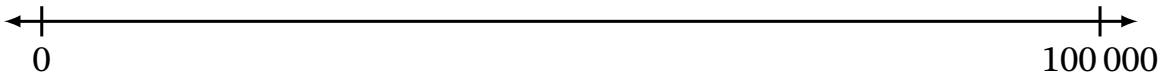

21 901

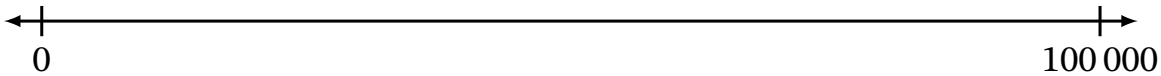

59 756

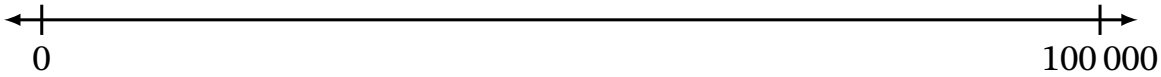

96 617

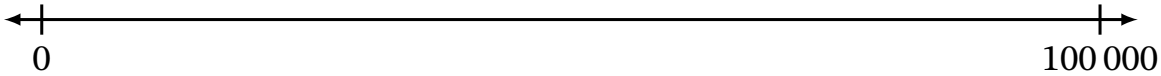

75 239

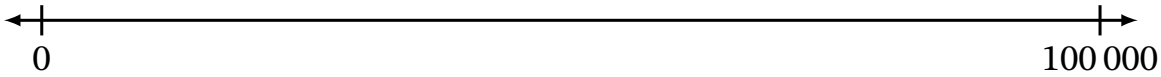

66 587

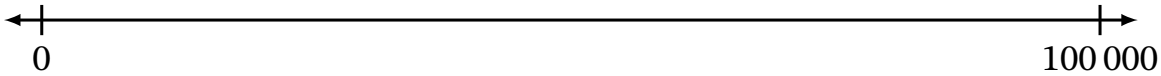

17 237

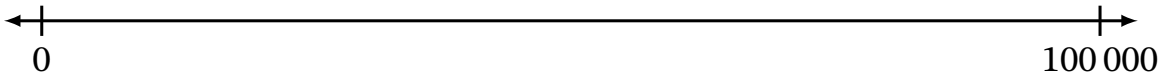

83 021

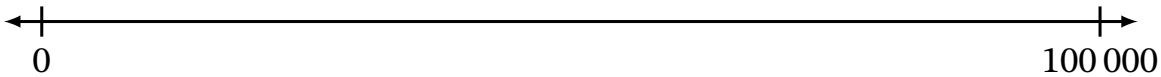

Placing Numbers on Number Lines (B) Answers

Name: _____ Date: _____ Score: _____

Draw a star at the place on the number line where you would find each number.

38 533

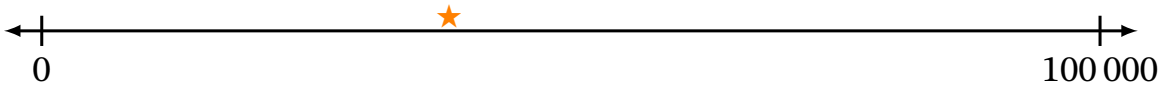

43 948

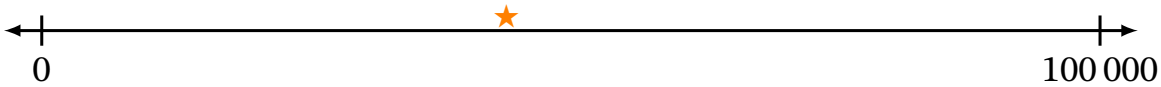

2797

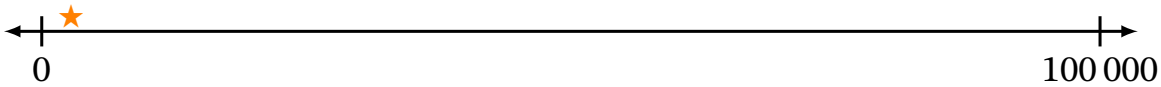

21 901

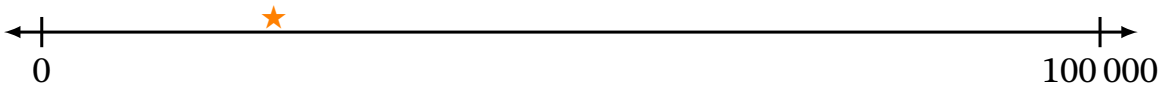

59 756

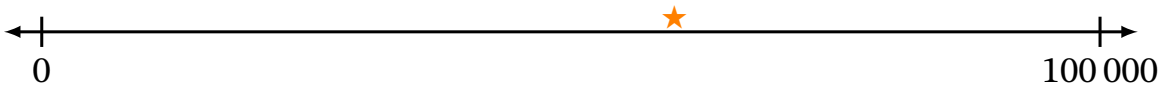

96 617

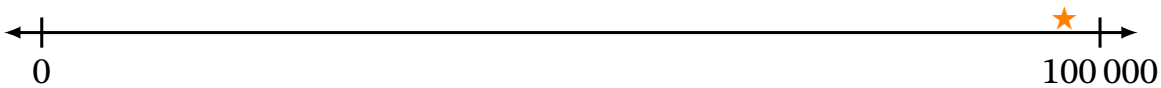

75 239

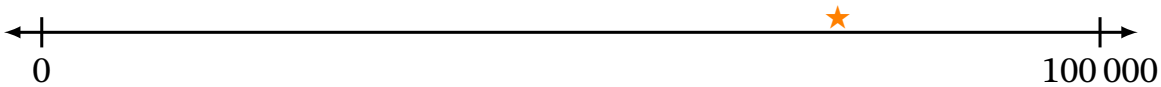

66 587

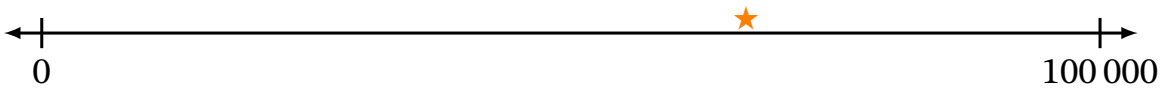

17 237

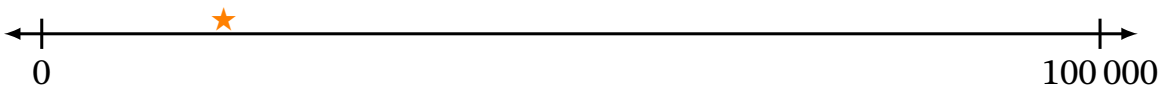

83 021

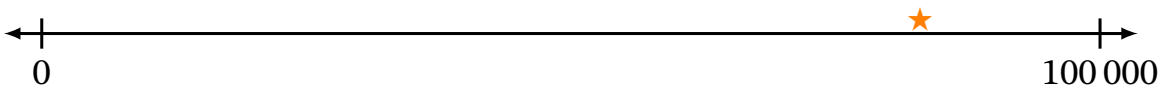