Placing Numbers on Number Lines (A)

Name: _____ Date: _____ Score: _____

Draw a star at the place on the number line where you would find each number.

26 703

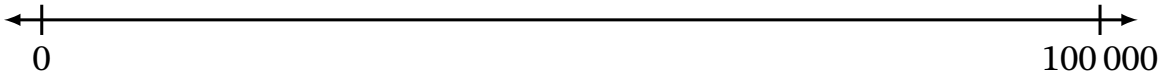

31 244

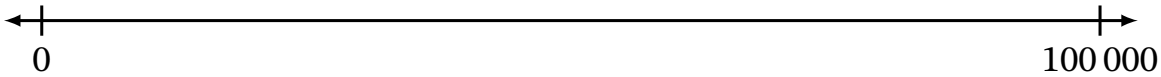

85 379

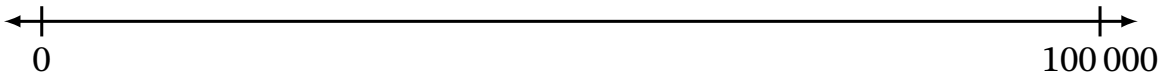

79 190

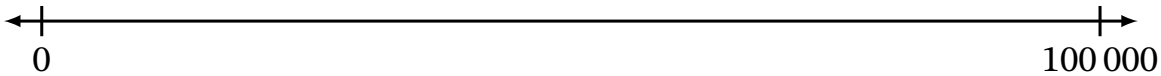

55 915

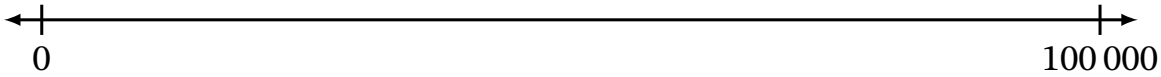

4465

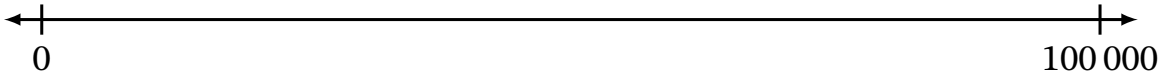

10 389

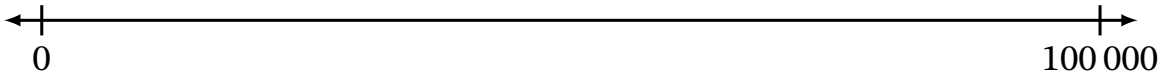

98 263

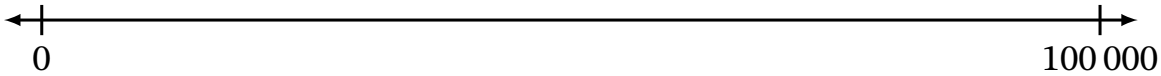

47 704

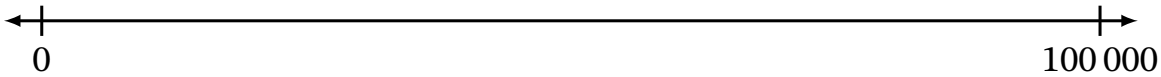

63 230

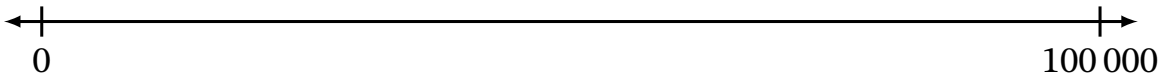

Placing Numbers on Number Lines (A) Answers

Name: _____ Date: _____ Score: _____

Draw a star at the place on the number line where you would find each number.

26 703

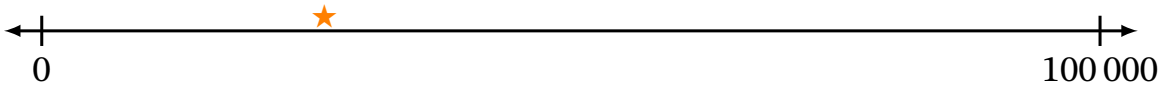

31 244

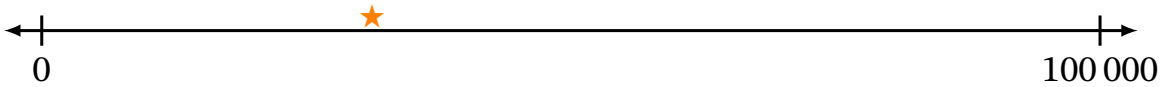

85 379

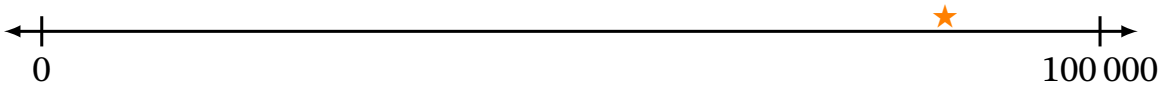

79 190

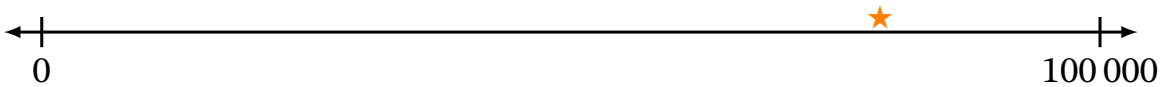

55 915

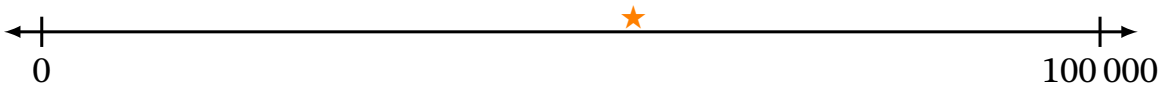

4465

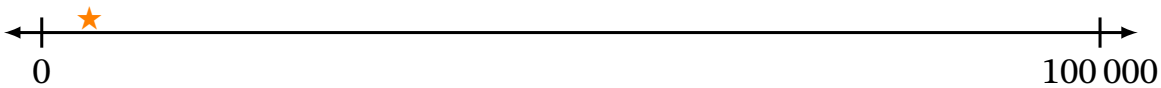

10 389

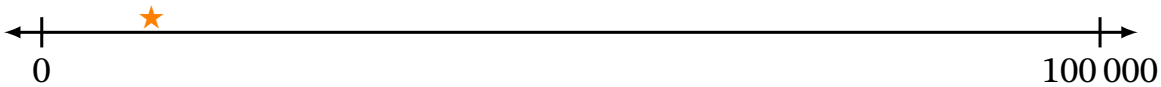

98 263

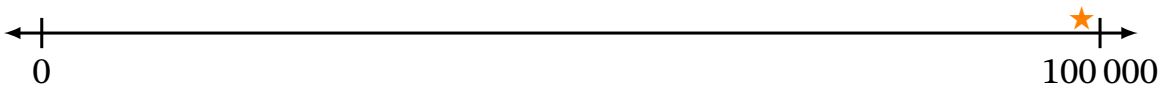

47 704

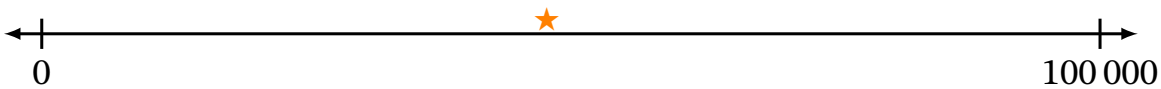

63 230

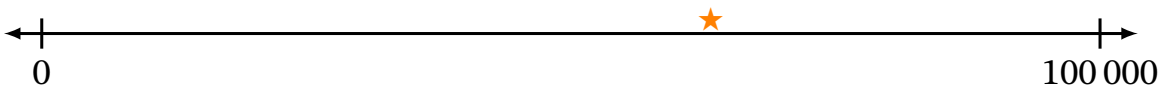