Placing Numbers on Number Lines (I)

Name: _____ Date: _____ Score: _____

Draw a star at the place on the number line where you would find each number.

3089

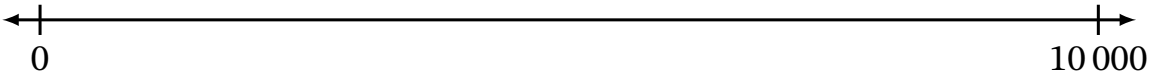

1764

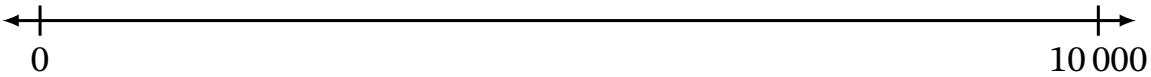

4929

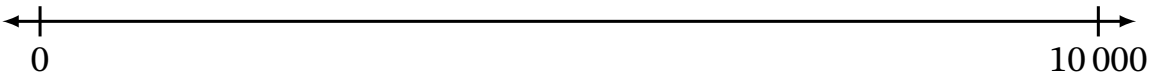

8123

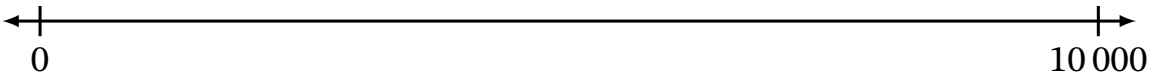

6150

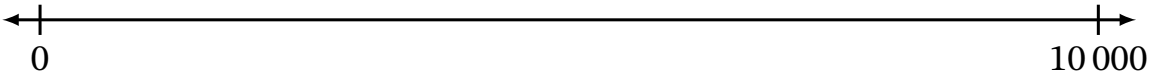

9914

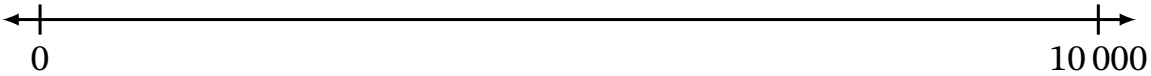

2596

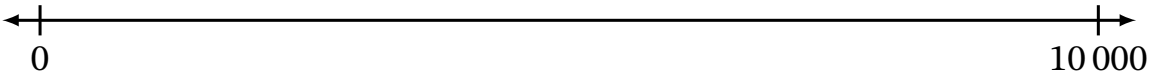

869

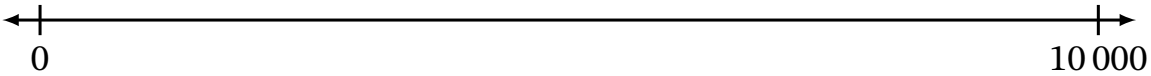

7747

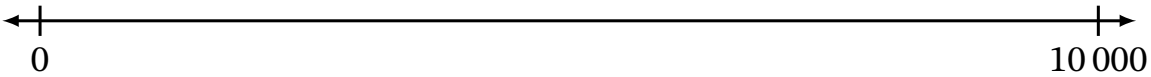

5984

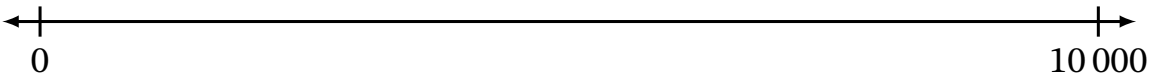

Placing Numbers on Number Lines (I) Answers

Name: _____ Date: _____ Score: _____

Draw a star at the place on the number line where you would find each number.

3089

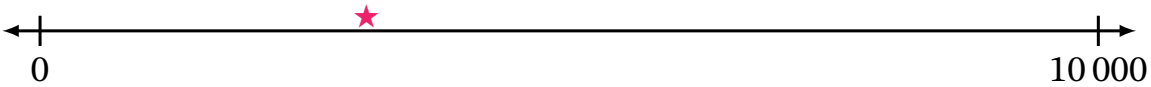

1764

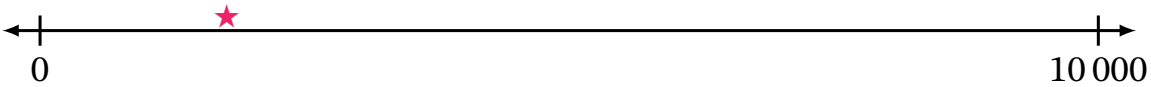

4929

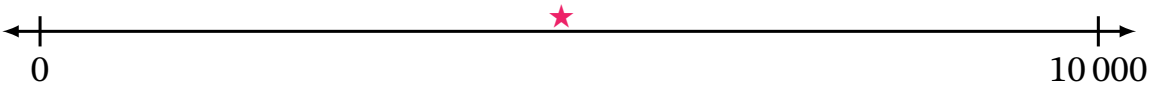

8123

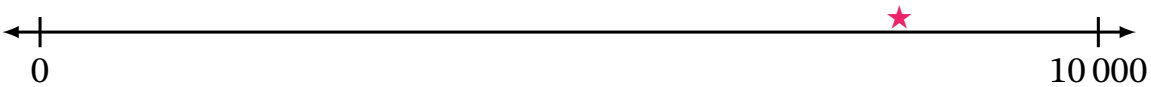

6150

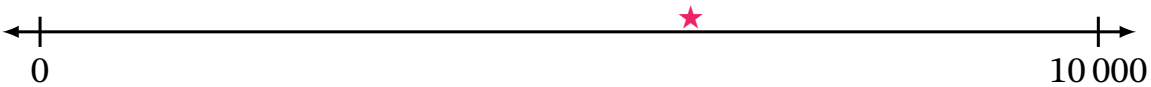

9914

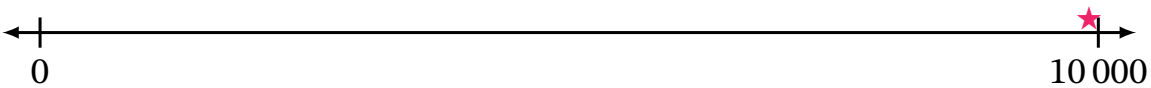

2596

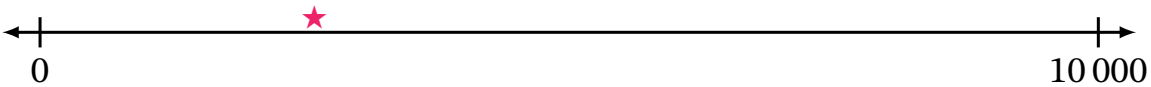

869

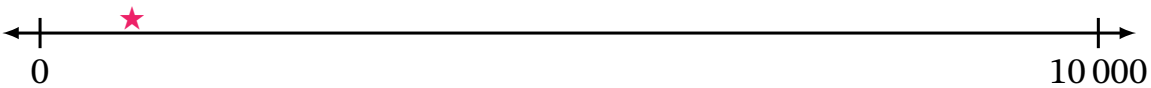

7747

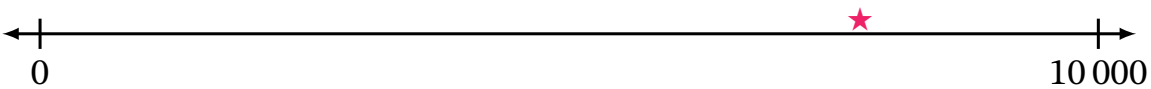

5984

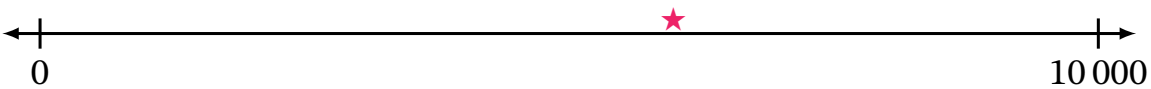