Placing Numbers on Number Lines (H)

Name: _____ Date: _____ Score: _____

Draw a star at the place on the number line where you would find each number.

4477

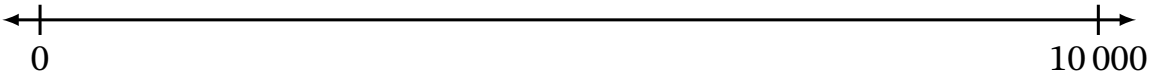

808

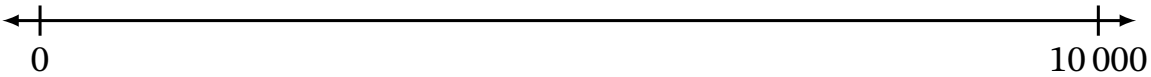

9980

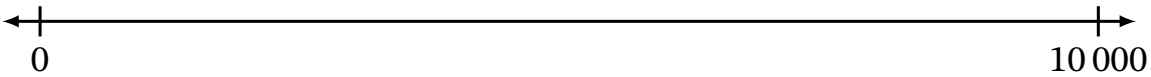

8438

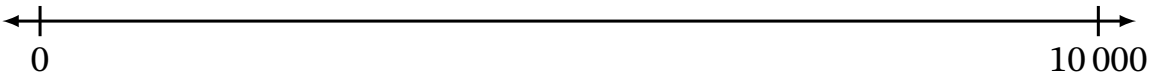

3505

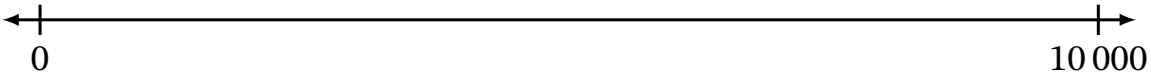

7814

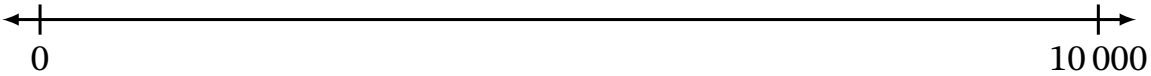

6644

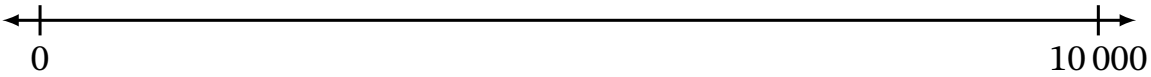

1406

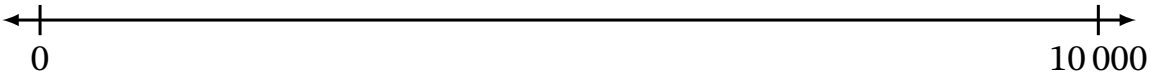

2331

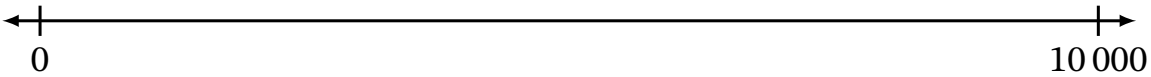

5206

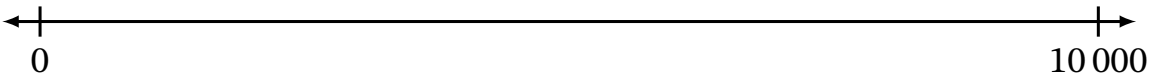

Placing Numbers on Number Lines (H) Answers

Name: _____ Date: _____ Score: _____

Draw a star at the place on the number line where you would find each number.

4477

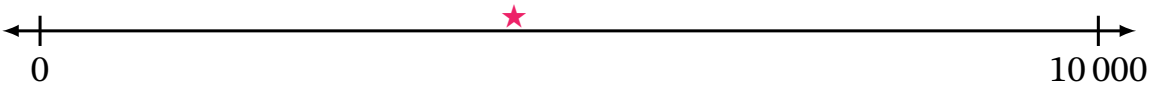

808

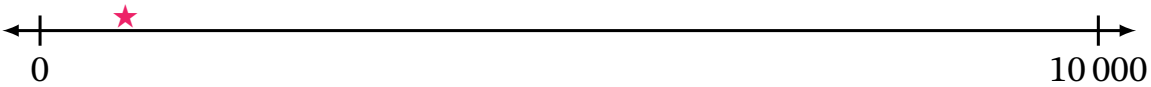

9980

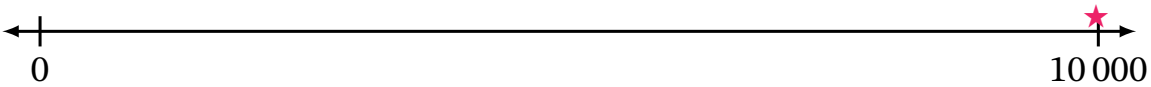

8438

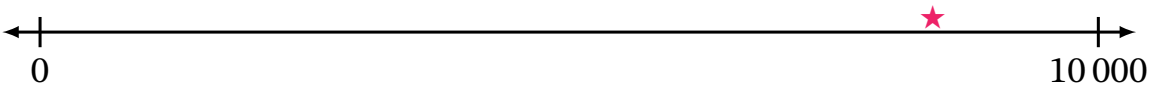

3505

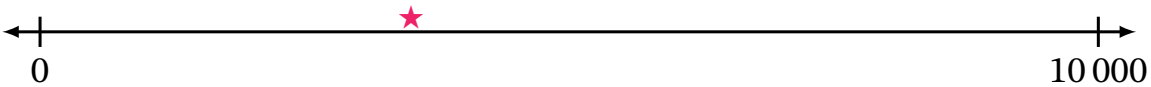

7814

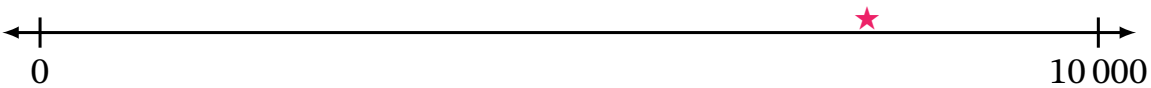

6644

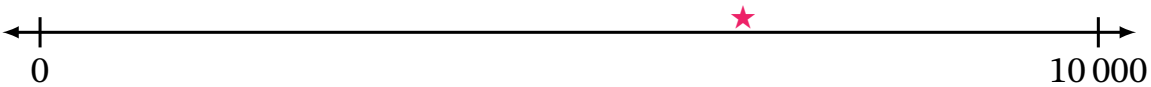

1406

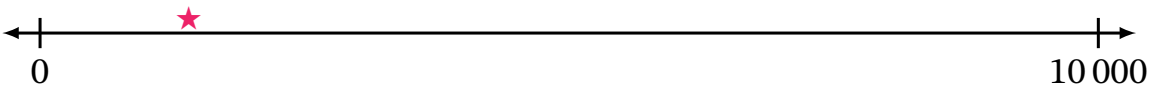

2331

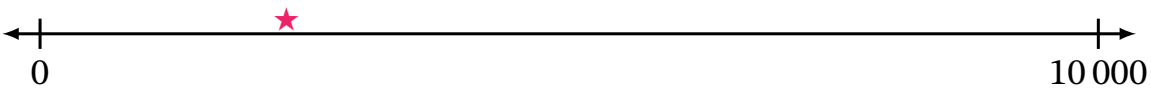

5206

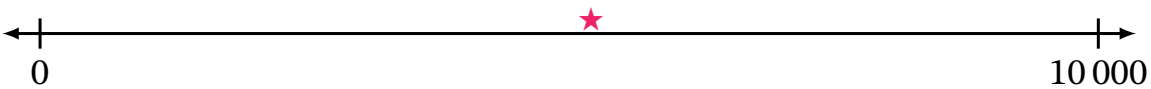