# Placing Numbers on Number Lines (G)

Name: _____ Date: _____ Score: _____

Draw a star at the place on the number line where you would find each number.

5269

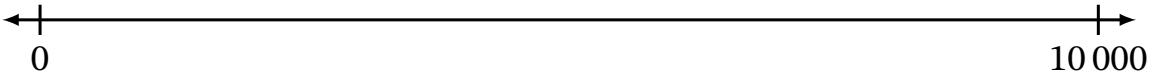


2905

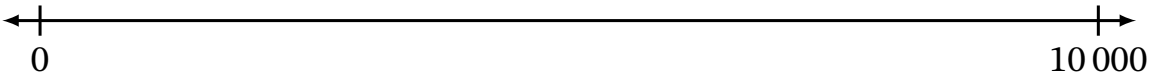


3873

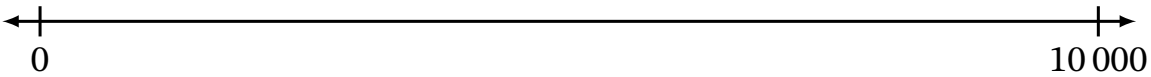


4890

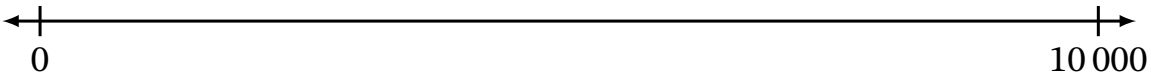


402

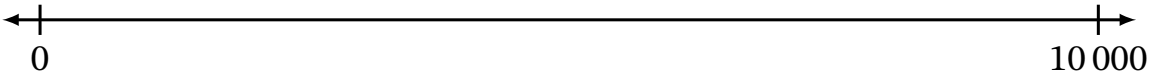


9089

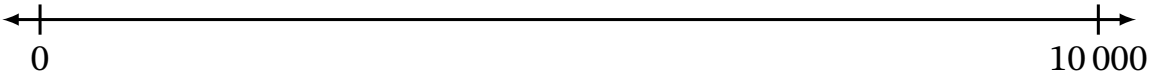


7979

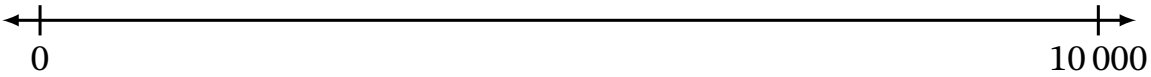


6190

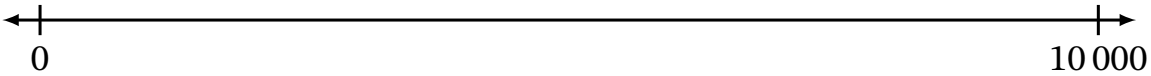


1861

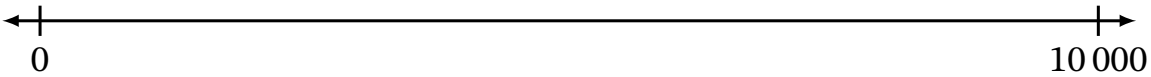


8625

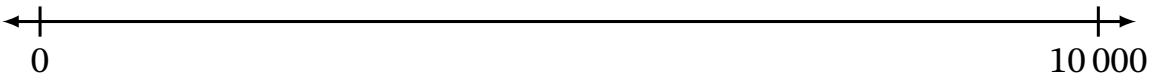

# Placing Numbers on Number Lines (G) Answers

Name: _____ Date: _____ Score: _____

Draw a star at the place on the number line where you would find each number.

5269

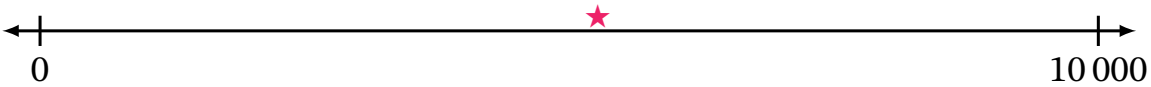


2905

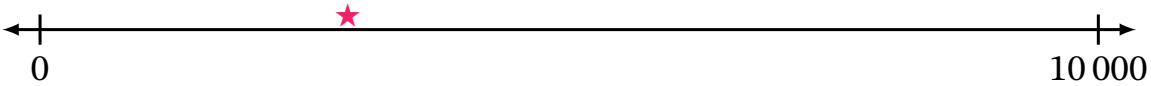


3873

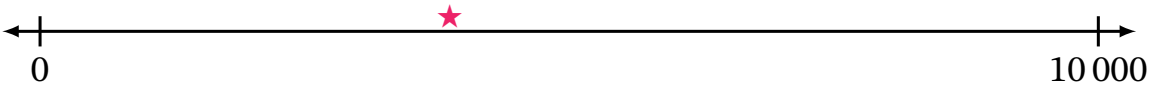


4890

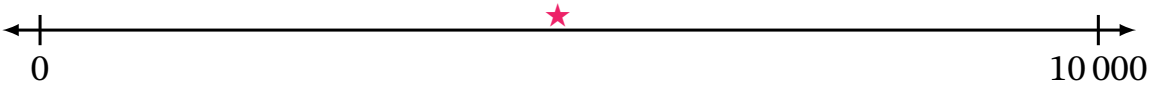


402

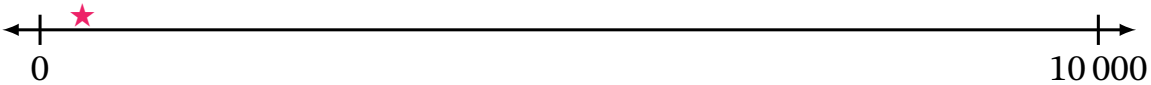


9089

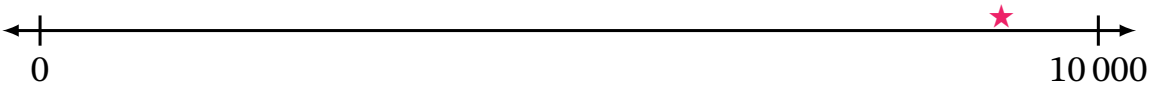


7979

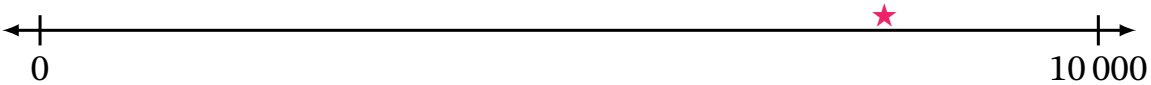


6190

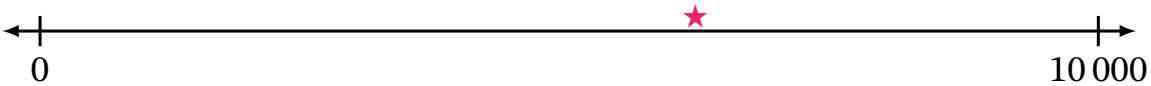


1861

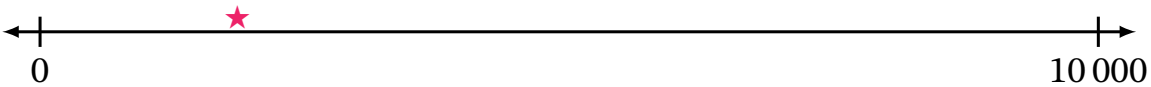


8625

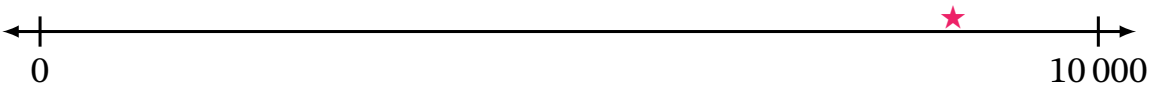