Placing Numbers on Number Lines (D)

Name: _____ Date: _____ Score: _____

Draw a star at the place on the number line where you would find each number.

3287

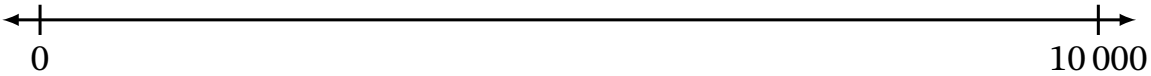

2317

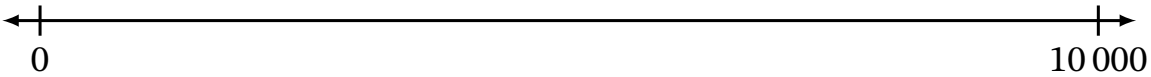

9828

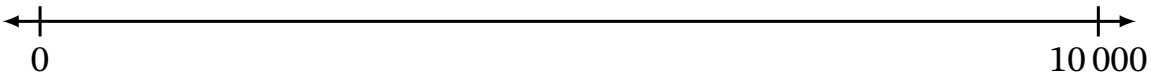

4041

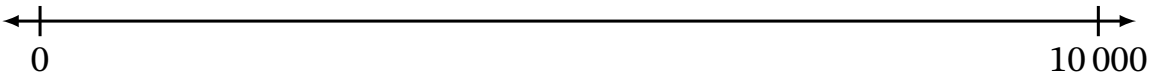

7845

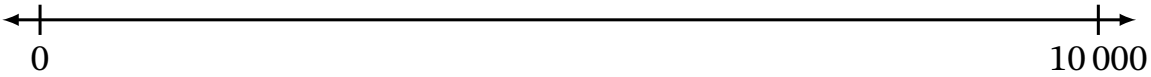

1787

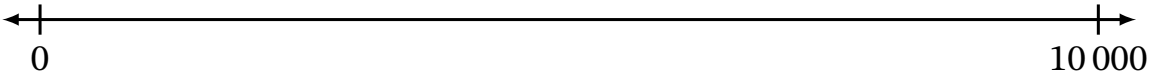

5918

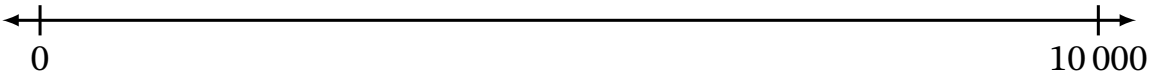

8851

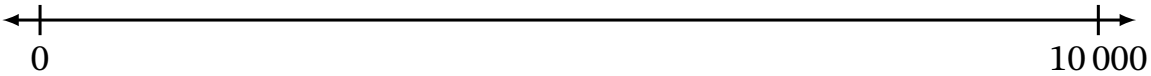

749

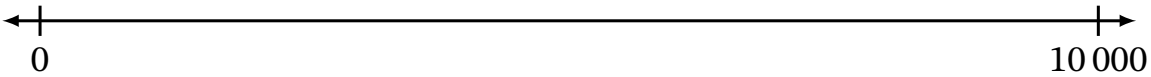

6858

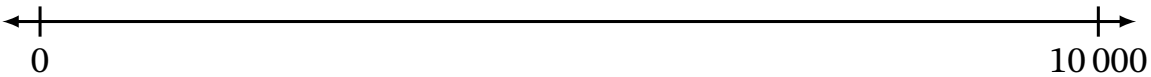

Placing Numbers on Number Lines (D) Answers

Name: _____ Date: _____ Score: _____

Draw a star at the place on the number line where you would find each number.

3287

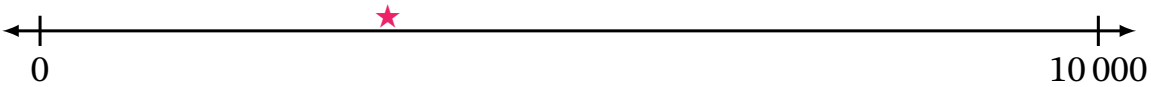

2317

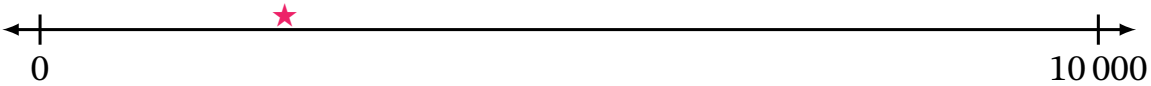

9828

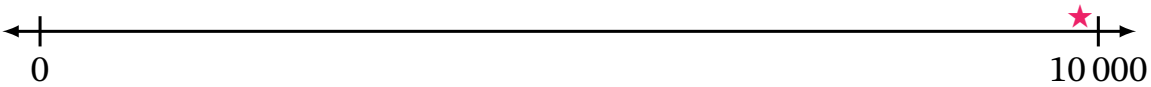

4041

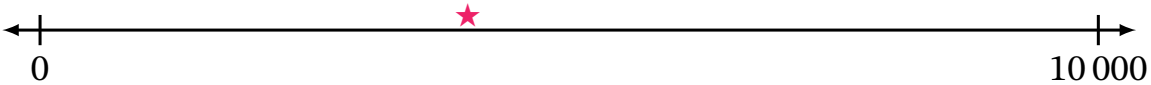

7845

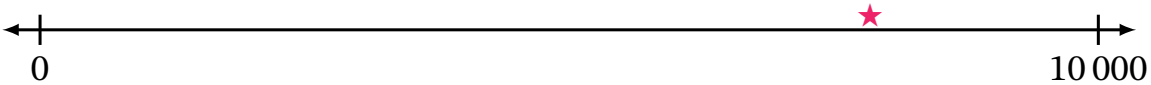

1787

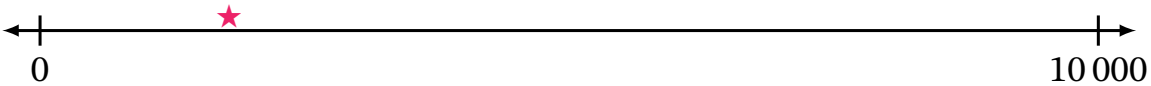

5918

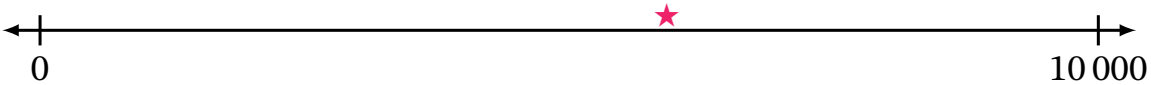

8851

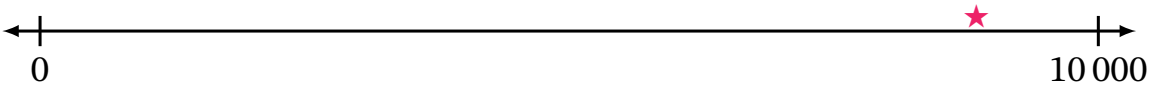

749

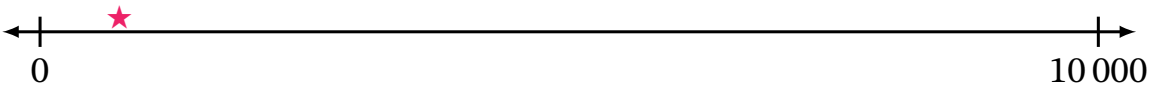

6858

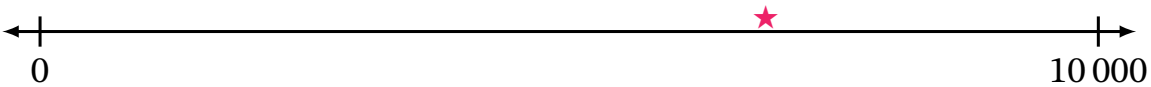