Placing Numbers on Number Lines (C)

Name: _____ Date: _____ Score: _____

Draw a star at the place on the number line where you would find each number.

3876

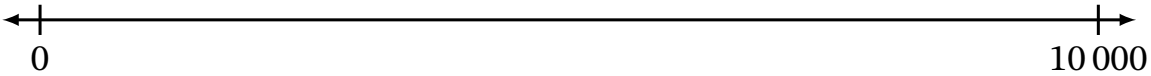

7865

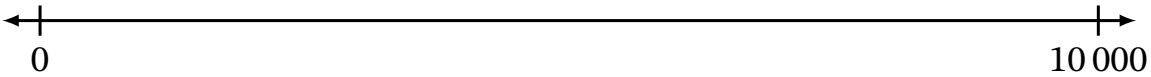

2077

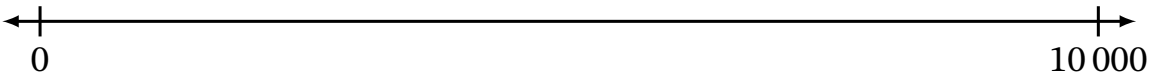

5816

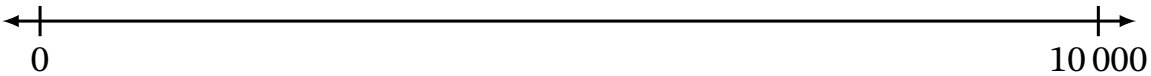

8438

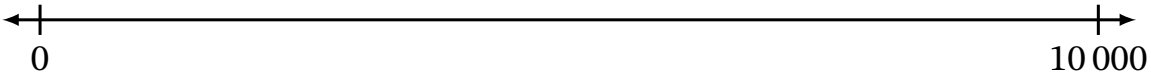

6803

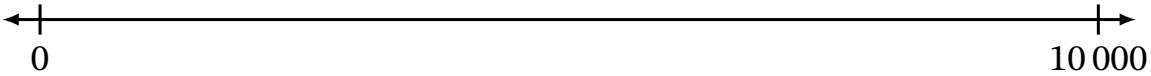

9423

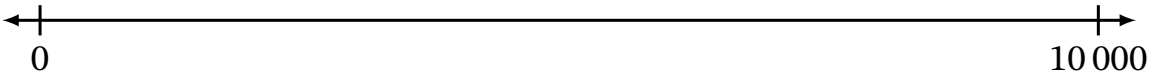

1244

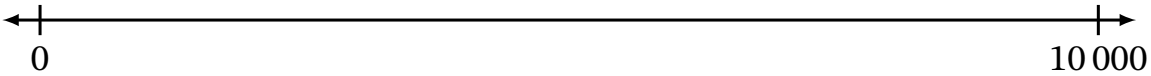

757

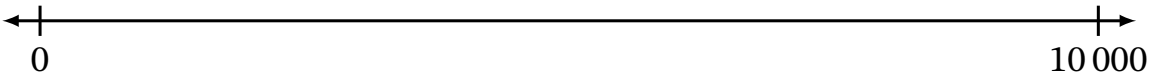

4842

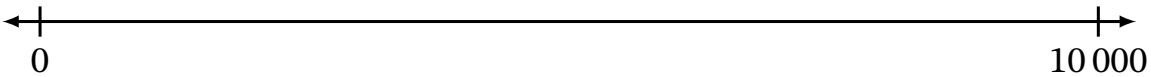

Placing Numbers on Number Lines (C) Answers

Name: _____ Date: _____ Score: _____

Draw a star at the place on the number line where you would find each number.

3876

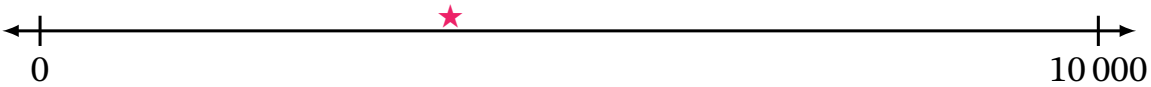

7865

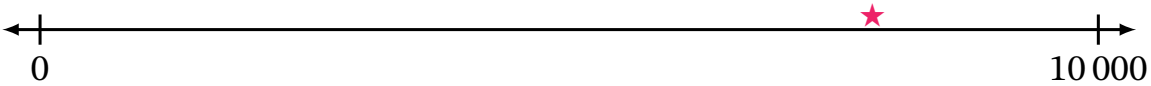

2077

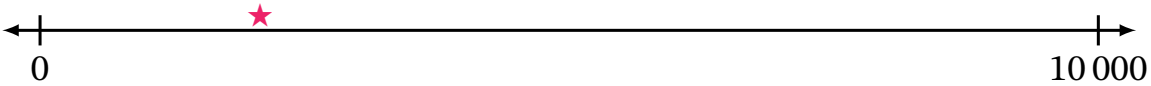

5816

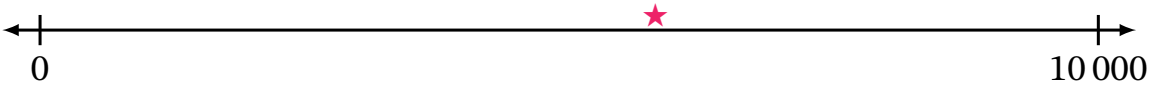

8438

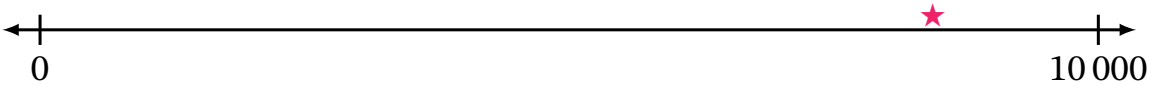

6803

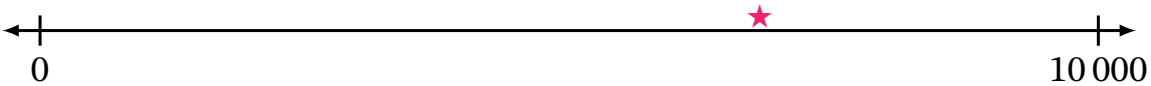

9423

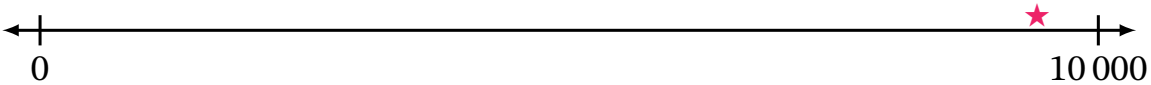

1244

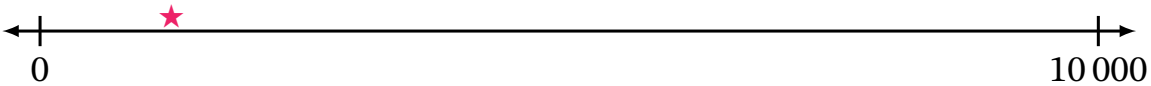

757

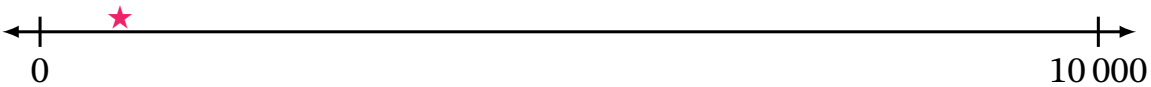

4842

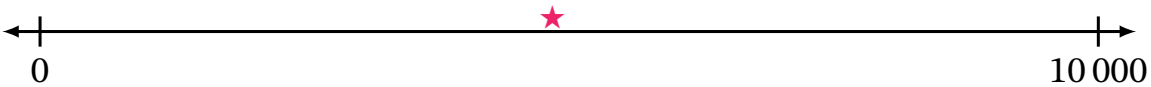