Placing Numbers on Number Lines (B)

Name: _____ Date: _____ Score: _____

Draw a star at the place on the number line where you would find each number.

7168

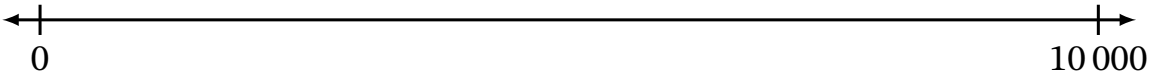

1890

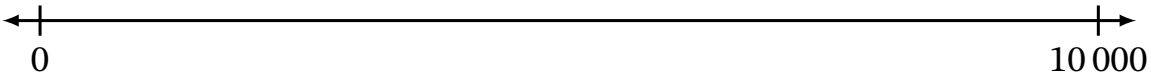

3472

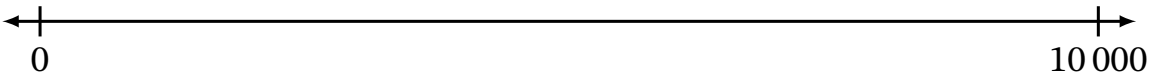

8683

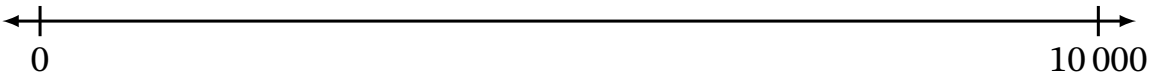

5380

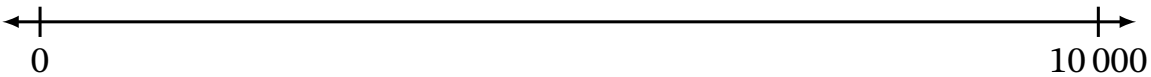

2471

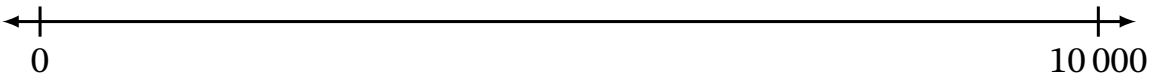

4516

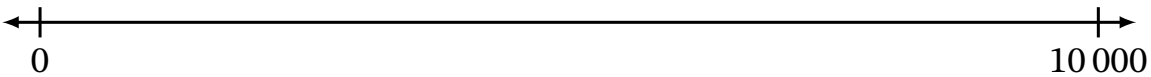

6397

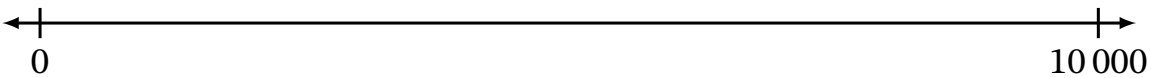

9702

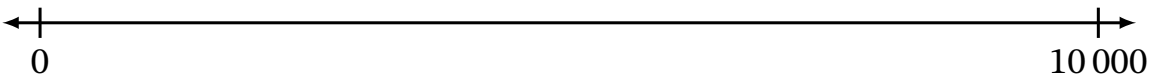

578

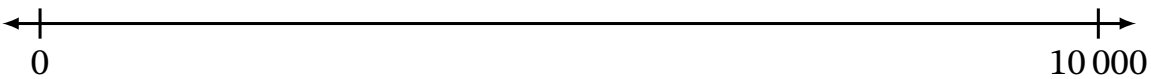

Placing Numbers on Number Lines (B) Answers

Name: _____ Date: _____ Score: _____

Draw a star at the place on the number line where you would find each number.

7168

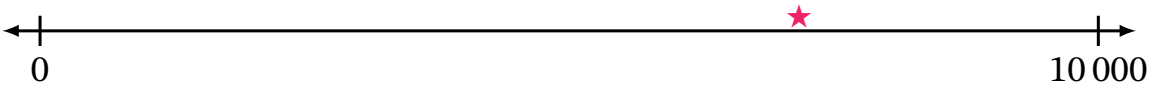

1890

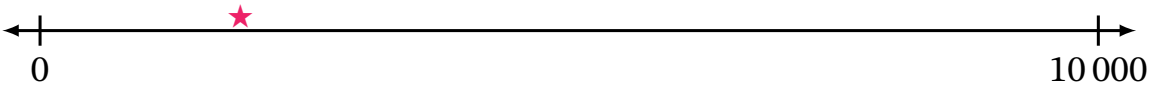

3472

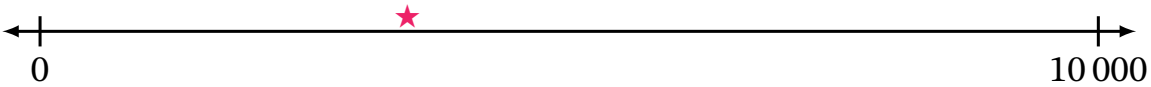

8683

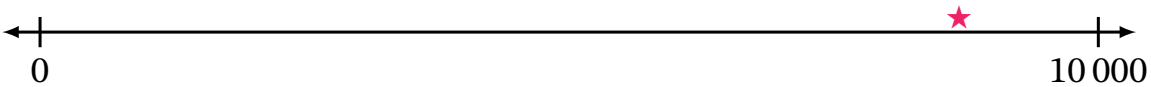

5380

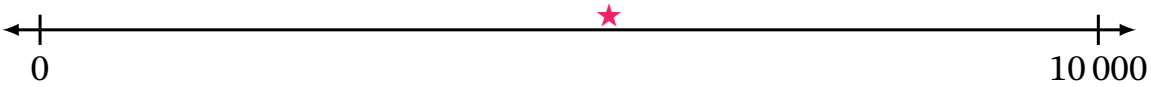

2471

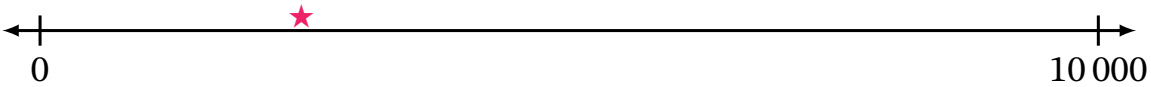

4516

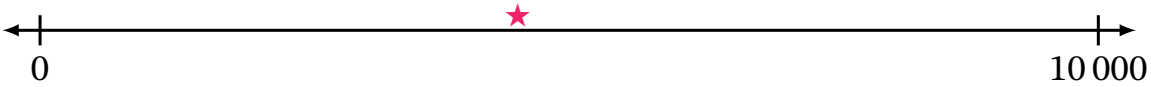

6397

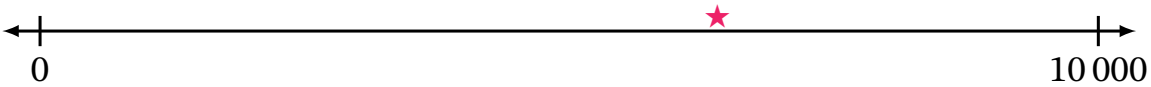

9702

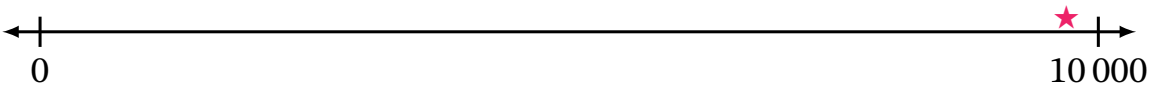

578

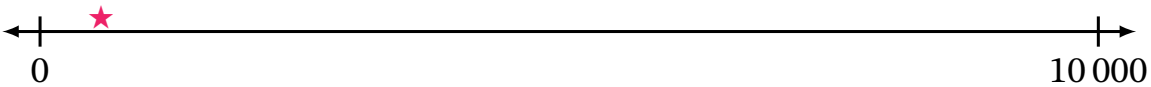