Placing Numbers on Number Lines (A)

Name: _____ Date: _____ Score: _____

Draw a star at the place on the number line where you would find each number.

6702

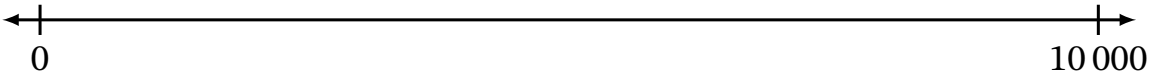

5697

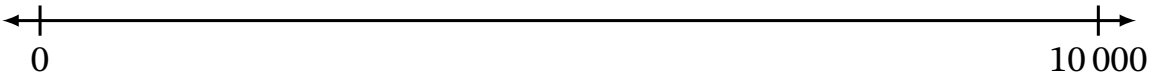

511

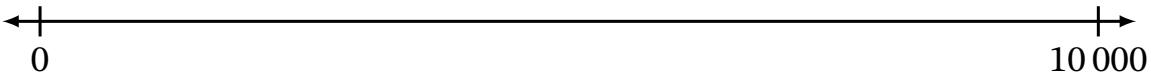

4358

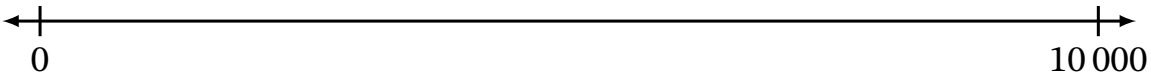

8854

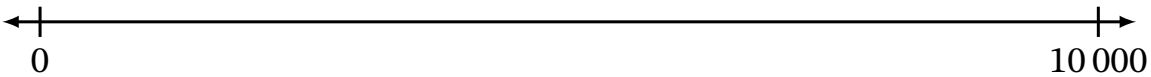

1720

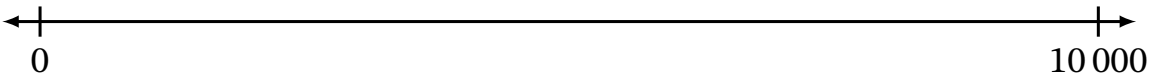

3023

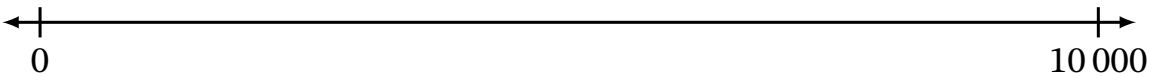

2287

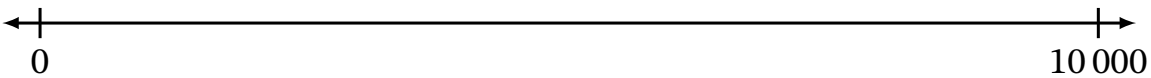

9301

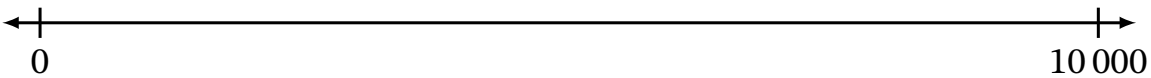

7819

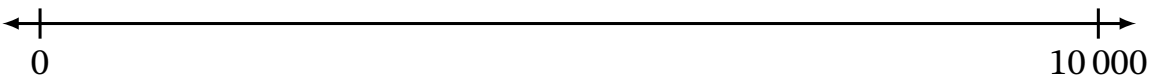

Placing Numbers on Number Lines (A) Answers

Name: _____ Date: _____ Score: _____

Draw a star at the place on the number line where you would find each number.

6702

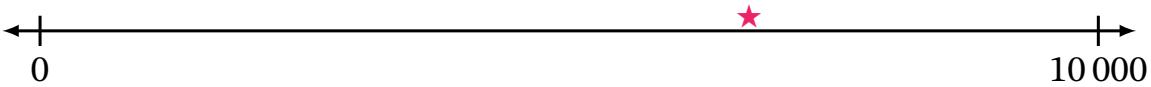

5697

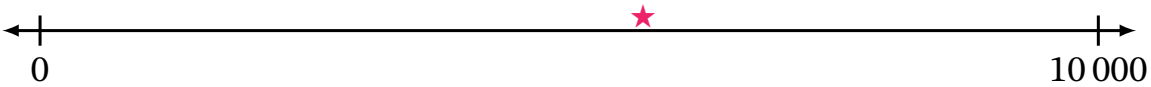

511

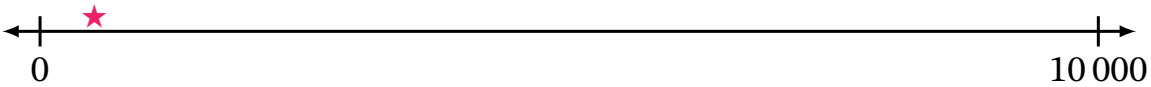

4358

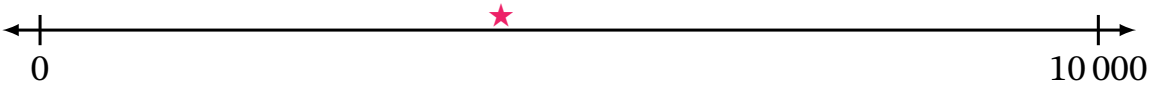

8854

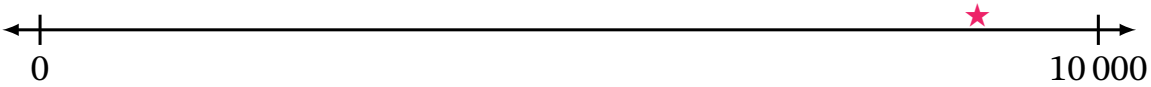

1720

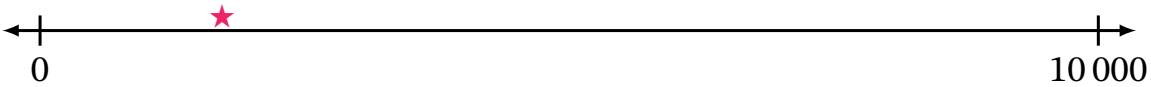

3023

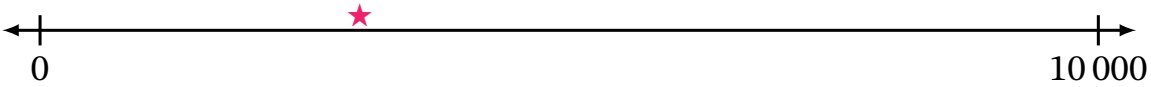

2287

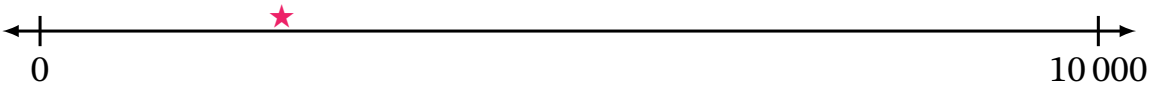

9301

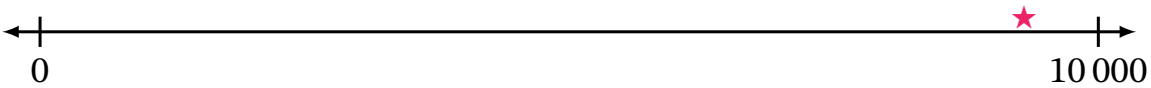

7819

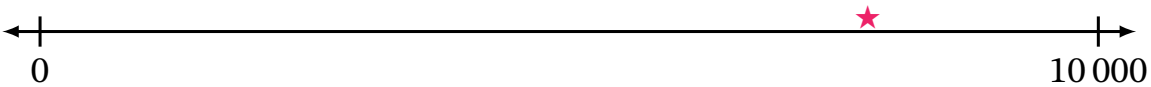