Placing Numbers on Number Lines (F)

Name: _____ Date: _____ Score: _____

Draw a star at the place on the number line where you would find each number.

5055

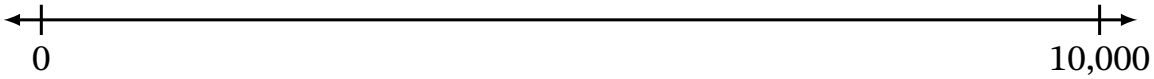

6805

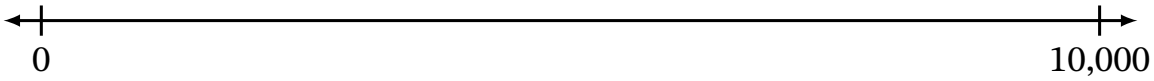

2693

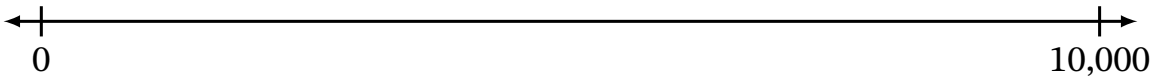

1876

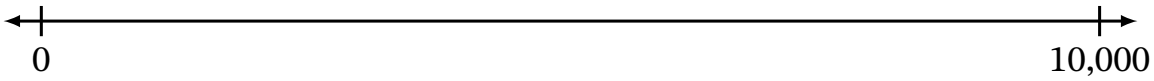

595

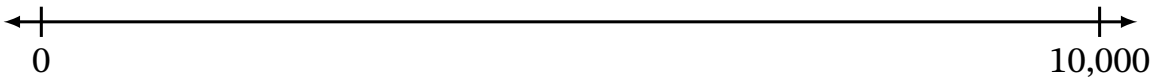

7732

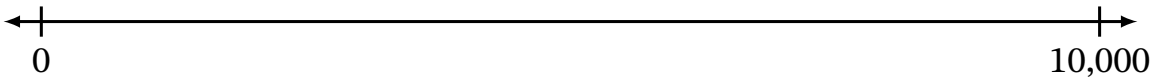

9018

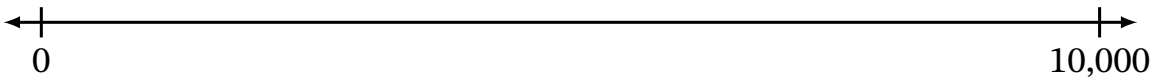

3139

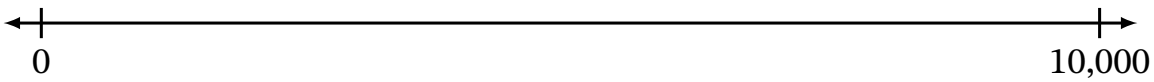

4022

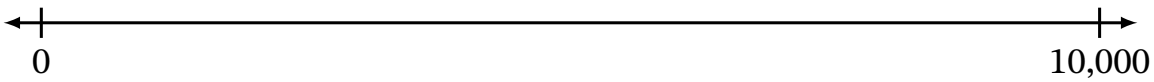

8899

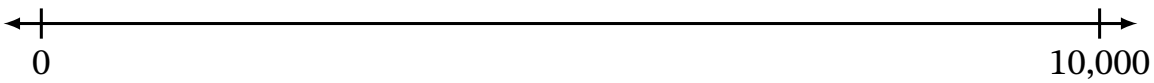

Placing Numbers on Number Lines (F) Answers

Name: _____ Date: _____ Score: _____

Draw a star at the place on the number line where you would find each number.

5055

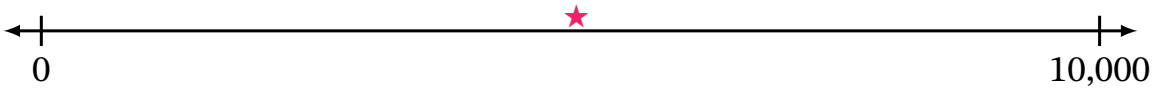

6805

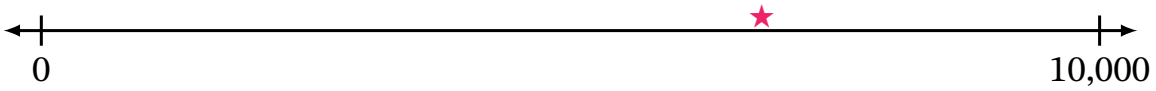

2693

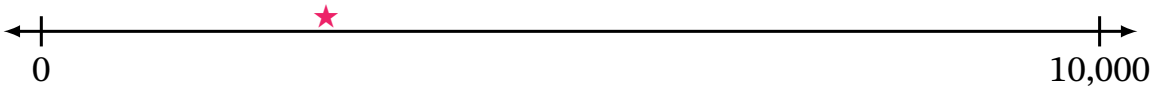

1876

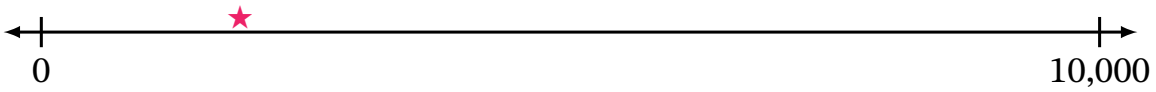

595

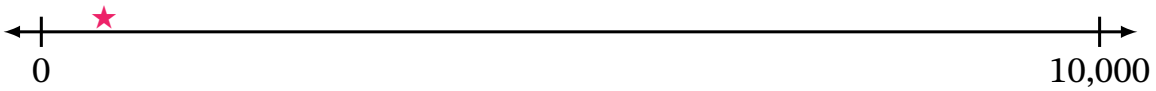

7732

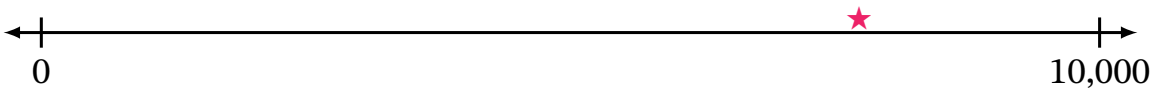

9018

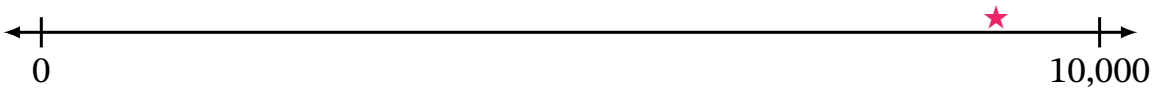

3139

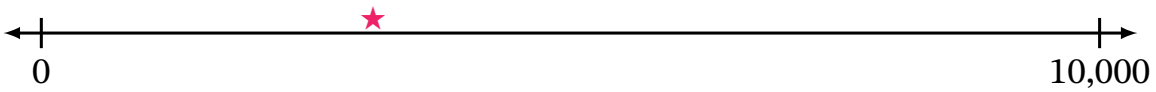

4022

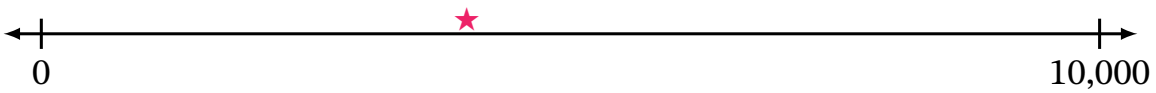

8899

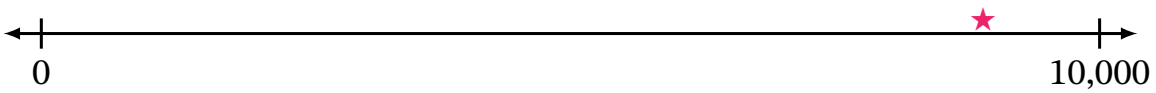