Placing Numbers on Number Lines (C)

Name: _____ Date: _____ Score: _____

Draw a star at the place on the number line where you would find each number.

8493

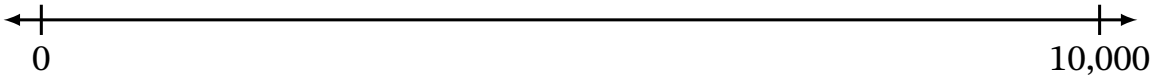

5081

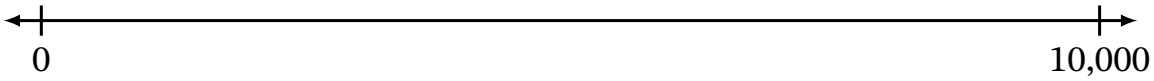

9218

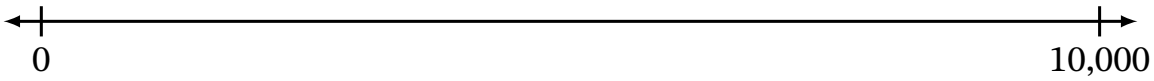

6922

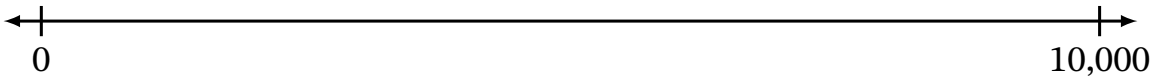

2212

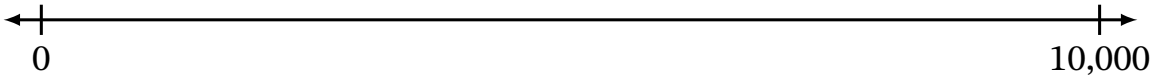

7926

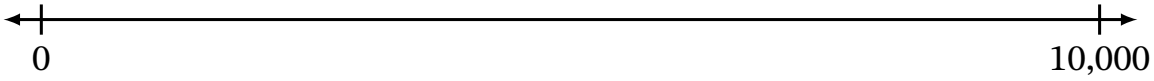

1428

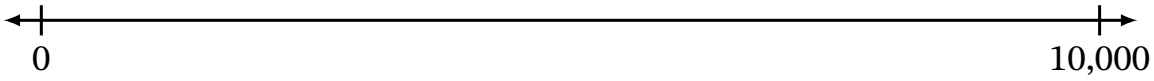

4254

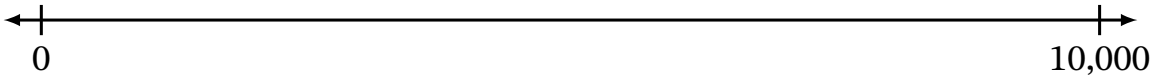

3647

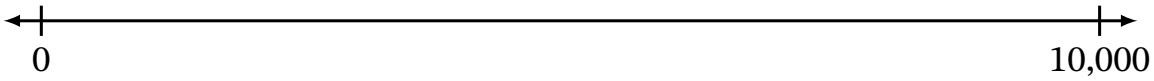

357

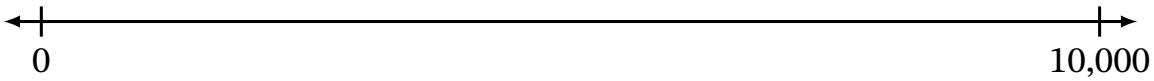

Placing Numbers on Number Lines (C) Answers

Name: _____ Date: _____ Score: _____

Draw a star at the place on the number line where you would find each number.

8493

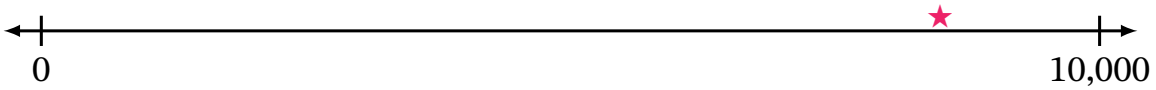

5081

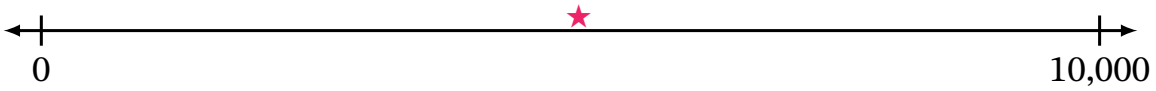

9218

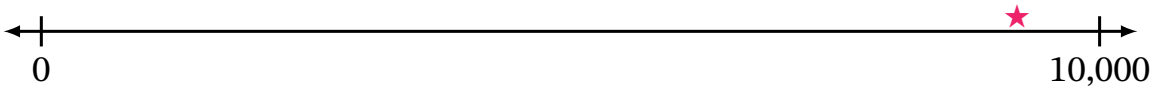

6922

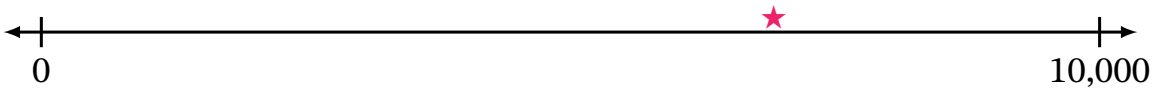

2212

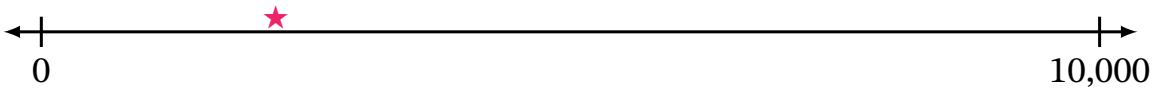

7926

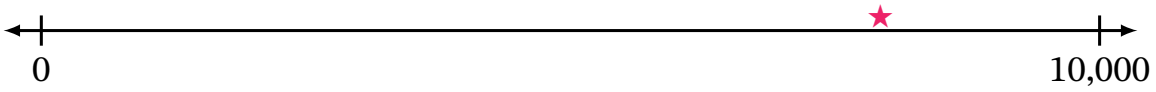

1428

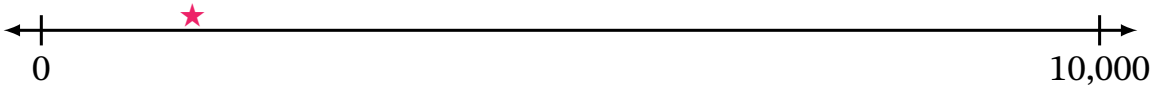

4254

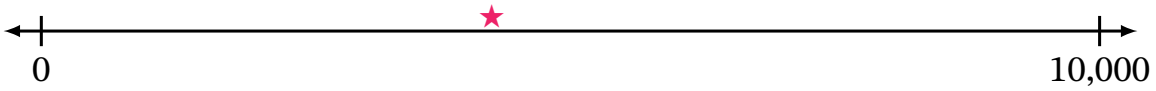

3647

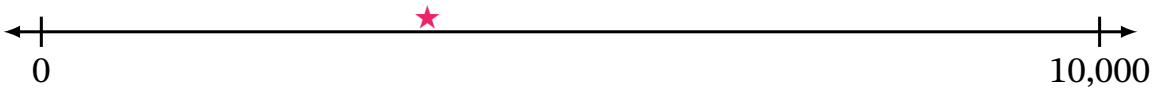

357

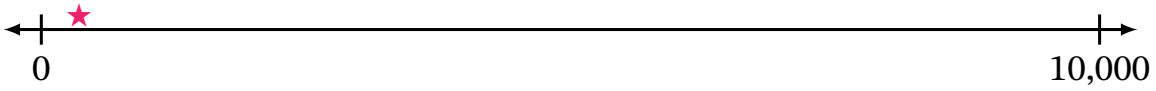