Placing Numbers on Number Lines (A)

Name: _____ Date: _____ Score: _____

Draw a star at the place on the number line where you would find each number.

962

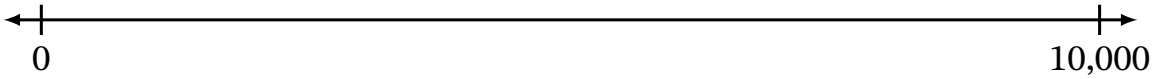

8361

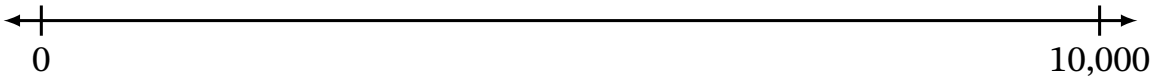

5510

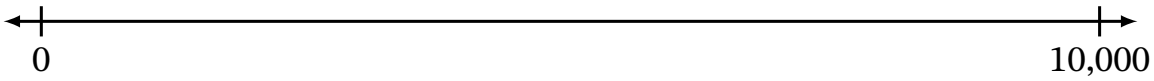

9056

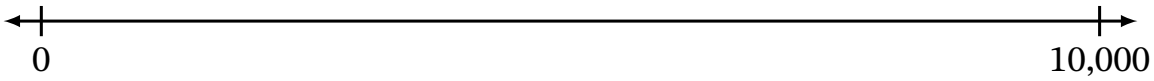

2210

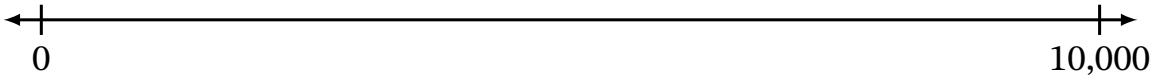

6162

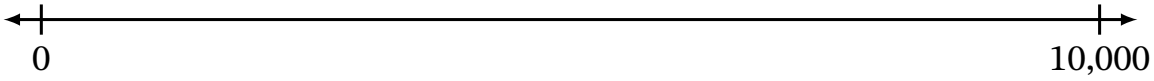

7618

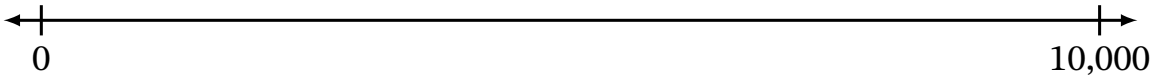

3503

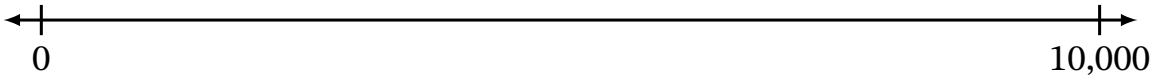

1323

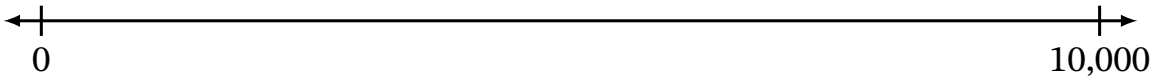

4473

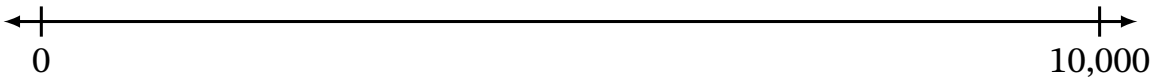

Placing Numbers on Number Lines (A) Answers

Name: _____ Date: _____ Score: _____

Draw a star at the place on the number line where you would find each number.

962

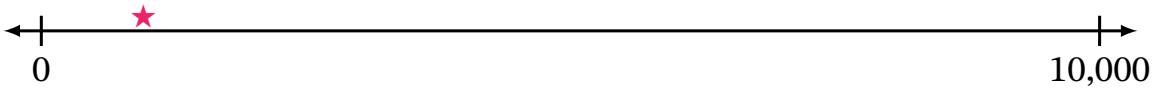

8361

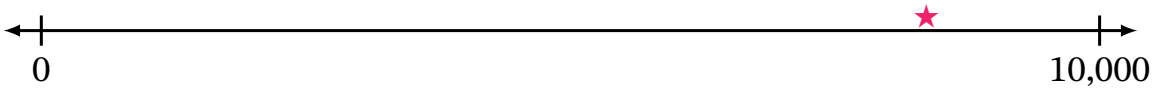

5510

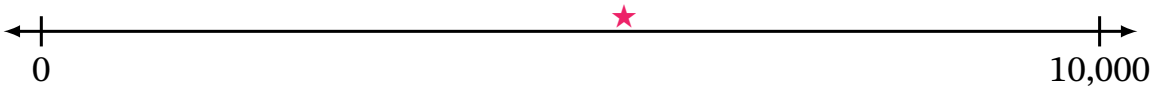

9056

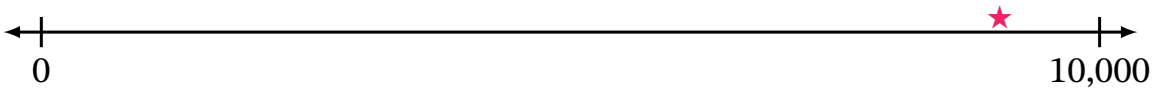

2210

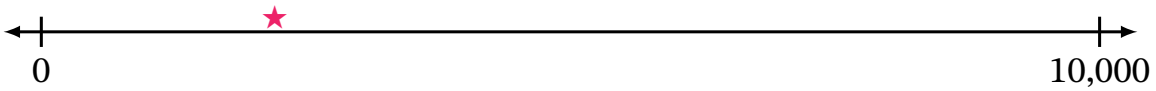

6162

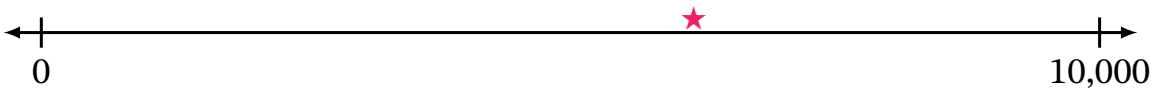

7618

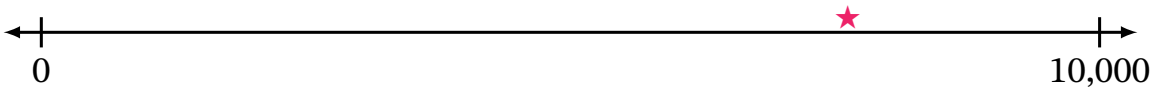

3503

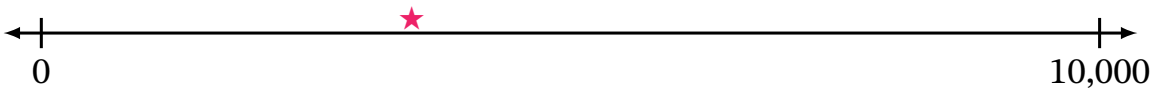

1323

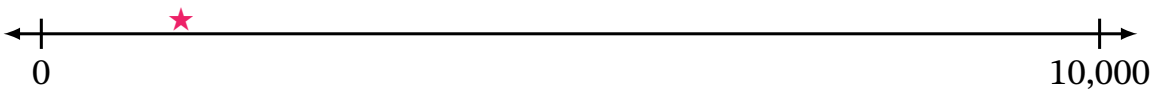

4473

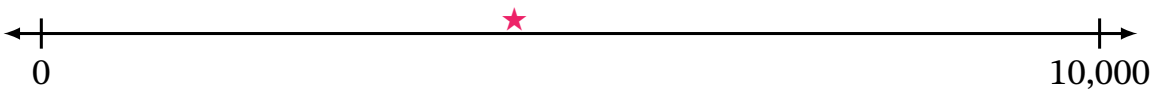