Placing Numbers on Number Lines (C)

Name: _____ Date: _____ Score: _____

Draw a star at the place on the number line where you would find each number.

382

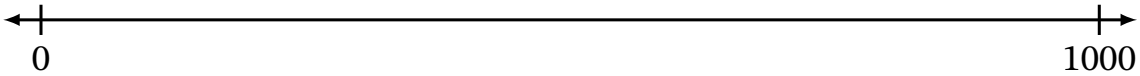

526

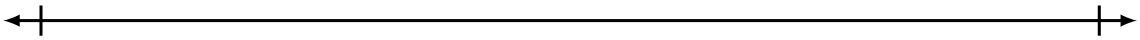

199

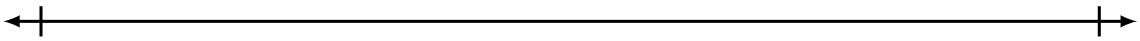

219

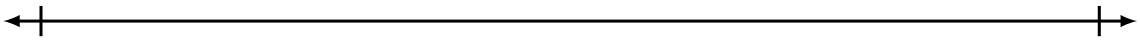

848

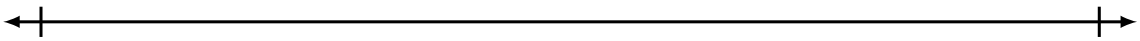

935

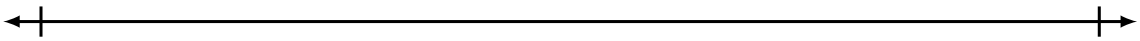

474

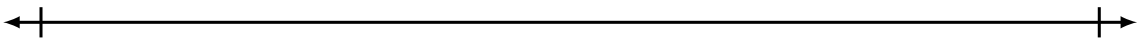

757

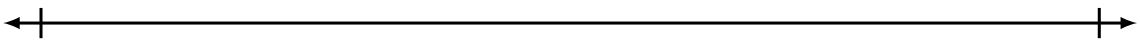

54

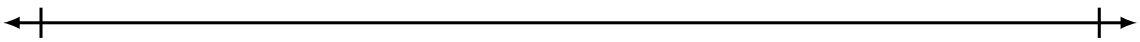

685

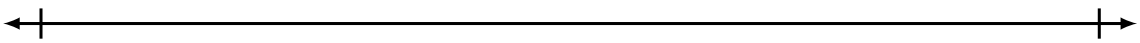

Placing Numbers on Number Lines (C) Answers

Name: _____ Date: _____ Score: _____

Draw a star at the place on the number line where you would find each number.

382

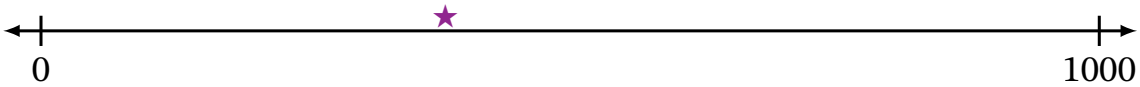

526

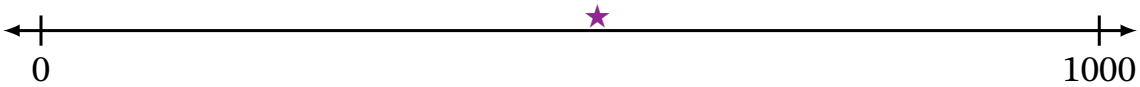

199

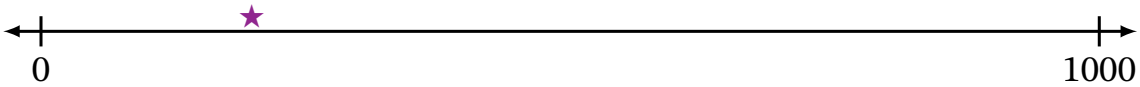

219

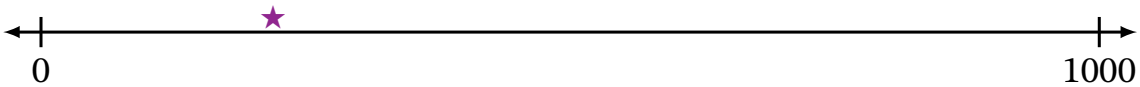

848

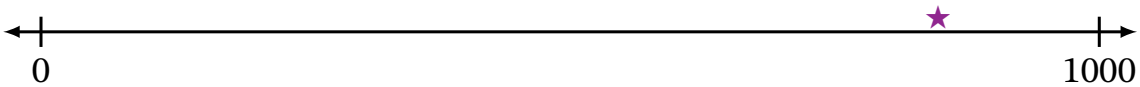

935

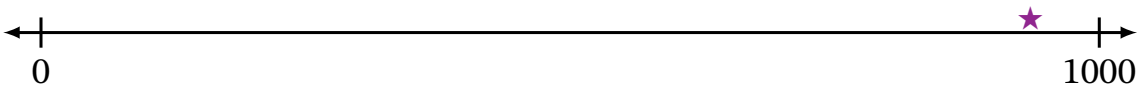

474

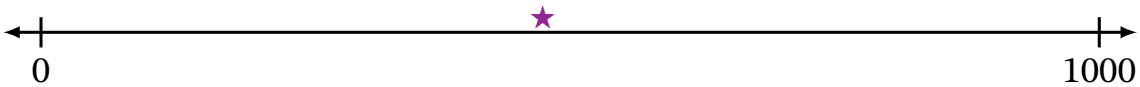

757

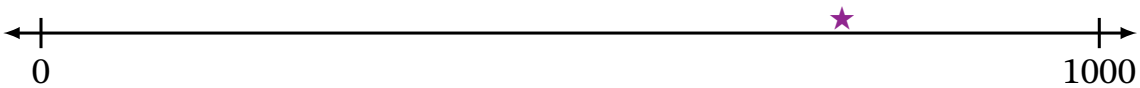

54

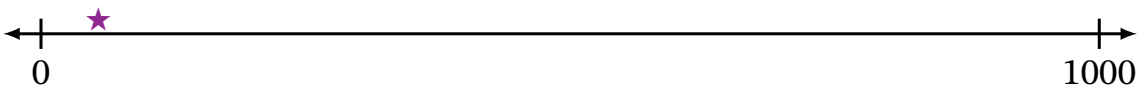

685

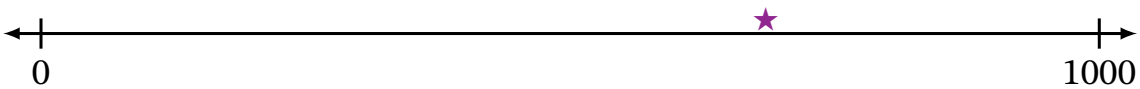