Placing Numbers on Number Lines (F)

Name: _____ Date: _____ Score: _____

Draw a star at the place on the number line where you would find each number.

4

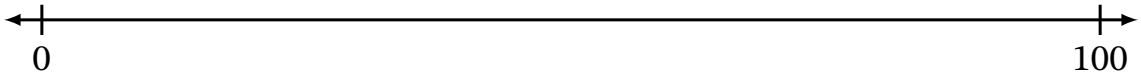

62

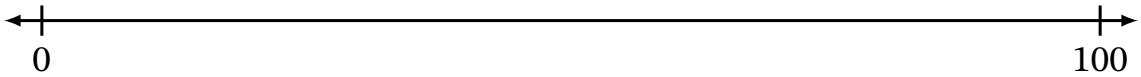

53

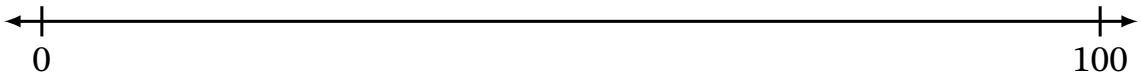

41

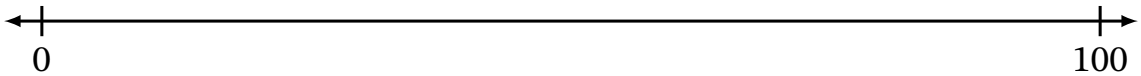

75

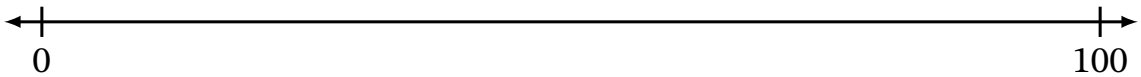

99

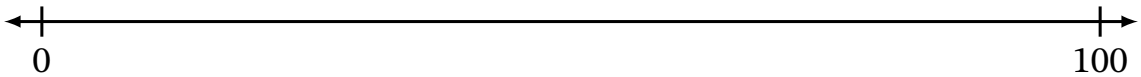

30

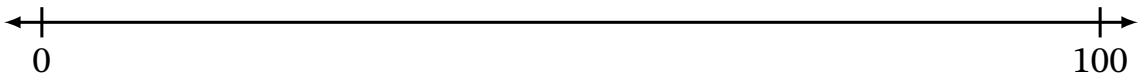

38

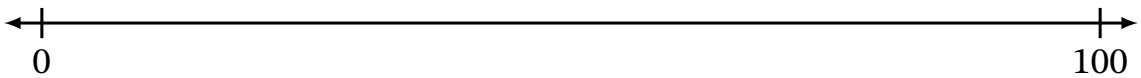

17

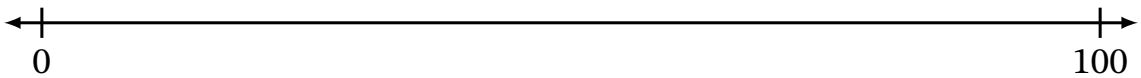

84

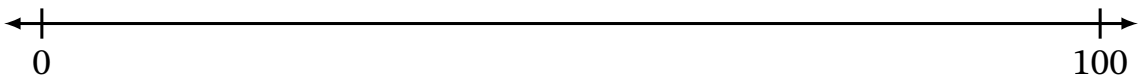

Placing Numbers on Number Lines (F) Answers

Name: _____ Date: _____ Score: _____

Draw a star at the place on the number line where you would find each number.

4

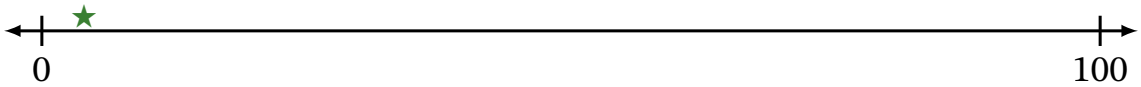

62

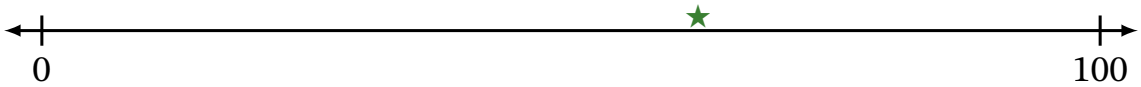

53

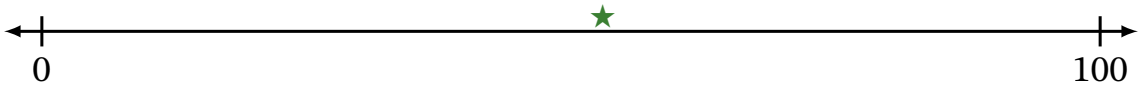

41

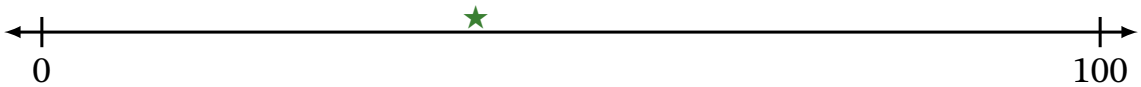

75

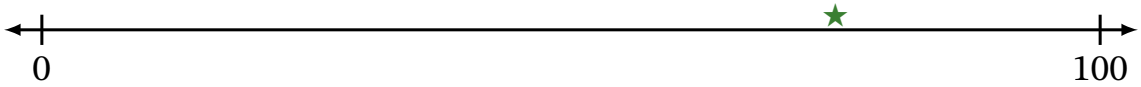

99

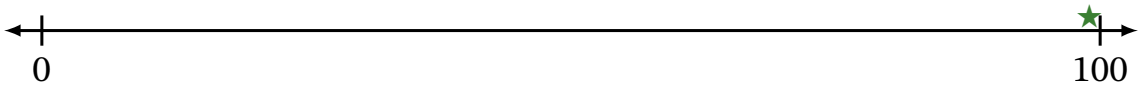

30

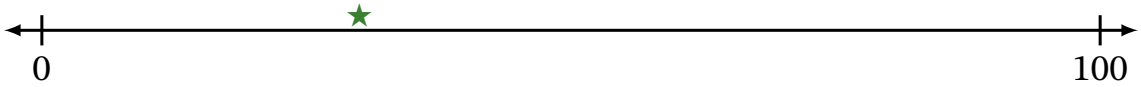

38

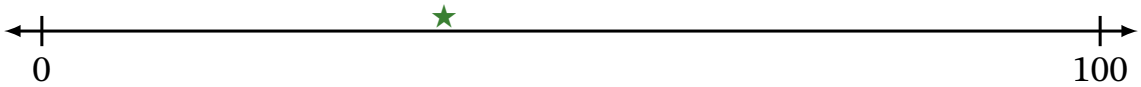

17

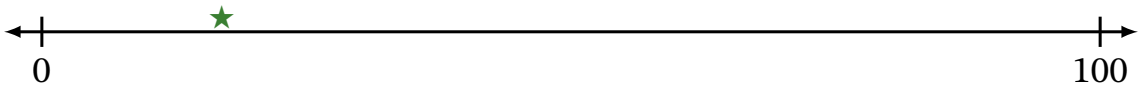

84

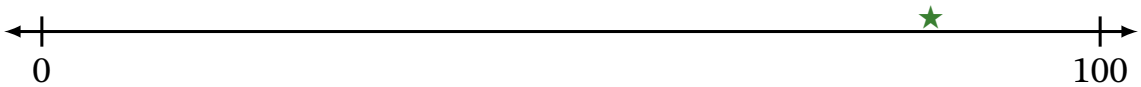