Placing Numbers on Number Lines (D)

Name: _____ Date: _____ Score: _____

Draw a star at the place on the number line where you would find each number.

4

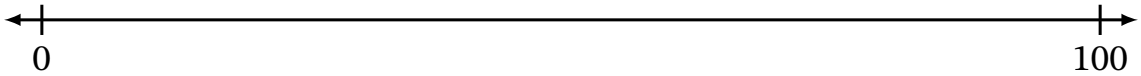

22

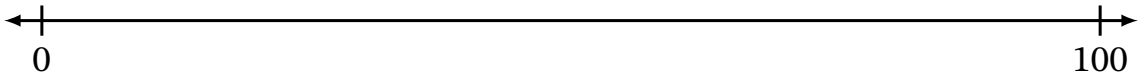

20

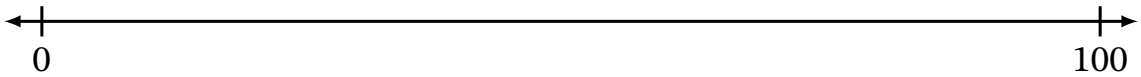

54

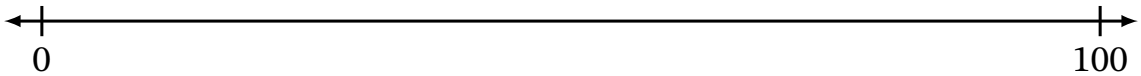

68

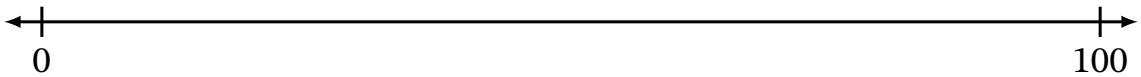

50

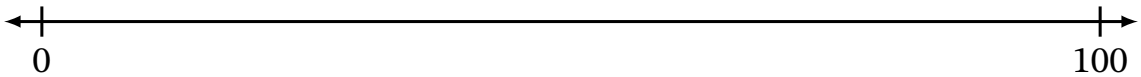

71

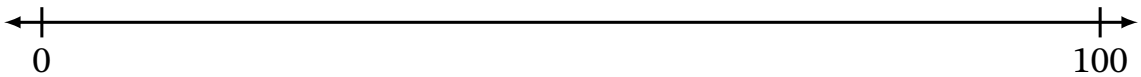

35

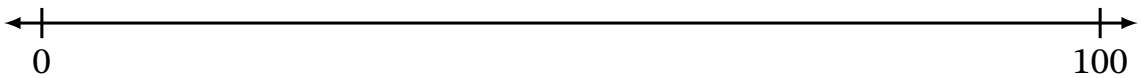

88

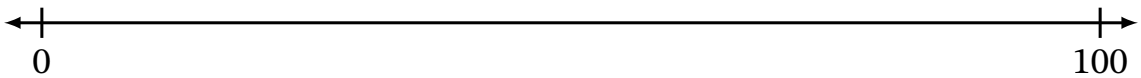

98

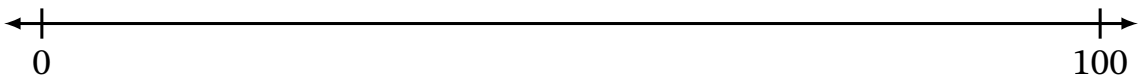

Placing Numbers on Number Lines (D) Answers

Name: _____ Date: _____ Score: _____

Draw a star at the place on the number line where you would find each number.

4

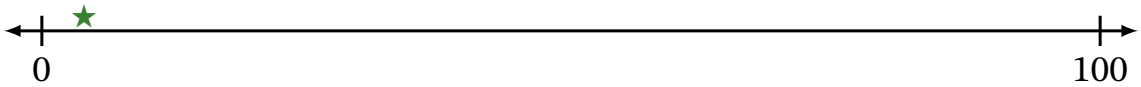

22

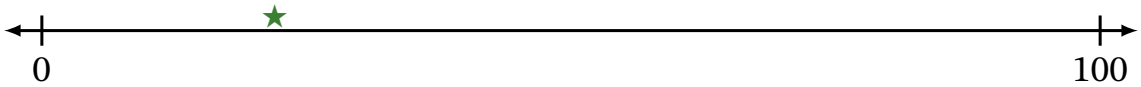

20

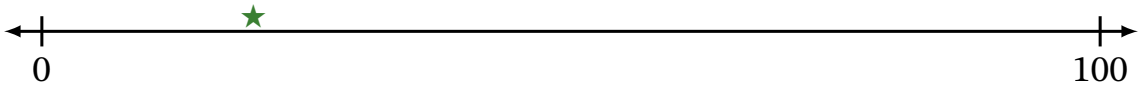

54

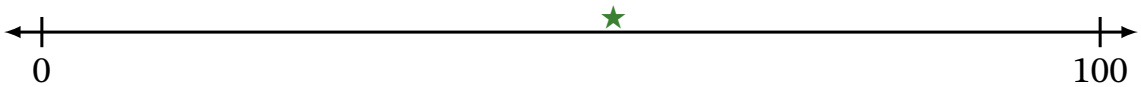

68

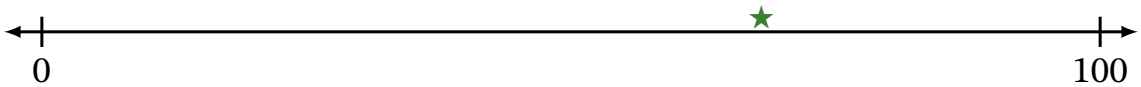

50

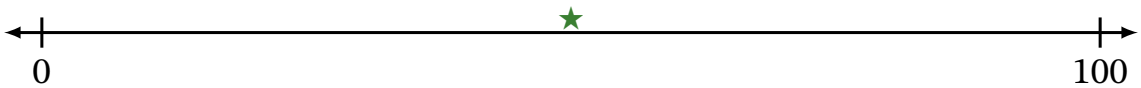

71

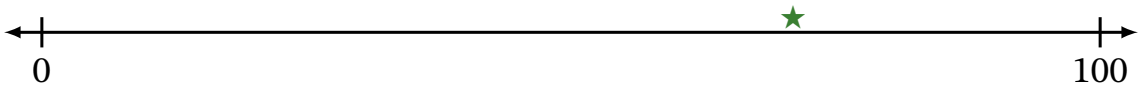

35

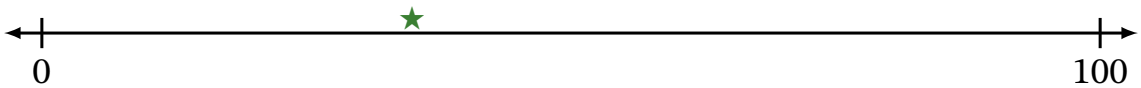

88

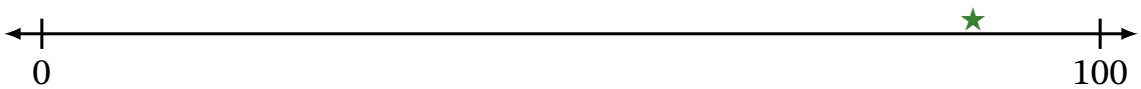

98

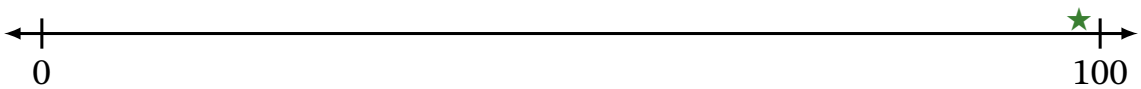