Placing Numbers on Number Lines (B)

Name: _____ Date: _____ Score: _____

Draw a star at the place on the number line where you would find each number.

38

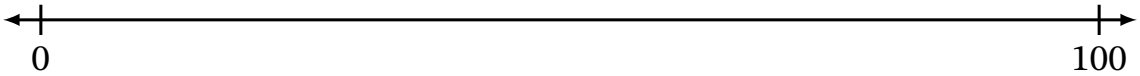

68

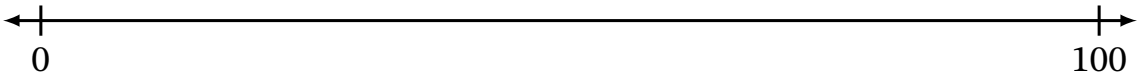

99

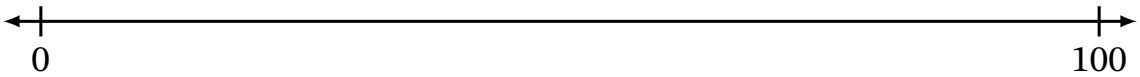

81

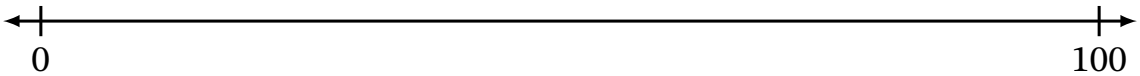

28

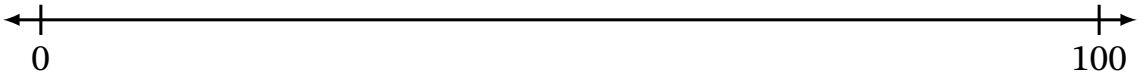

9

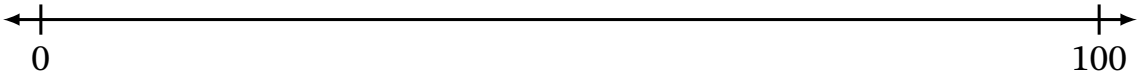

80

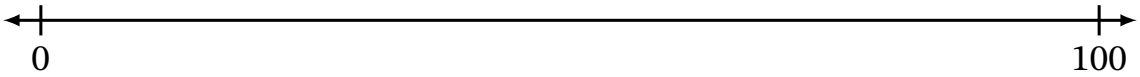

42

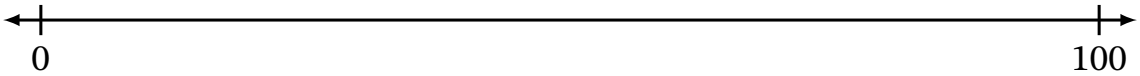

57

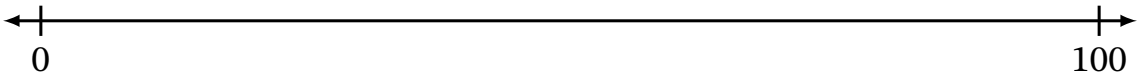

11

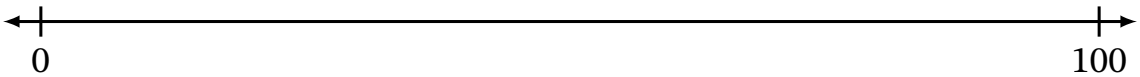

Placing Numbers on Number Lines (B) Answers

Name: _____ Date: _____ Score: _____

Draw a star at the place on the number line where you would find each number.

38

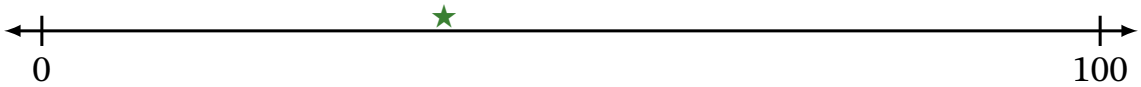

68

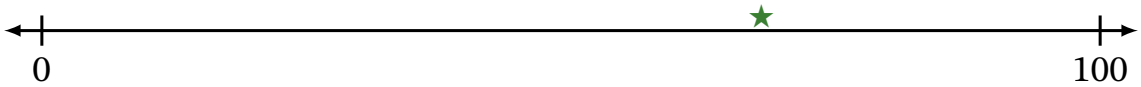

99

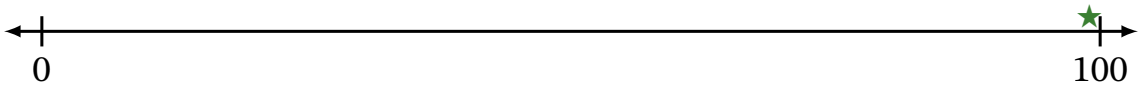

81

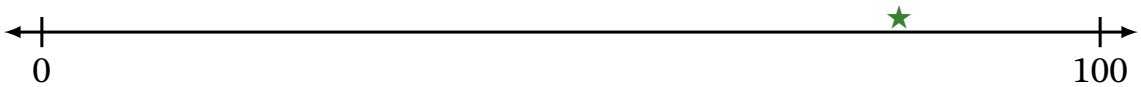

28

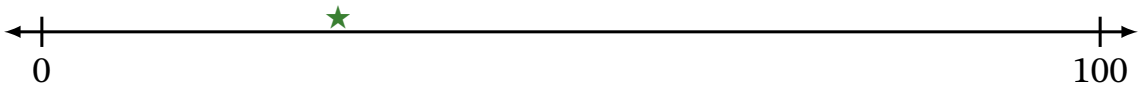

9

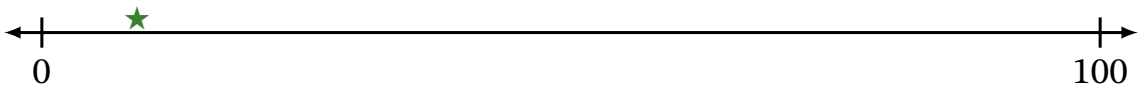

80

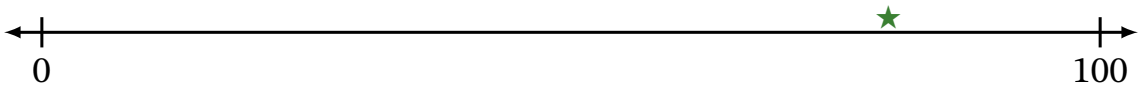

42

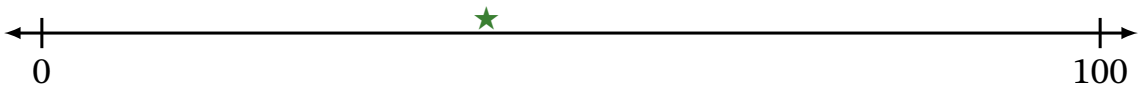

57

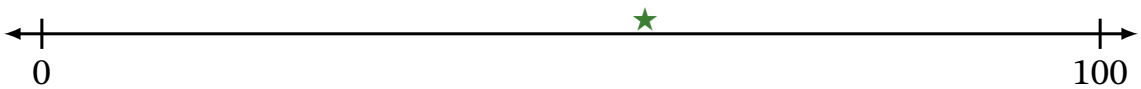

11

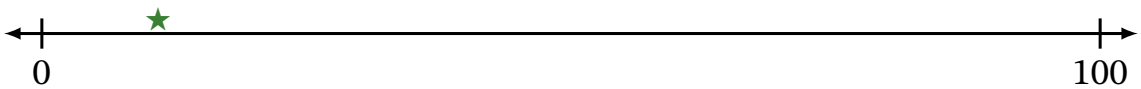