Placing Numbers on Number Lines (A)

Name: _____ Date: _____ Score: _____

Draw a star at the place on the number line where you would find each number.

33

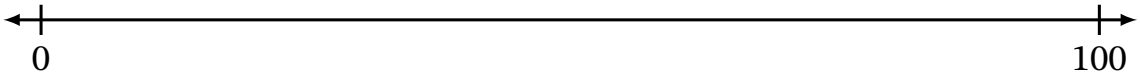

13

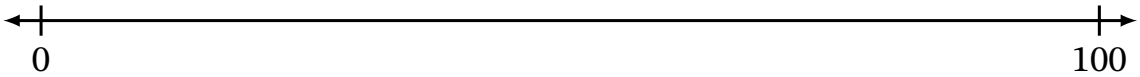

64

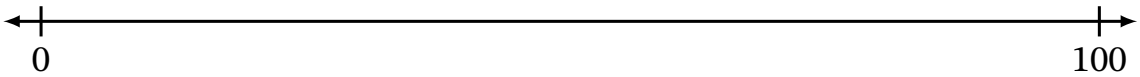

21

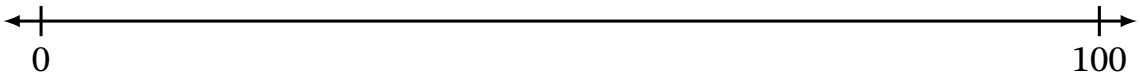

46

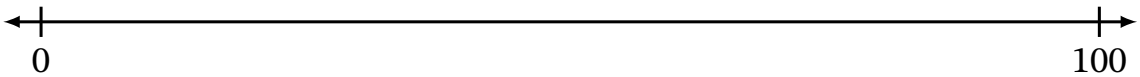

100

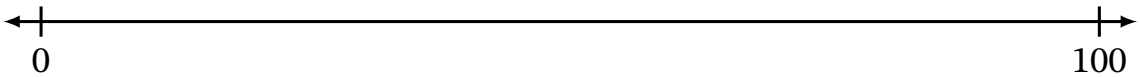

4

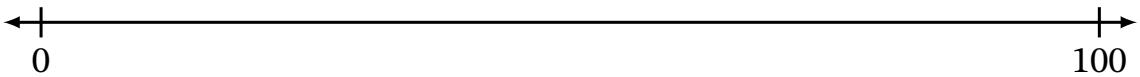

51

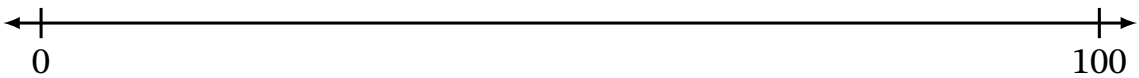

75

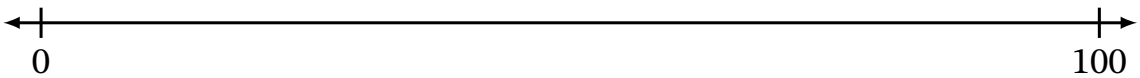

84

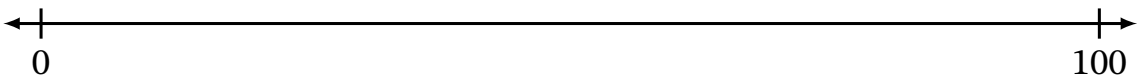

Placing Numbers on Number Lines (A) Answers

Name: _____ Date: _____ Score: _____

Draw a star at the place on the number line where you would find each number.

33

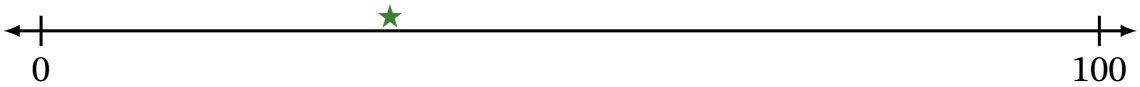

13

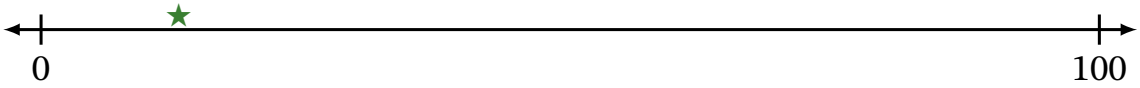

64

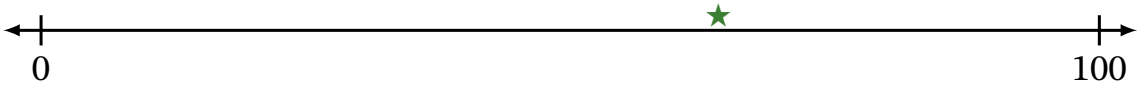

21

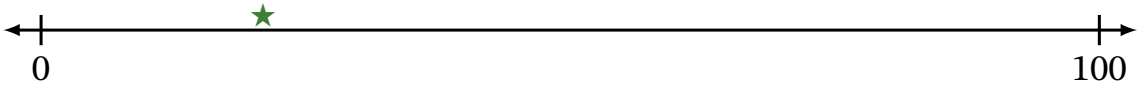

46

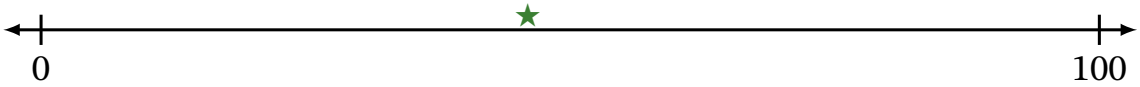

100

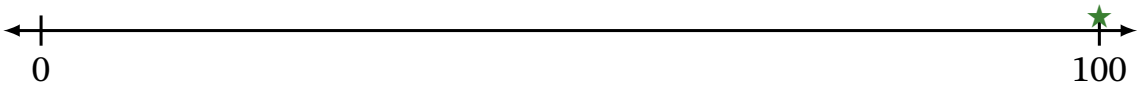

4

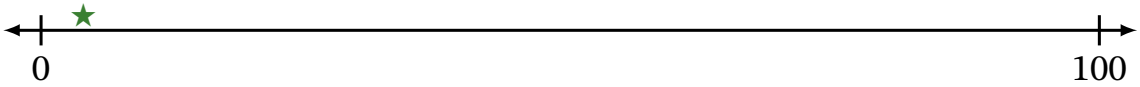

51

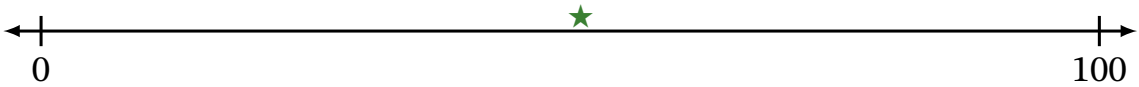

75

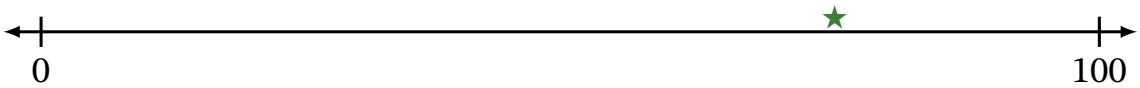

84

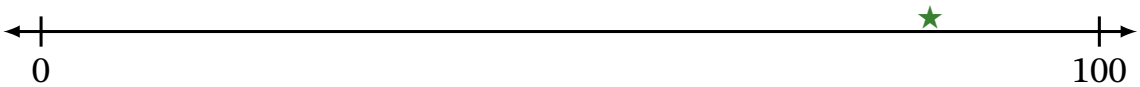