Placing Numbers on Number Lines (G)

Name: _____ Date: _____ Score: _____

Draw a star at the place on the number line where you would find each number.

10

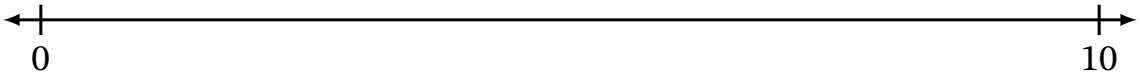

5

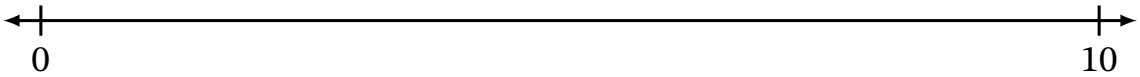

3

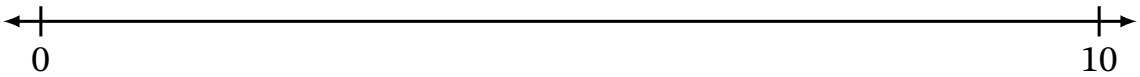

7

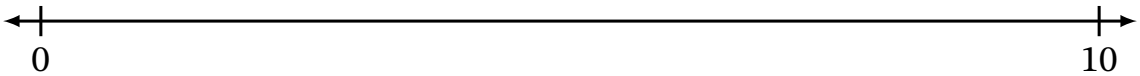

0

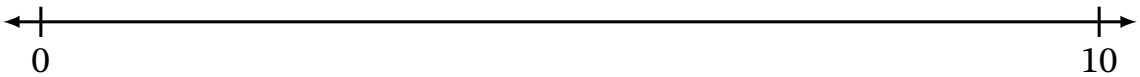

6

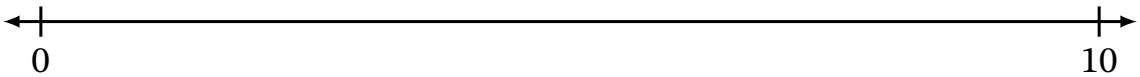

4

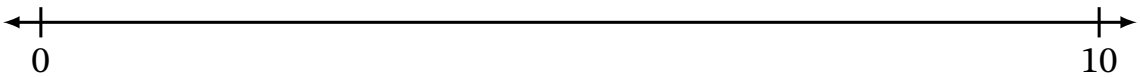

8

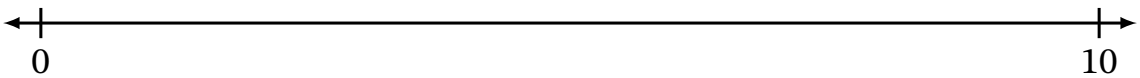

9

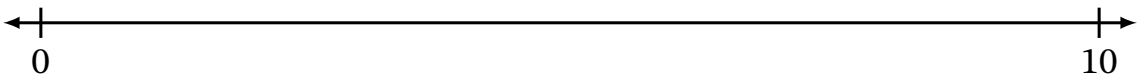

2

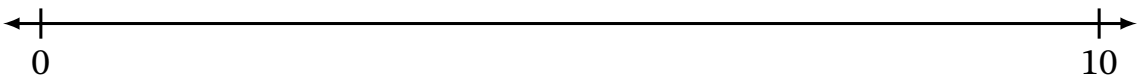

Placing Numbers on Number Lines (G) Answers

Name: _____ Date: _____ Score: _____

Draw a star at the place on the number line where you would find each number.

10

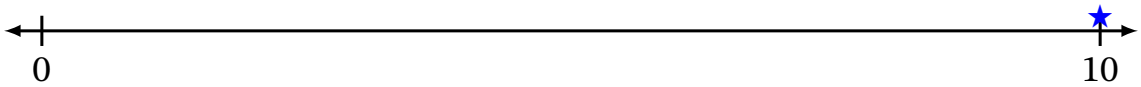

5

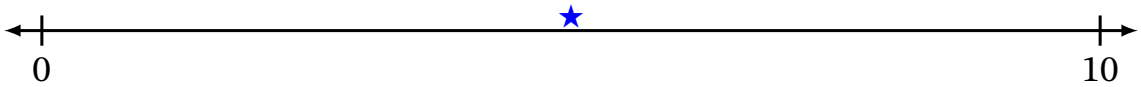

3

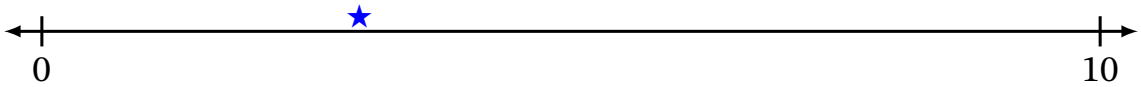

7

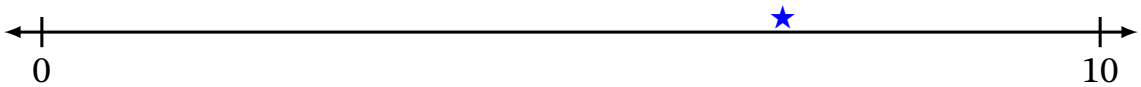

0

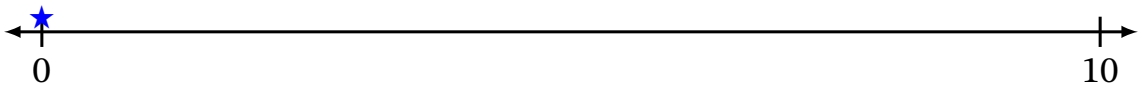

6

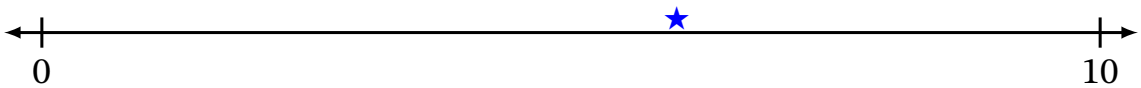

4

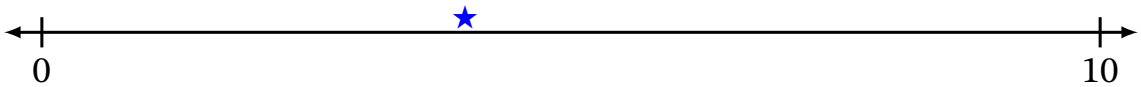

8

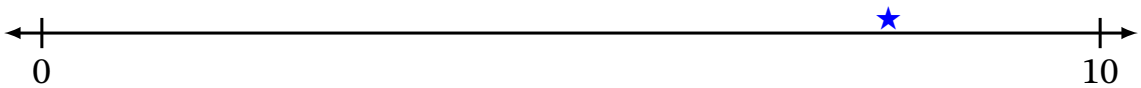

9

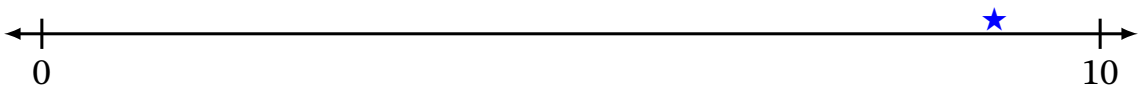

2

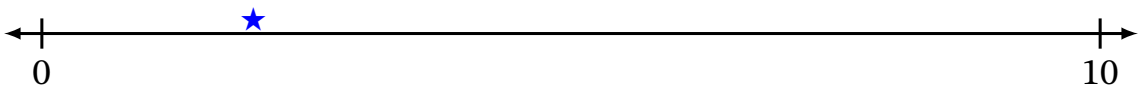