Placing Numbers on Number Lines (D)

Name: _____ Date: _____ Score: _____

Draw a star at the place on the number line where you would find each number.

42

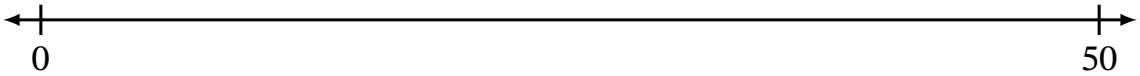

3

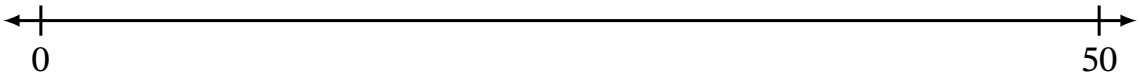

9

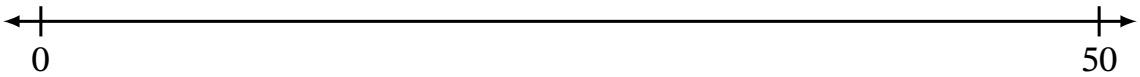

40

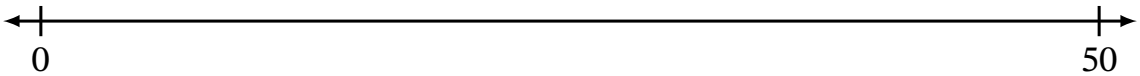

32

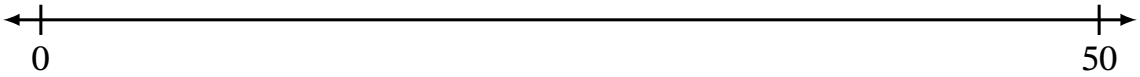

19

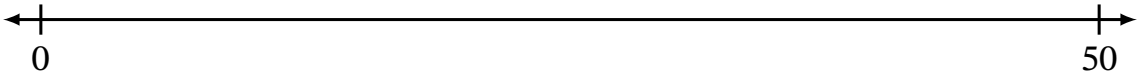

50

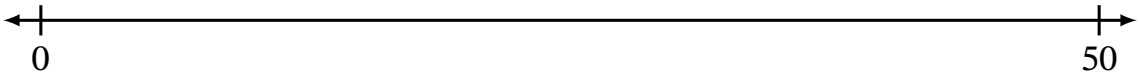

23

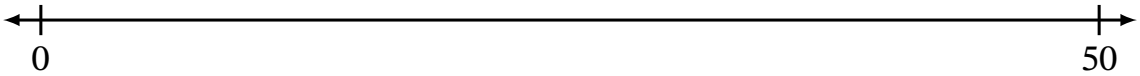

28

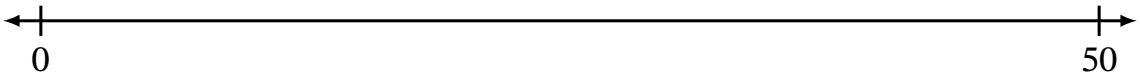

15

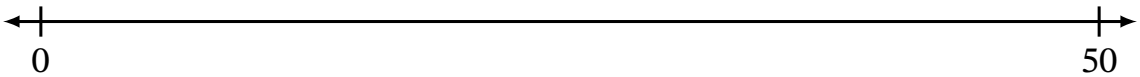

Placing Numbers on Number Lines (D) Answers

Name: _____ Date: _____ Score: _____

Draw a star at the place on the number line where you would find each number.

42

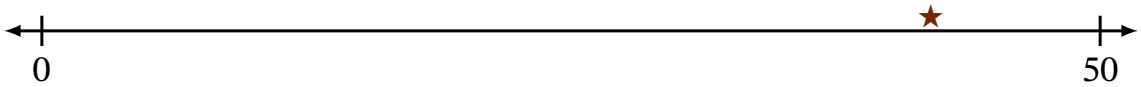

3

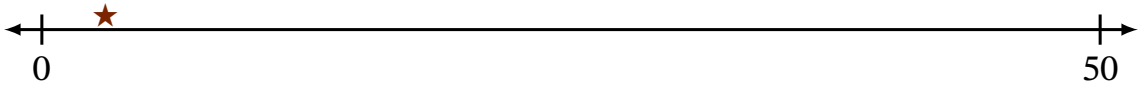

9

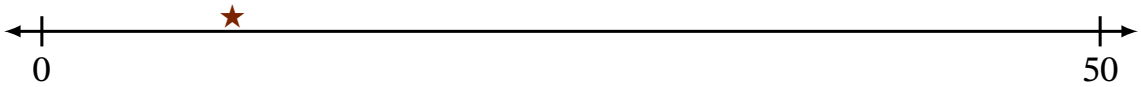

40

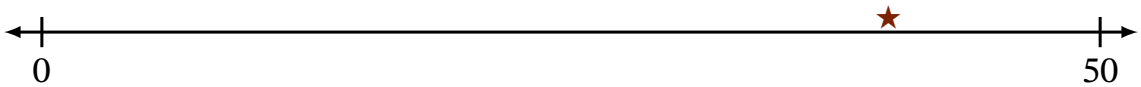

32

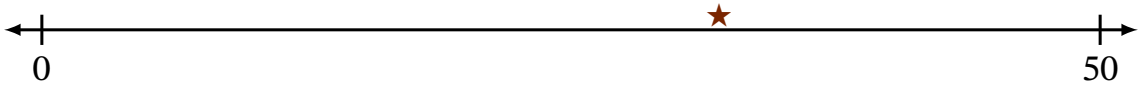

19

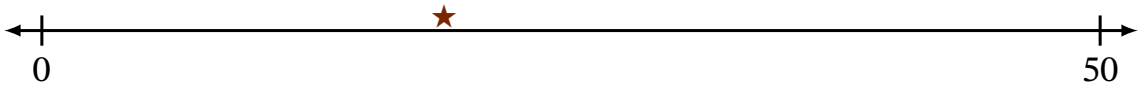

50

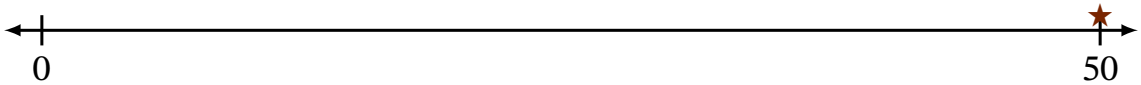

23

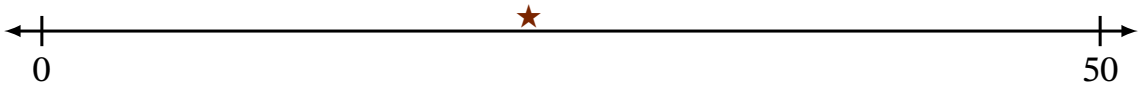

28

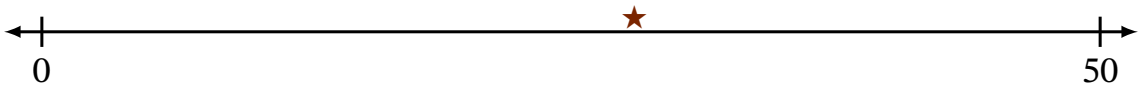

15

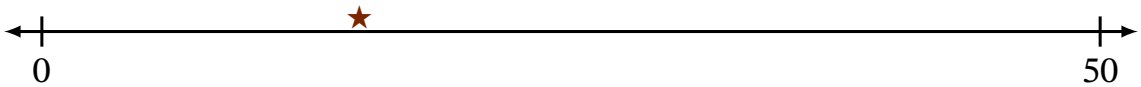