Placing Numbers on Number Lines (C)

Name: _____ Date: _____ Score: _____

Draw a star at the place on the number line where you would find each number.

45

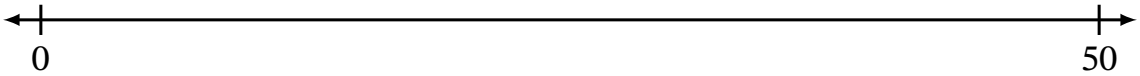

33

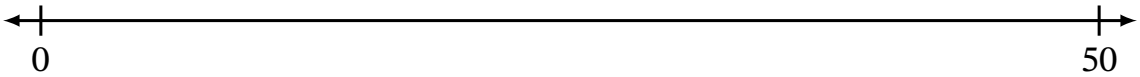

8

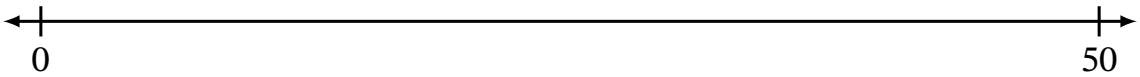

26

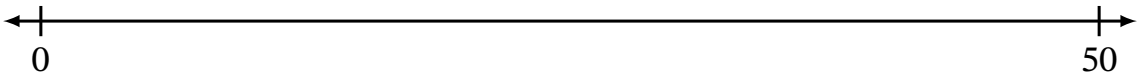

1

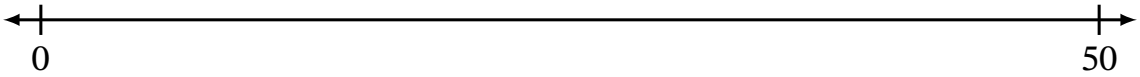

15

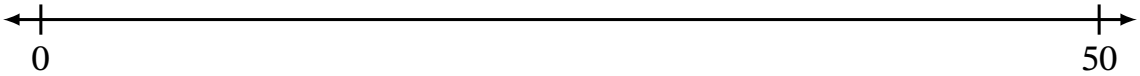

21

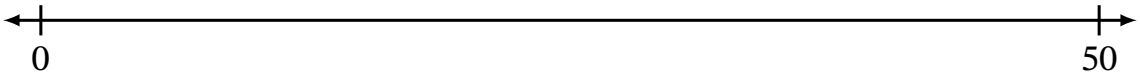

49

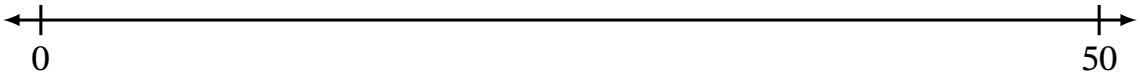

17

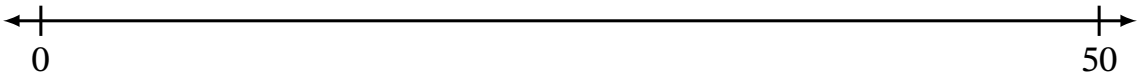

36

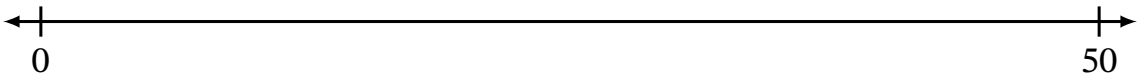

Placing Numbers on Number Lines (C) Answers

Name: _____ Date: _____ Score: _____

Draw a star at the place on the number line where you would find each number.

45

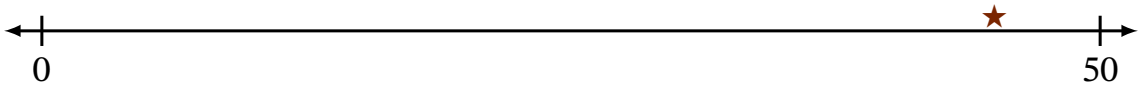

33

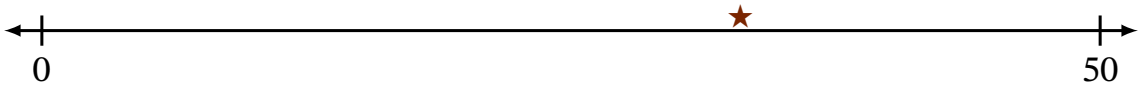

8

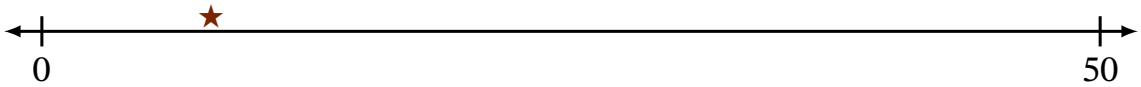

26

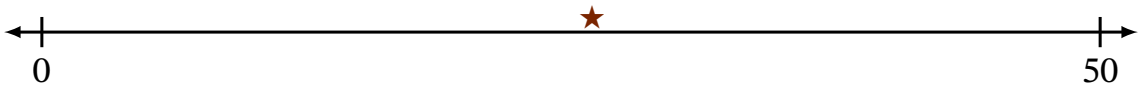

1

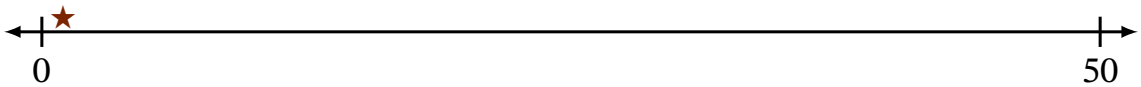

15

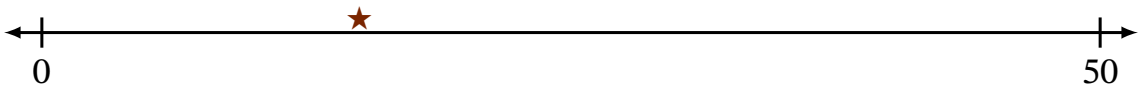

21

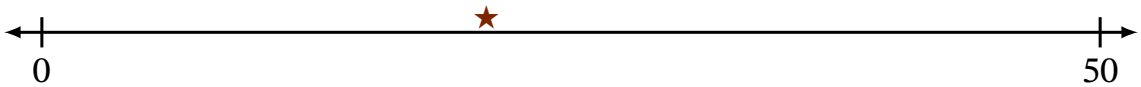

49

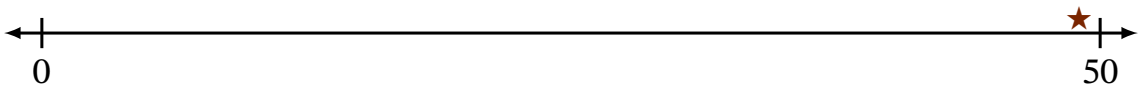

17

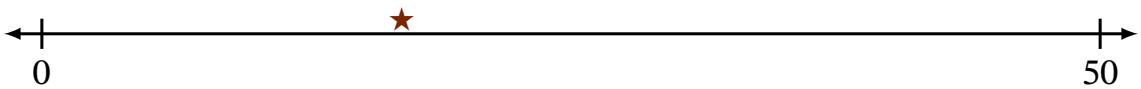

36

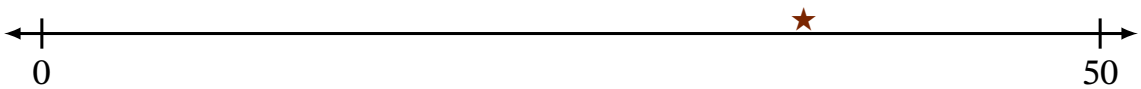